Name : _____

Comparing Area

Sheet 1

= 1 in^2

Find the area of the shapes in each grid. Fill in the box with appropriate symbol <, > or = in each problem.

1)

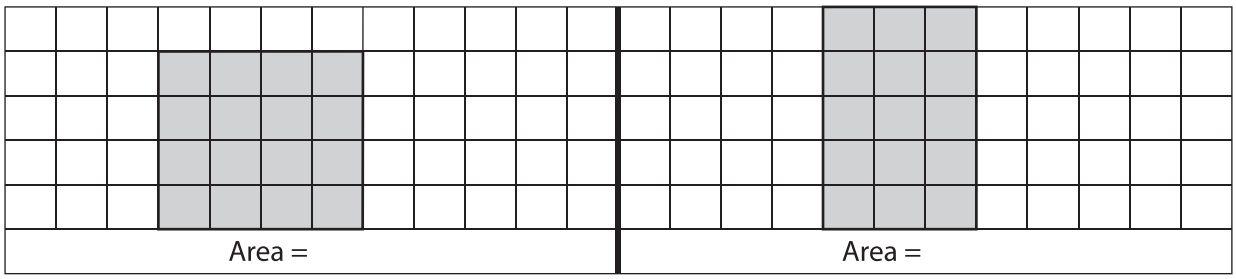

Area of Square ☐ Area of Rectangle

2)

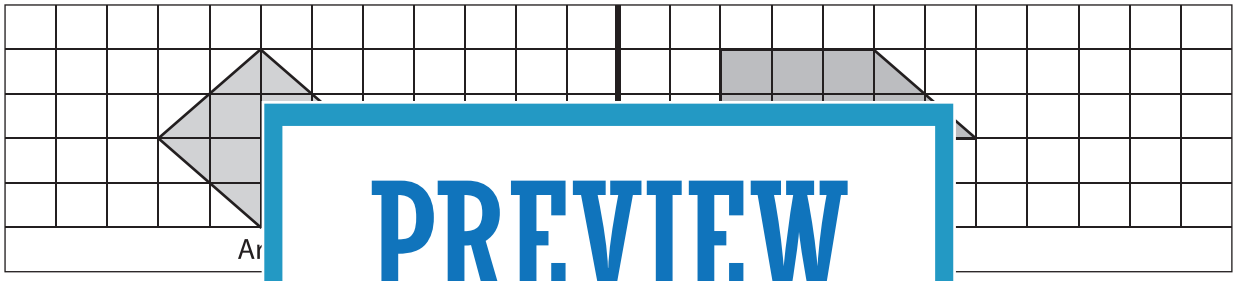

3)

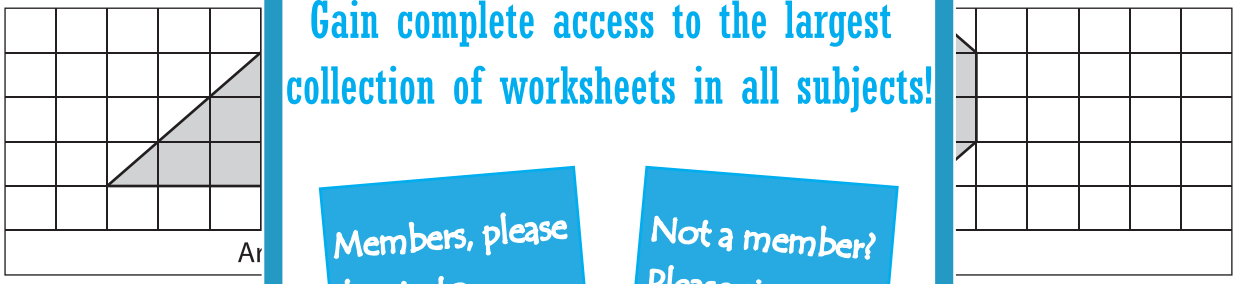

4)

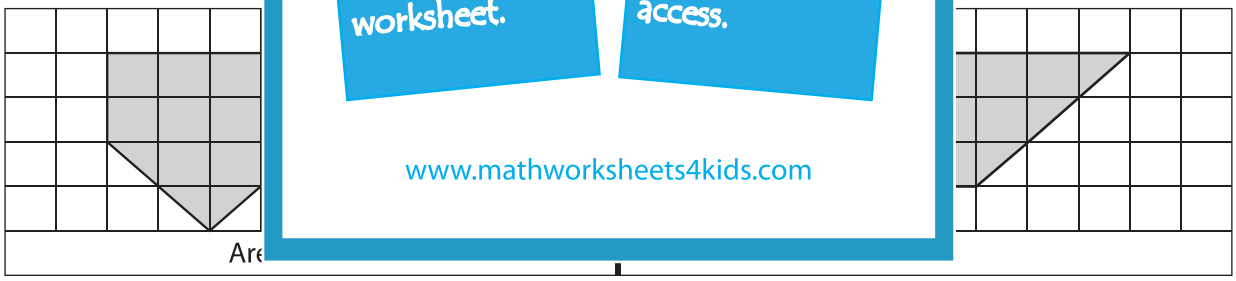

Area of Quadrilateral ☐ Area of Parallelogram

5)

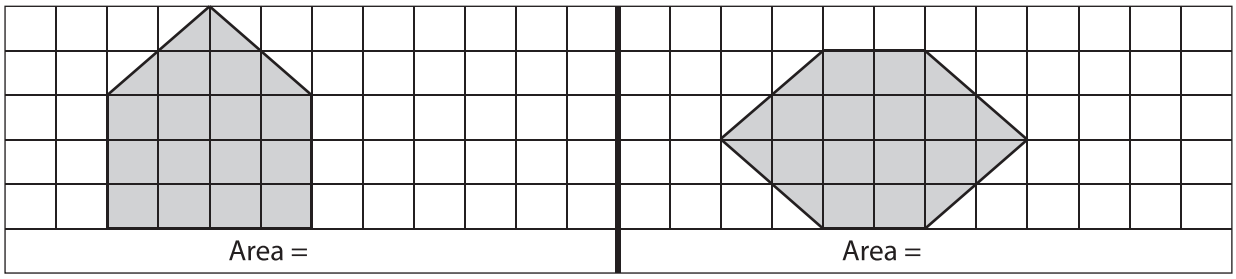

Area of Pentagon ☐ Area of Hexagon

PREVIEW

Gain complete access to the largest collection of worksheets in all subjects!

Members, please log in to download this worksheet.

Not a member? Please sign up to gain complete access.

www.mathworksheets4kids.com