Name : _____

Counting Squares

L1S1

= 1 square unit

Find the area of each shape.

1)

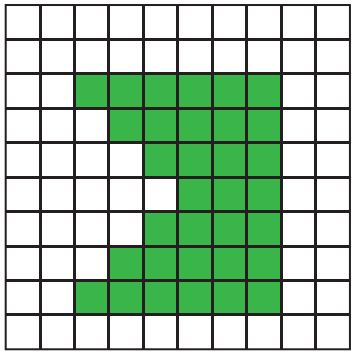

Area = ____ square units

2)

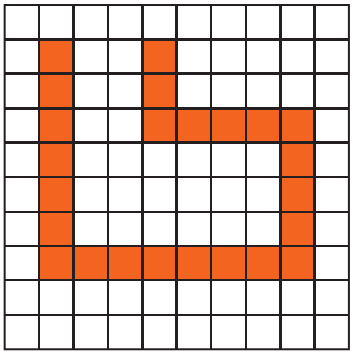

Area = ____ square units

3)

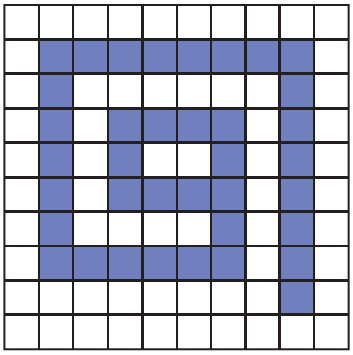

Area = ____ square units

4)

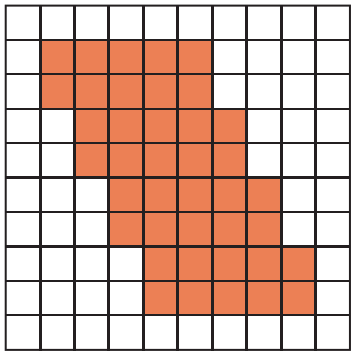

Area = ____ square units

5)

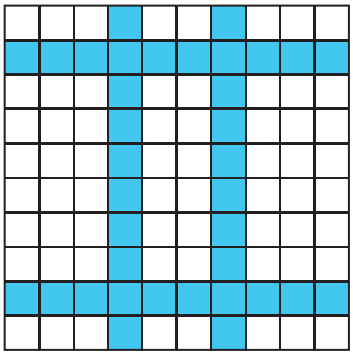

Area = ____ square units

6)

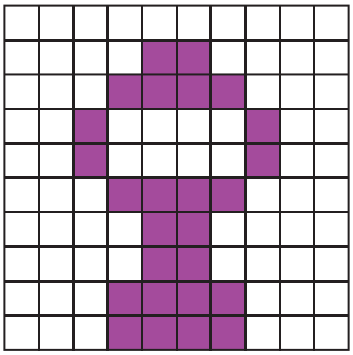

Area = ____ square units

7)

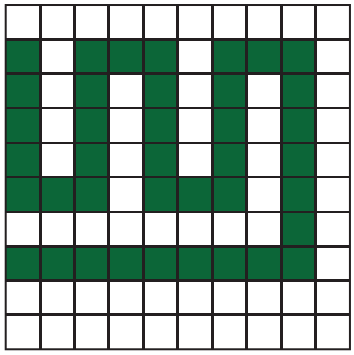

Area = ____ square units

8)

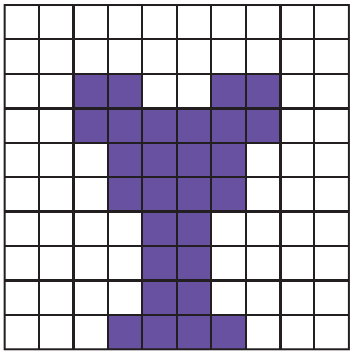

Area = ____ square units

9)

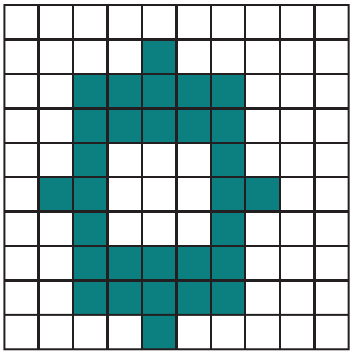

Area = ____ square units