Name : _____

Bar Graph - Sports

Sheet 2

A sports magazine conducted a survey among its readers and asked about their favorite sports. They recorded the data below. Draw a bar graph to represent the data and answer the questions.

Volleyball	Baseball	Soccer	Football	Basketball
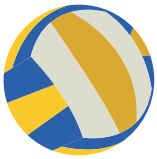	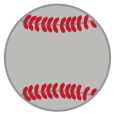	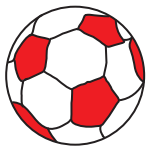	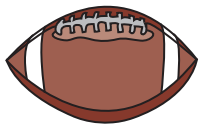	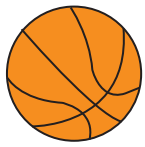
1200	900	1500	1800	600

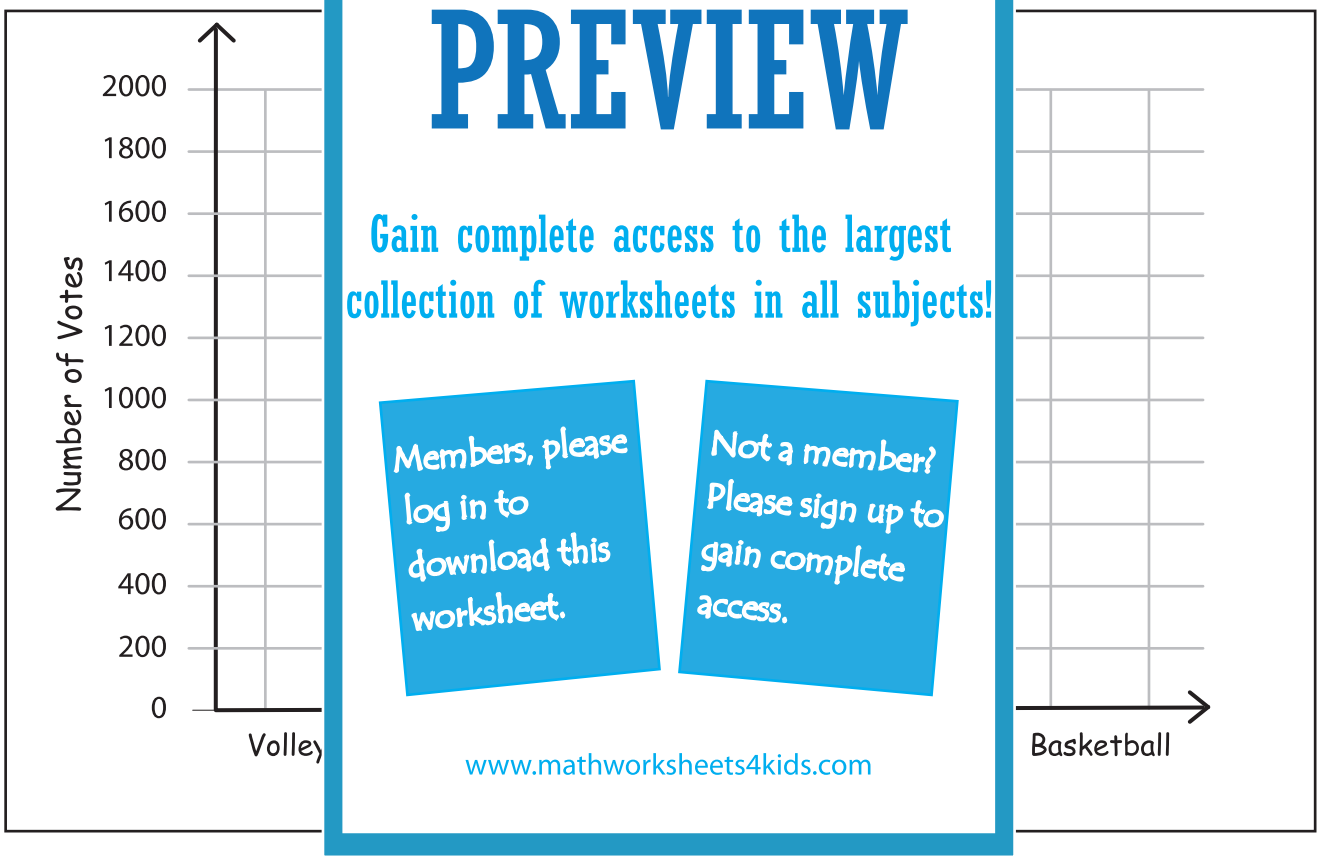

PREVIEW

Gain complete access to the largest collection of worksheets in all subjects!

Members, please log in to download this worksheet.

Not a member? Please sign up to gain complete access.

www.mathworksheets4kids.com

1) Which sport was the least popular? _____

2) Which was the most popular sport? _____

3) How many more votes does soccer require so it has the same number of votes as football? _____

4) If soccer received 200 more votes, would it top the chart? _____