Name : _____

Tally and Bar Graph

Sheet 2

Steven visited a poultry farm and recorded the number of birds in a tally chart. Show the information in a bar graph.

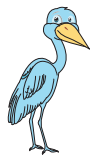	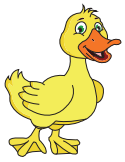	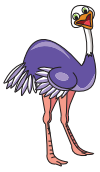	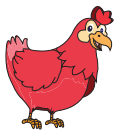	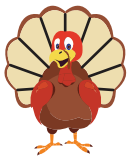
III	~~IIII~~ IIII	~~IIII~~ I	~~IIII~~ III	III

PREVIEW

Gain complete access to the largest collection of worksheets in all subjects!

Members, please log in to download this worksheet.

Not a member? Please sign up to gain complete access.

www.mathworksheets4kids.com

10
9
8
7
6
5
4
3
2
1

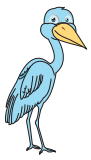 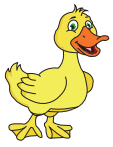 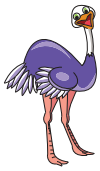 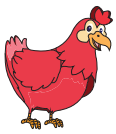 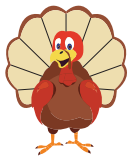