Name : _____

Count and Compare

Sheet 4

Count the objects in each set. Compare using >, <, or =.

1

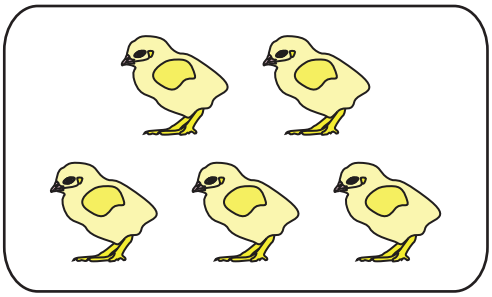

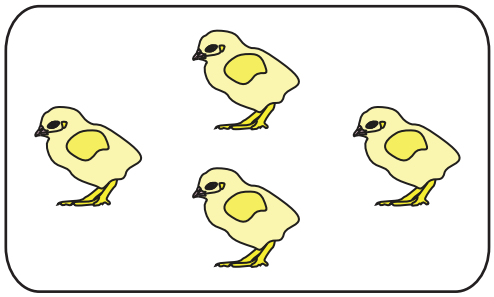

2

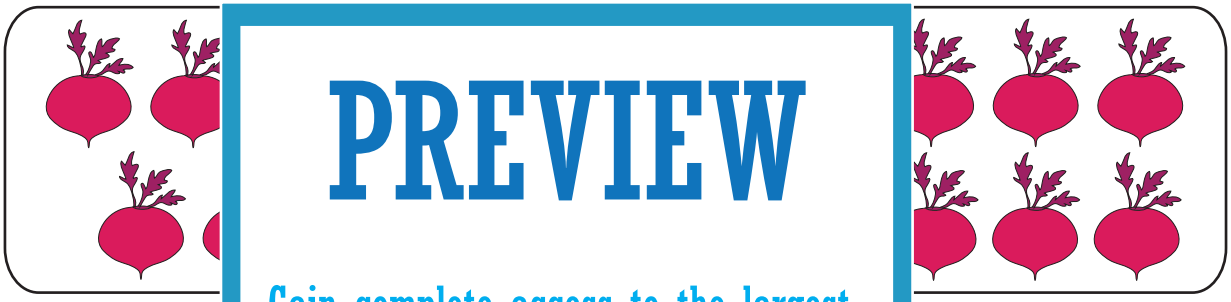

3

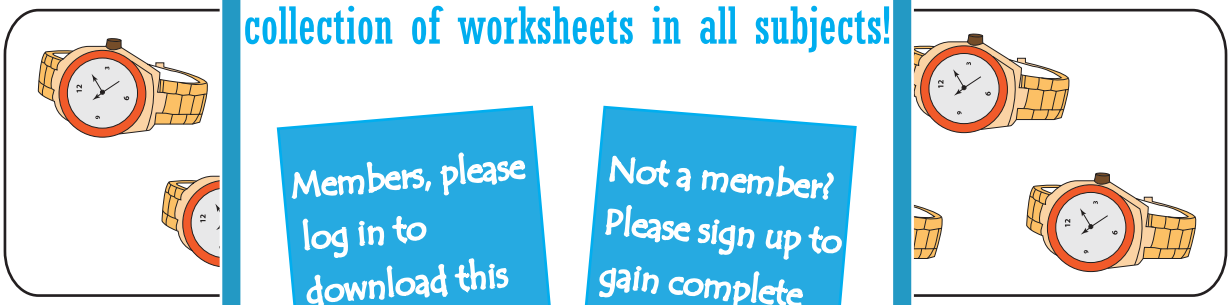

4

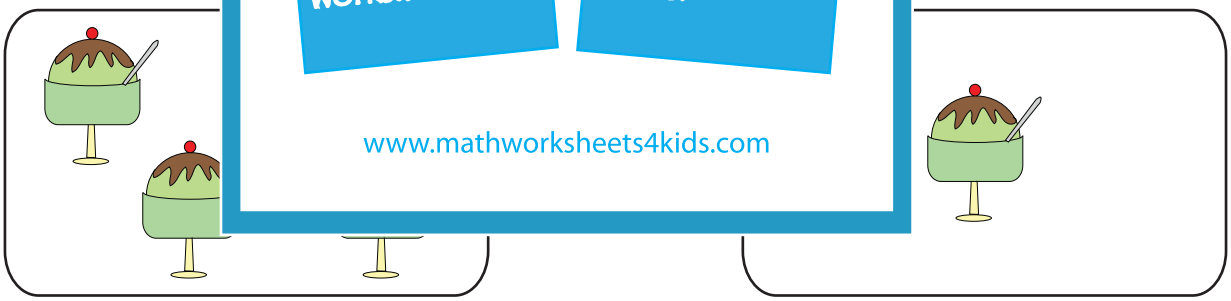

5

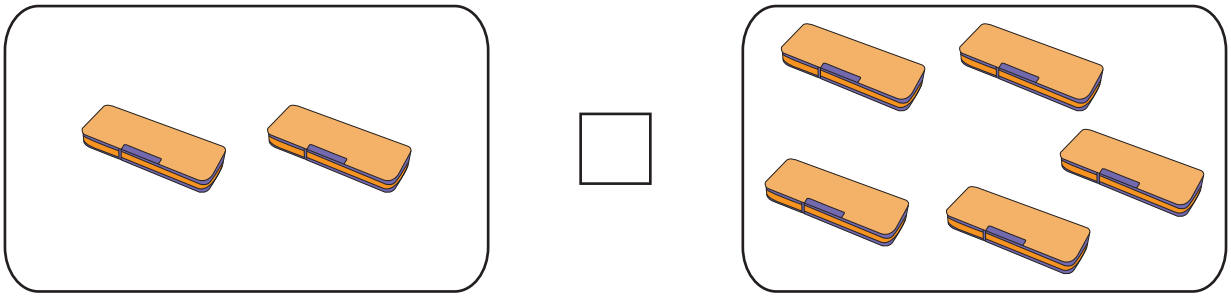

PREVIEW

Gain complete access to the largest collection of worksheets in all subjects!

Members, please log in to download this worksheet.

Not a member? Please sign up to gain complete access.

www.mathworksheets4kids.com