Name : _____

Ending Blends

Choose the correct end blend.

1)

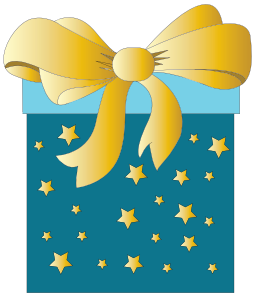

- ◯ ft
- ◯ nd
- ◯ lt

2)

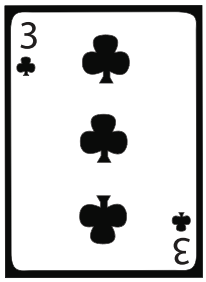

- ◯ mp
- ◯ rt
- ◯ rd

3)

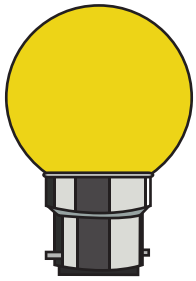

4)

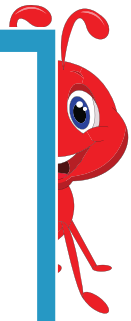

- ◯ nt
- ◯ ft
- ◯ rt

5)

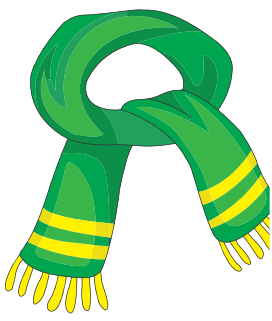

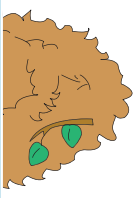

- ◯ sk
- ◯ st
- ◯ ft

7)

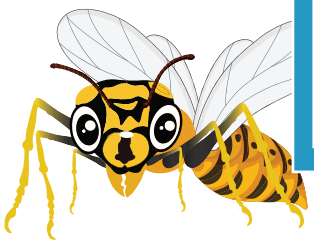

- ◯ mp

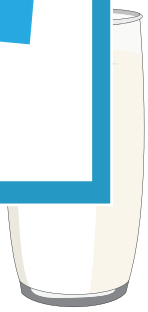

- ◯ nk
- ◯ nt
- ◯ lk

9)

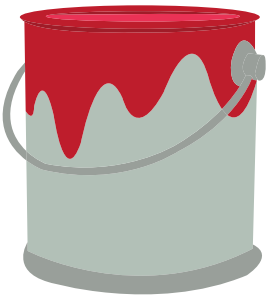

- ◯ nt
- ◯ lt
- ◯ ft

10)

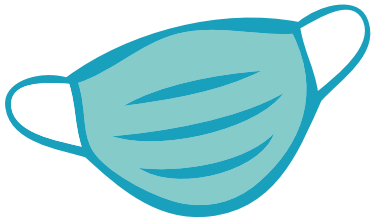

- ◯ nt
- ◯ sk
- ◯ st

PREVIEW

Gain complete access to the largest collection of worksheets in all subjects!

Members, please log in to download this worksheet.

Not a member? Please sign up to gain complete access.

www.mathworksheets4kids.com