Name : _____

All quadrants: S1

Ordered Pairs

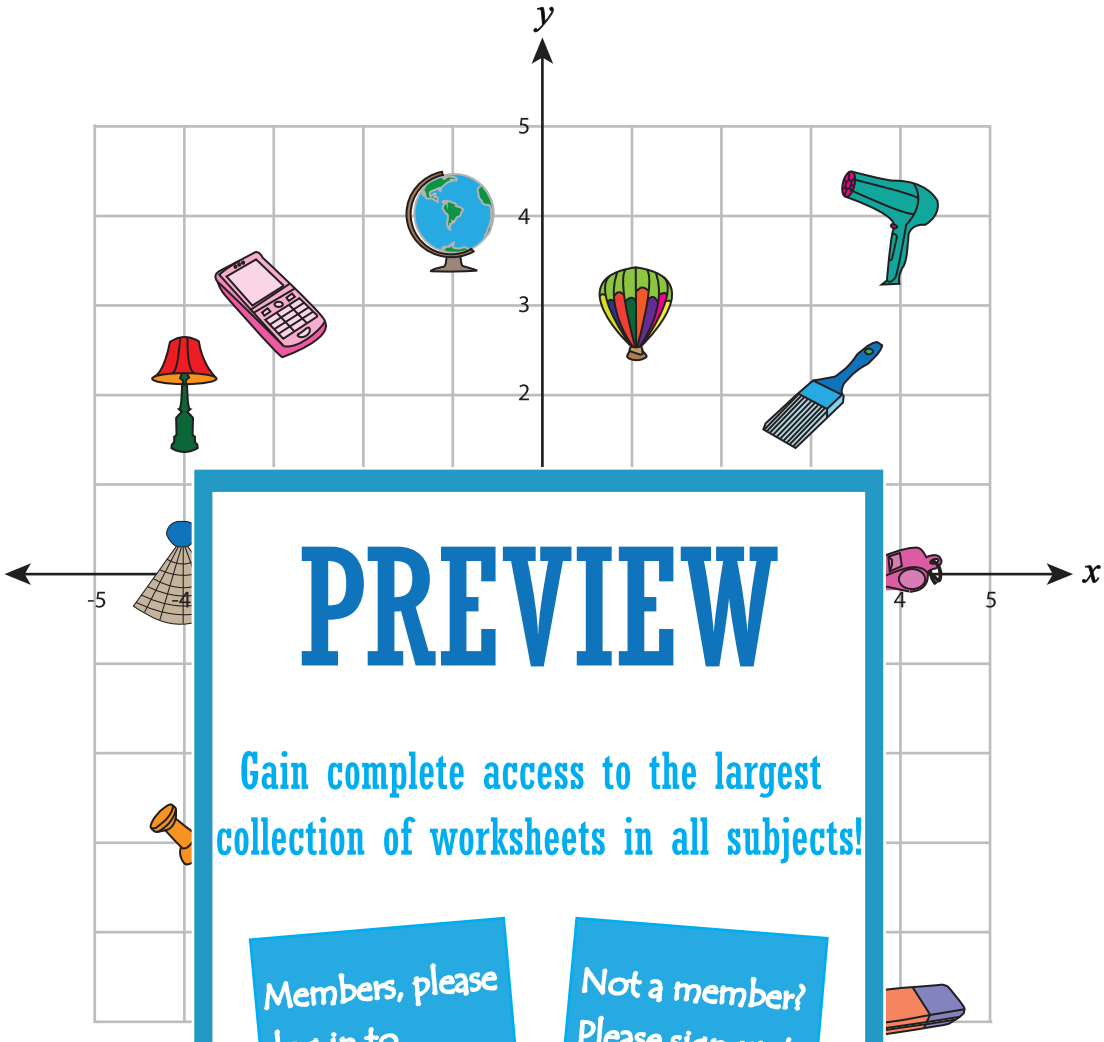

PREVIEW

Gain complete access to the largest collection of worksheets in all subjects!

Members, please log in to download this worksheet.

Not a member? Please sign up to gain complete access.

www.mathworksheets4kids.com

A) Write the ordered pair f ... ed at each ordered pair.

1) 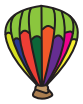 _____

2) 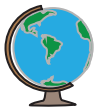 _____

3) 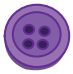 _____

4) 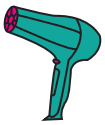 _____

5) 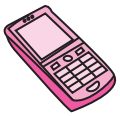 _____

7) (-3, -4) _____

8) (4, 0) _____

9) (3, -3) _____

10) (-2, -2) _____