Name : _____

REGULAR POLYGONS

NAME	NUMBER OF SIDES	SHAPE
Equilateral Triangle	3	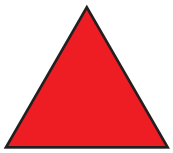
Square		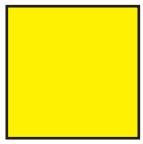
Pentago		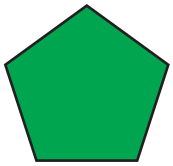
Hexago		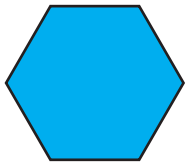
Heptago		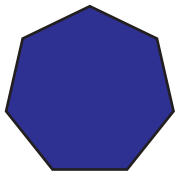
Octago		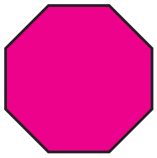
Nonagon	9	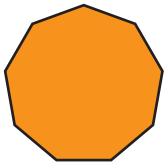
Decagon	10	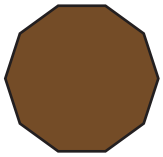

PREVIEW

Gain complete access to the largest collection of worksheets in all subjects!

Members, please log in to download this worksheet.

Not a member? Please sign up to gain complete access.

www.mathworksheets4kids.com