Name : _____

Prime or Composite

Sheet 2

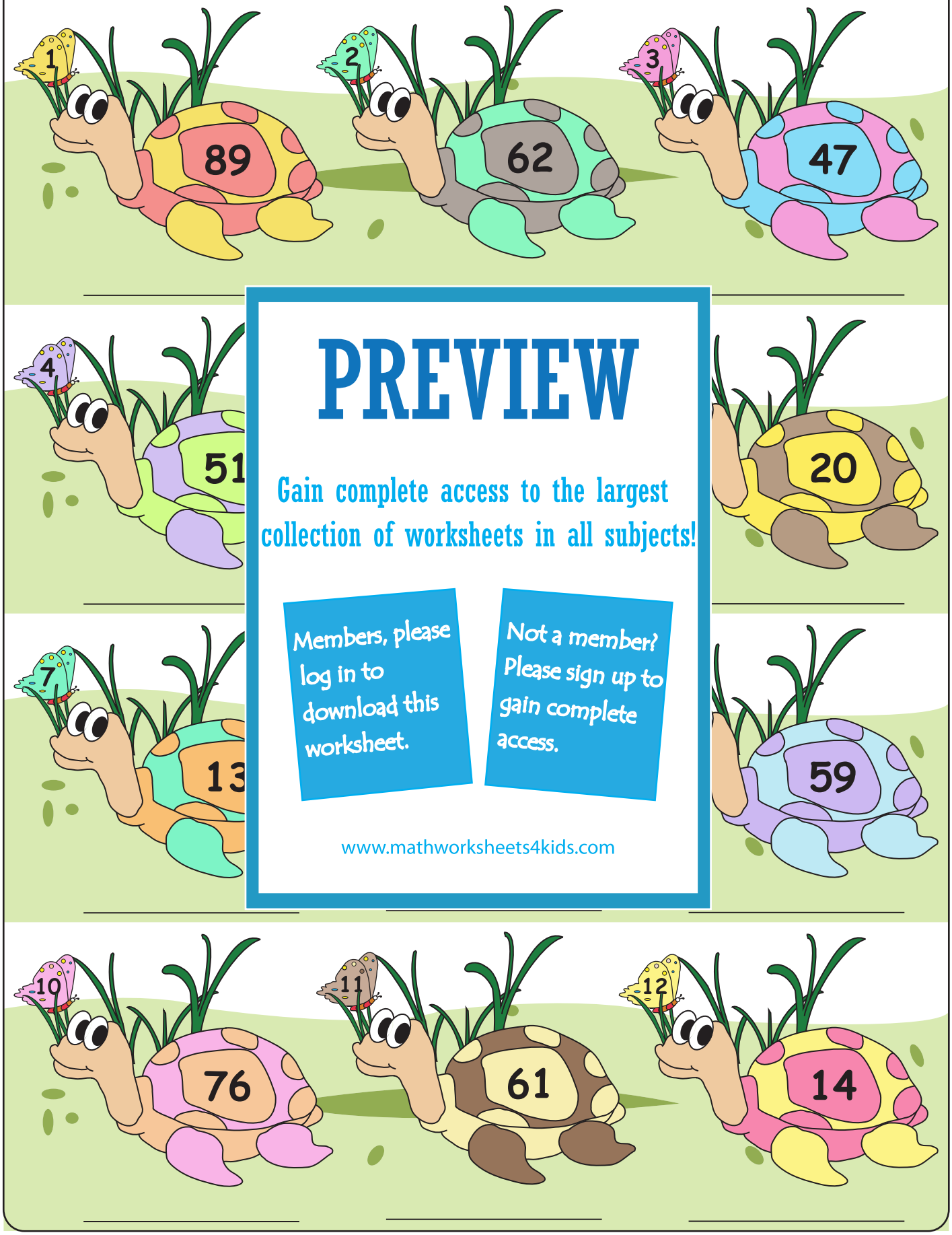

Write whether the number on each tortoise is prime or composite.

PREVIEW

Gain complete access to the largest collection of worksheets in all subjects!

Members, please log in to download this worksheet.

Not a member? Please sign up to gain complete access.

www.mathworksheets4kids.com