Name : _____

Area of a Square

T1S1

Find the area of each square.

1)

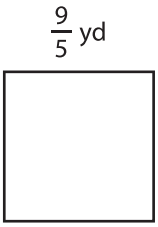

Area =

2)

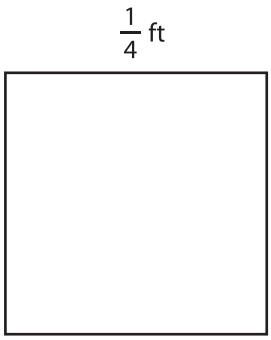

Area =

3)

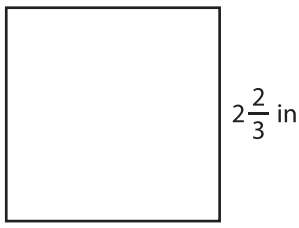

Area =

4)

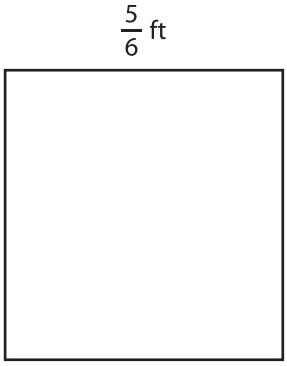

Area =

5)

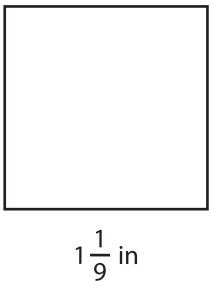

Area =

6)

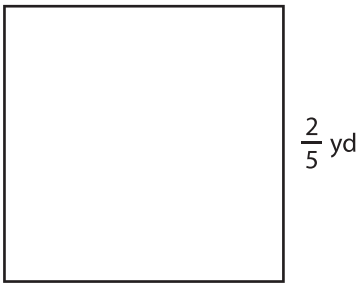

Area =

7)

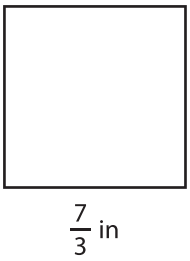

Area =

8)

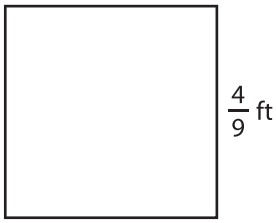

Area =

9)

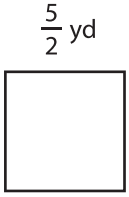

Area =