Name : _____ Score : _____

Count & Subtract

Subtraction within 5: S3

1) 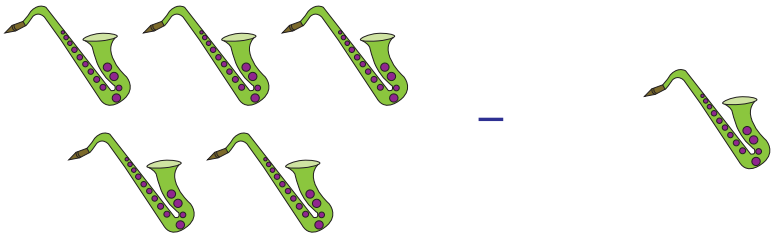 – = ☐

2) 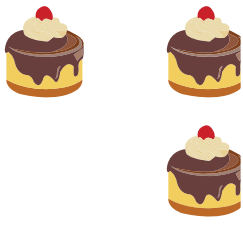 = ☐

3) 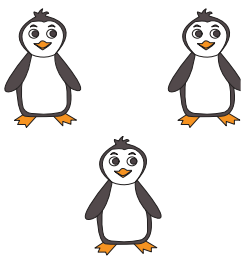 = ☐

4) 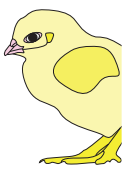 = ☐

5) 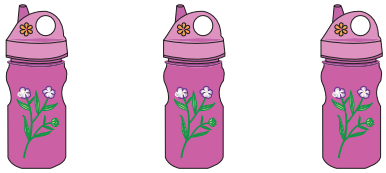 – 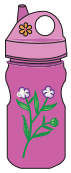 = ☐

PREVIEW

Gain complete access to the largest collection of worksheets in all subjects!

Members, please log in to download this worksheet.

Not a member? Please sign up to gain complete access.

www.mathworksheets4kids.com