Name : _____

Addition and Subtraction

Within 10: S1

1) 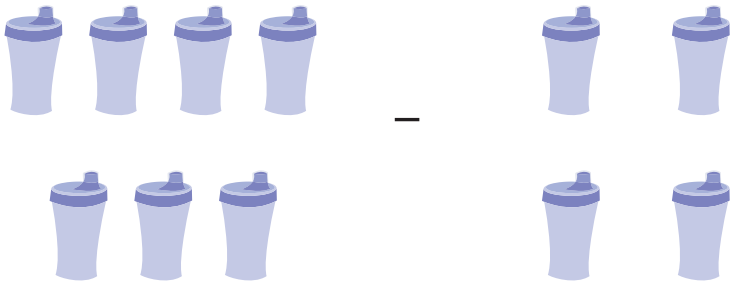 – =

2) 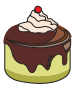 =

3) 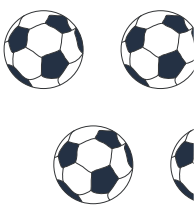 =

4) 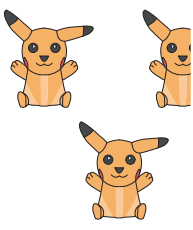 =

5) 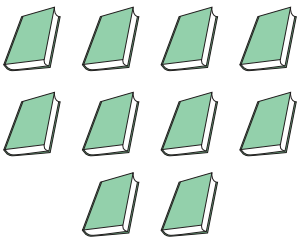 – 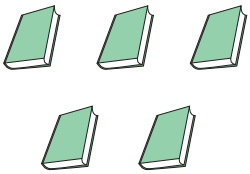 =

PREVIEW

Gain complete access to the largest collection of worksheets in all subjects!

Members, please log in to download this worksheet.

Not a member? Please sign up to gain complete access.

www.mathworksheets4kids.com