Student Name: _____ **Score:**

Interior, Exterior and On the Angle

State whether the given point is interior, exterior or on the angle:

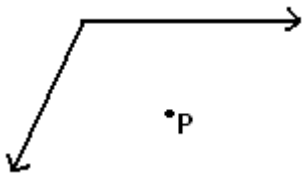 Answer: _____	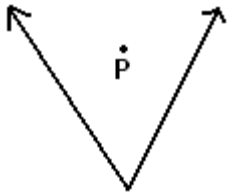 Answer: _____
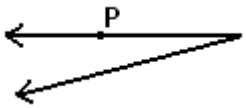 Answer: _____	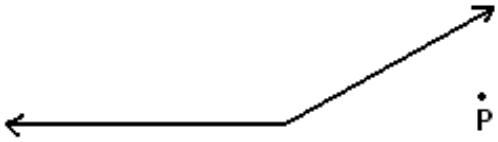 Answer: _____
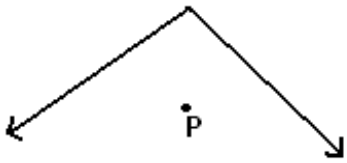 Answer: _____	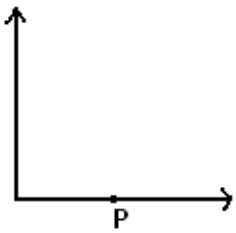 Answer: _____
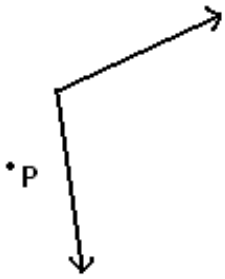 Answer: _____	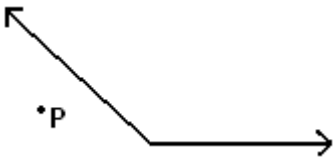 Answer: _____

Student Name: _____ **Score:**

Answers

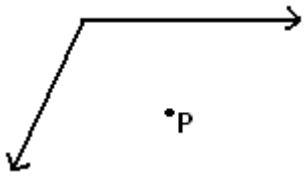 Answer: Interior	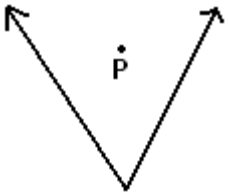 Answer: Interior
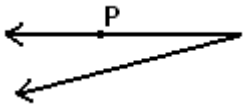 Answer: On the angle	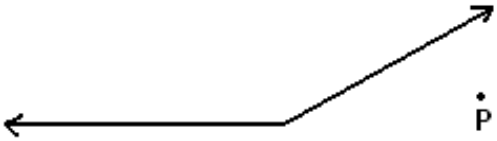 Answer: Exterior
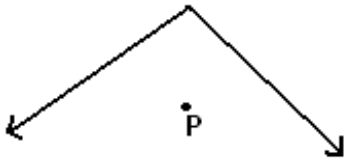 Answer: Interior	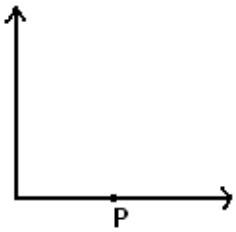 Answer: On the angle
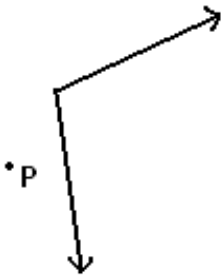 Answer: Exterior	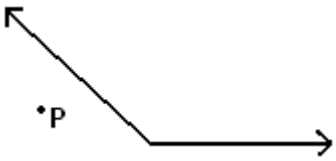 Answer: Exterior