Name : _____ Score : _____

Sheet 1

Big vs Small

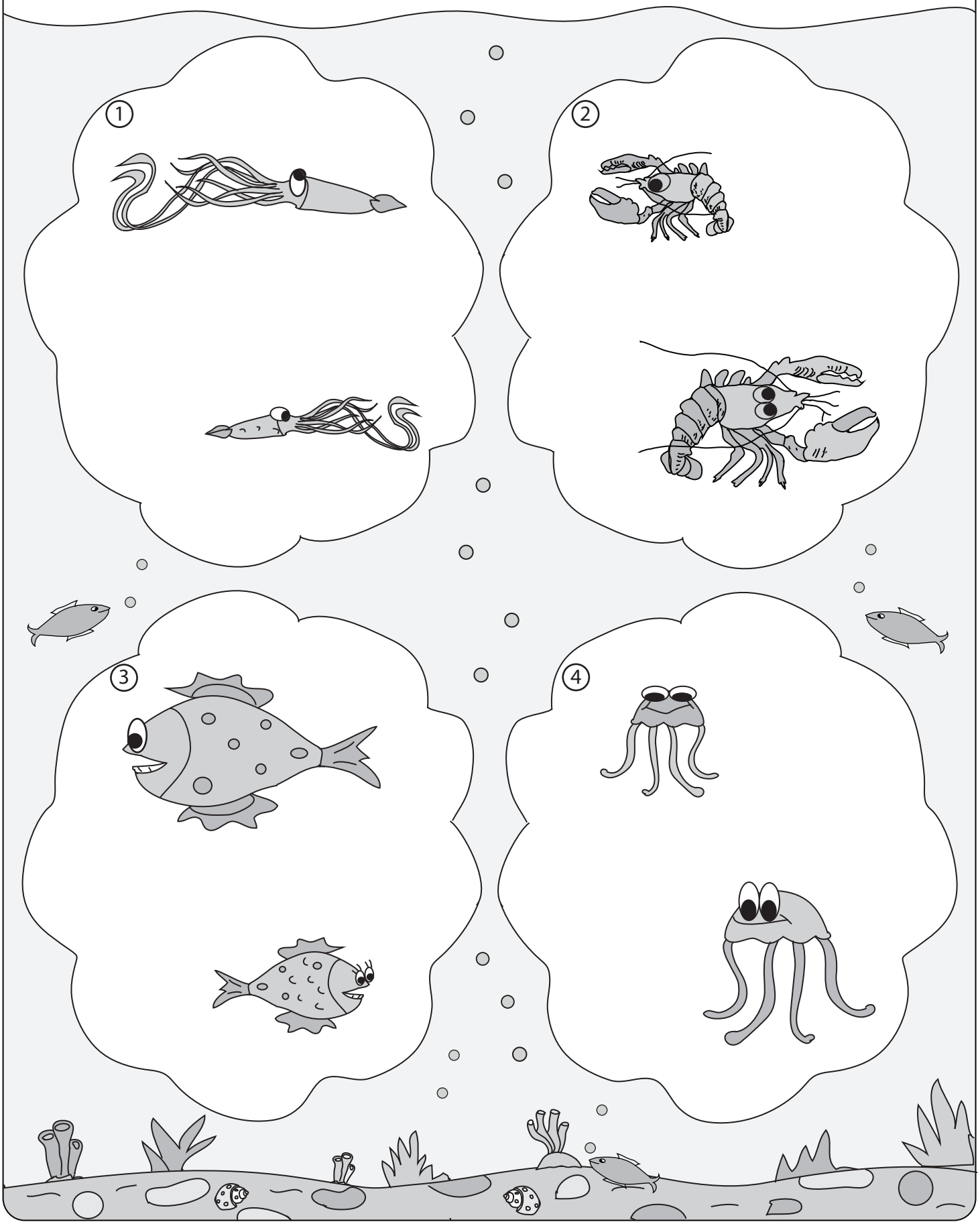

Circle the larger one in each section.

Name : _____ **Answer Key** Score : _____

Sheet 1

Big vs Small

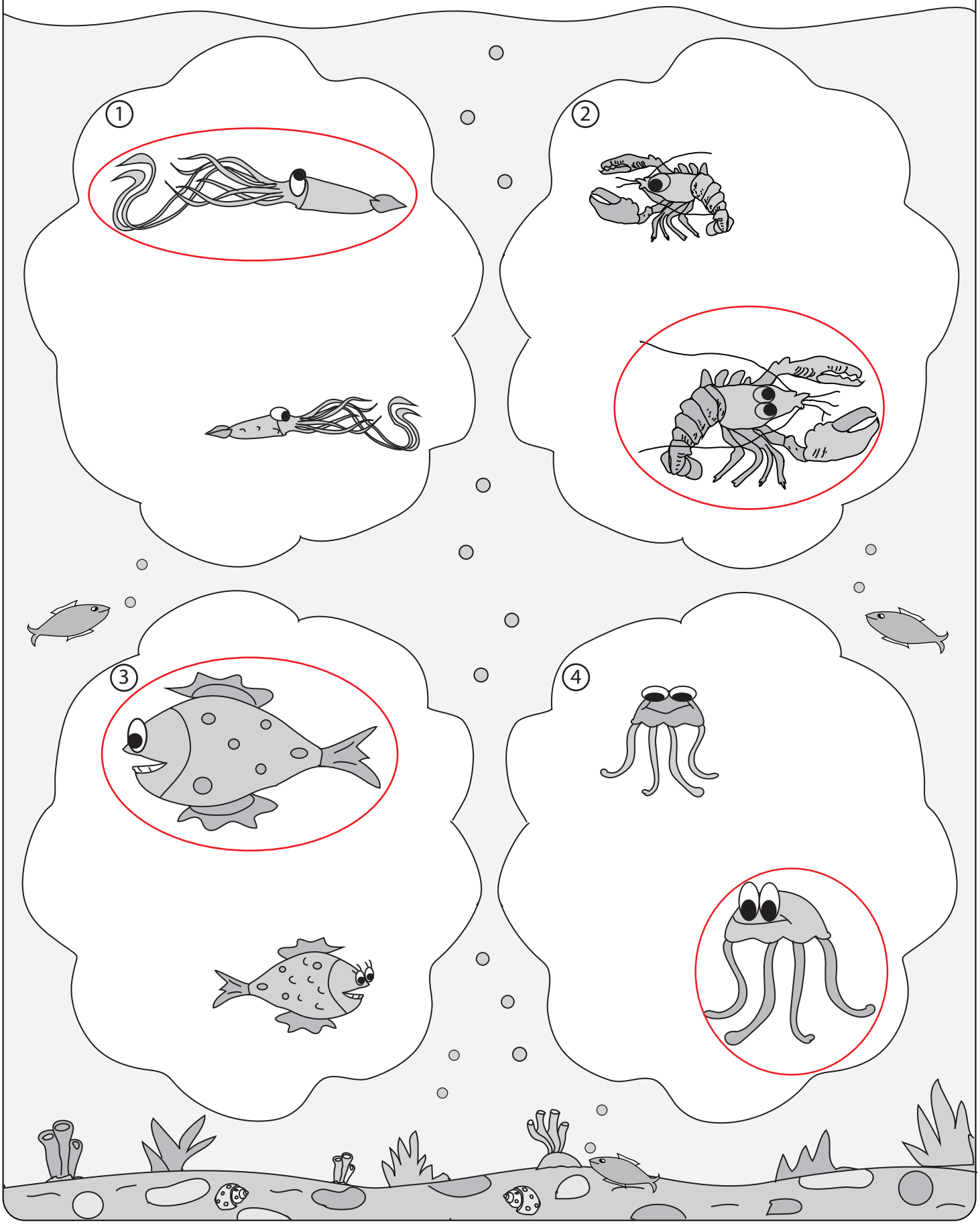

Circle the larger one in each section.