Student Name: _____ **Score:**

Point, Ray, Line and Line Segment

Write whether the given figures are point, ray, line or line segment:

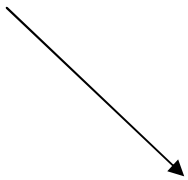 Answer:	Answer:
Answer:	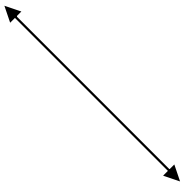 Answer:
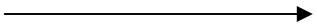 Answer:	Answer:
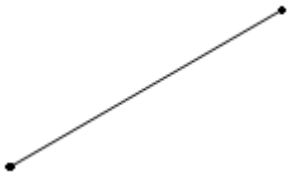 Answer:	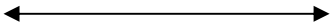 Answer:

Student Name: _____ **Score:**

Answers

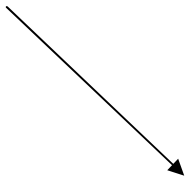 Answer: Ray	Answer: Point
Answer: Line Segment	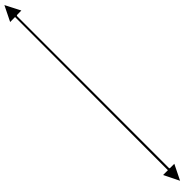 Answer: Line
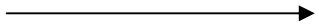 Answer: Ray	Answer: Point
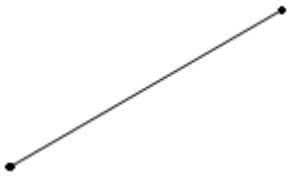 Answer: Line segment	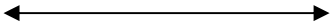 Answer: Line