Student Name: _____ **Score:**

Which is the Taller Animal?

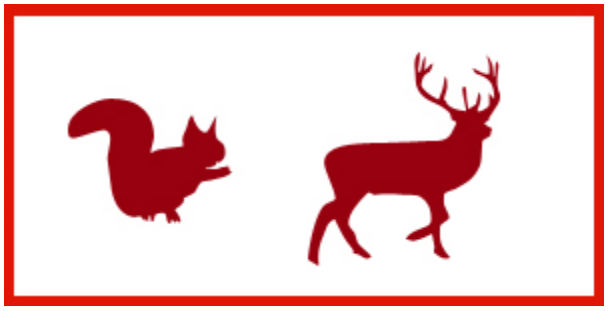

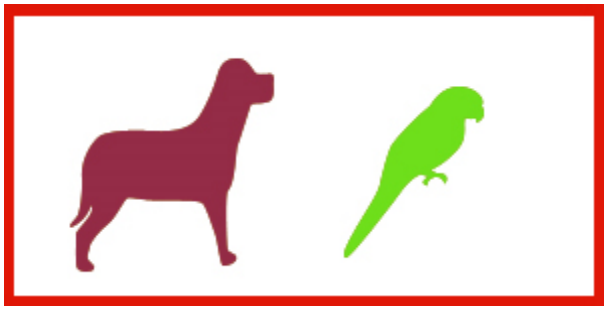

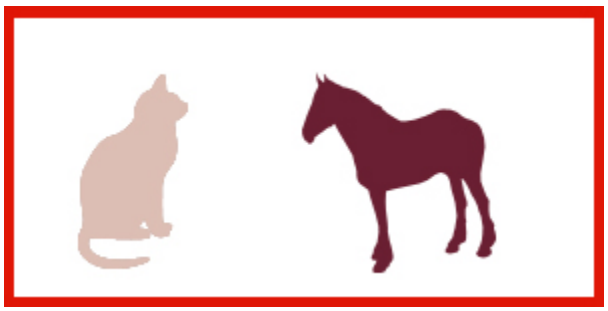

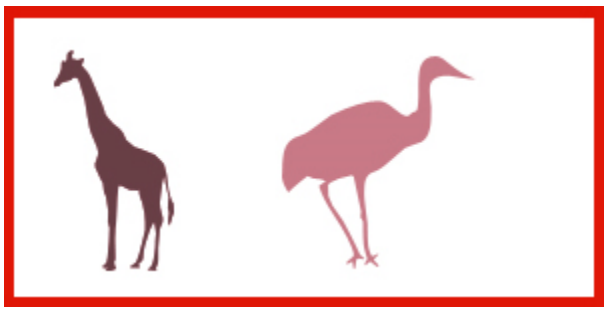

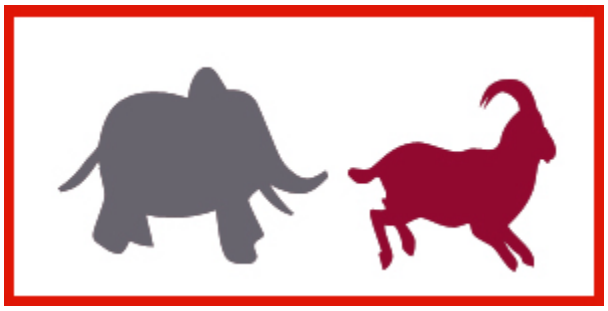

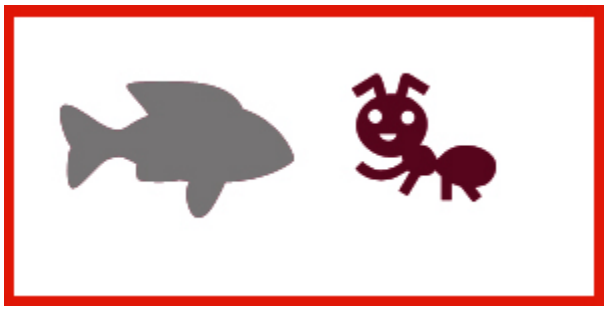

In each set two animals are given. Tick the taller animal:

Student Name: _____ **Score:**

Answers

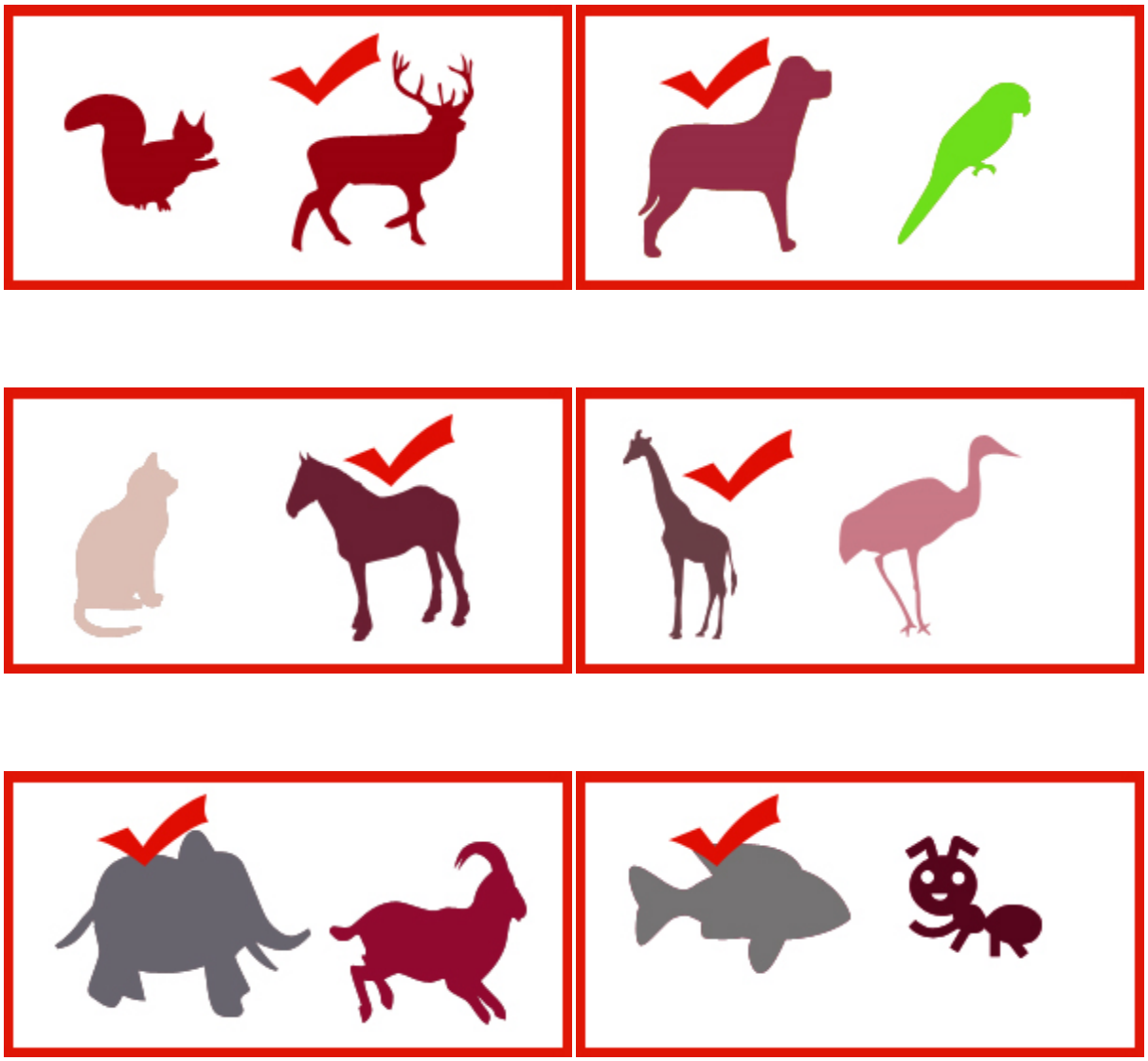