Name : _____ Score : _____

Group in Pairs: Odd & Even

Sheet 1

Circle the pictures into groups of two. Write whether the total is odd or even.

1) 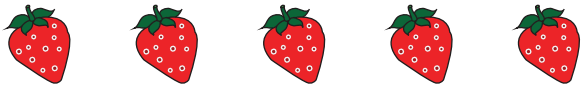

_____

2) 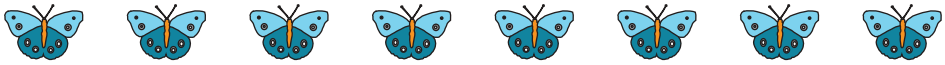

_____

3) 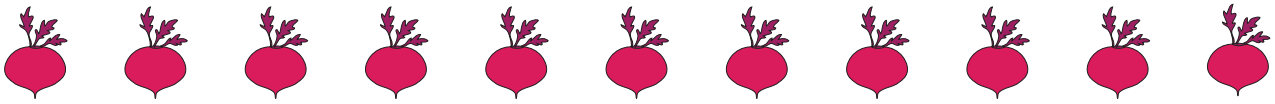

_____

4) 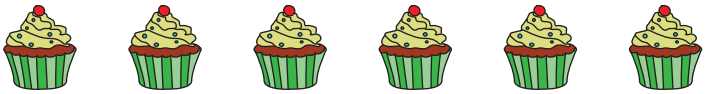

_____

5) 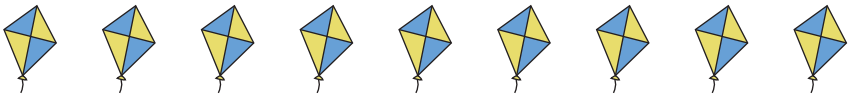

_____

Name : _____ **Answer Key** Score : _____

Group in Pairs: Odd & Even

Sheet 1

Circle the pictures into groups of two. Write whether the total is odd or even.

1) 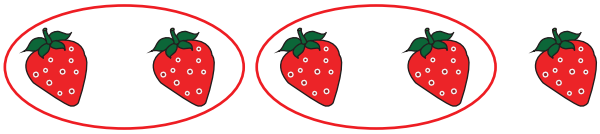

odd

2) 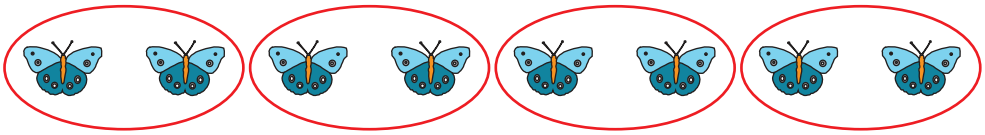

even

3) 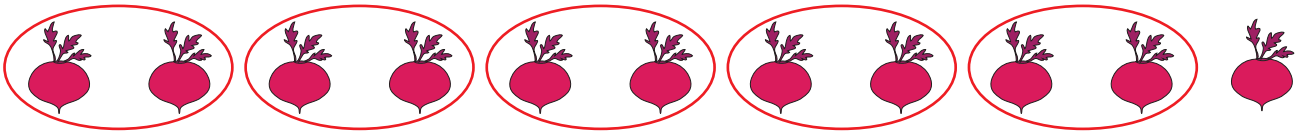

odd

4) 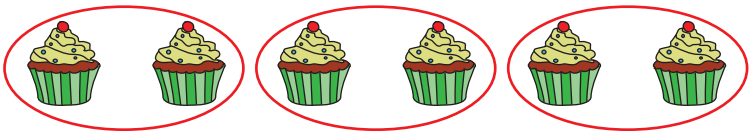

even

5) 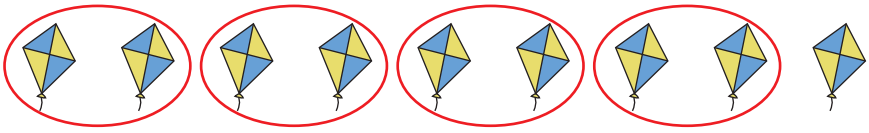

odd