Student Name: _____ **Score:**

Perimeter of Irregular Shapes

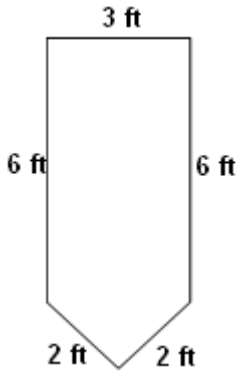

Perimeter= _____

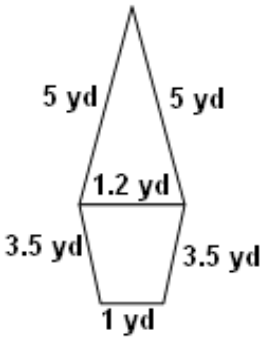

Perimeter= _____

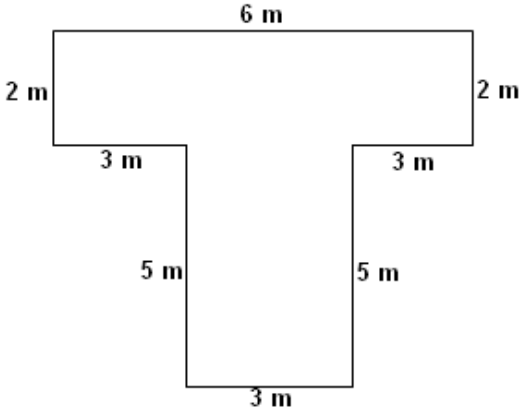

Perimeter= _____

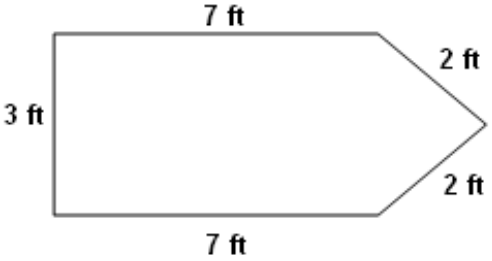

Perimeter= _____

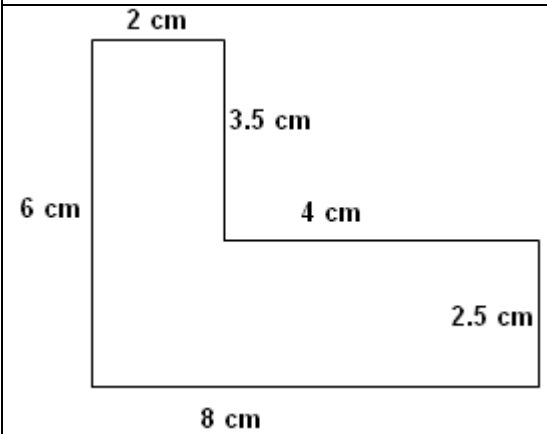

Perimeter= _____

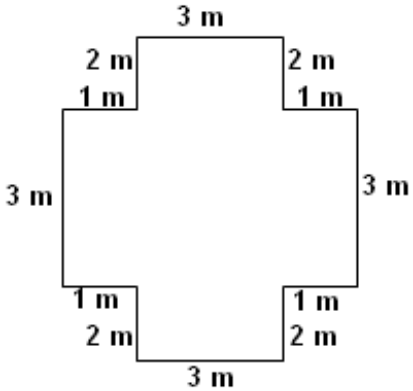

Perimeter= _____

Student Name: _____ **Score:**

Answers

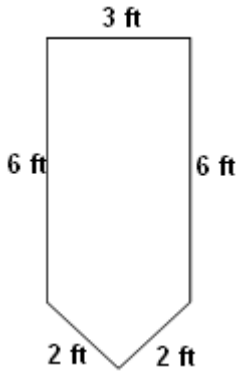

Perimeter= 19 ft

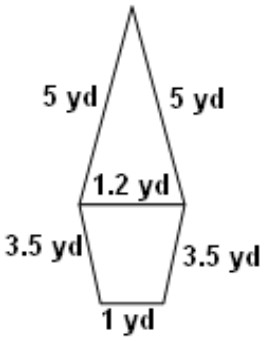

Perimeter= 18 yd

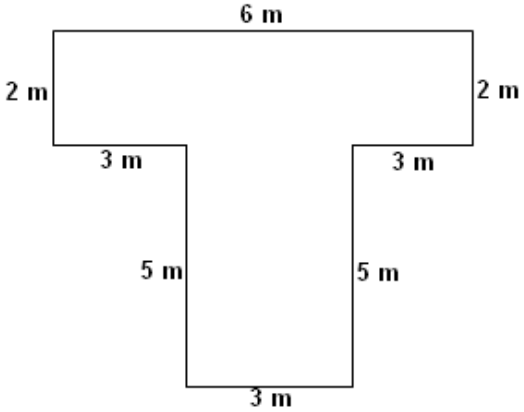

Perimeter= 29 m

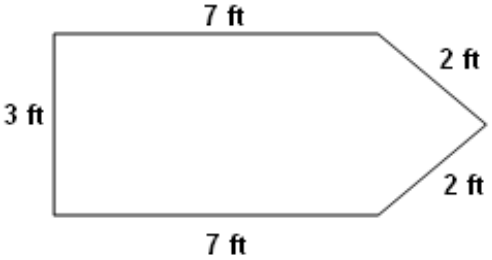

Perimeter= 21 ft

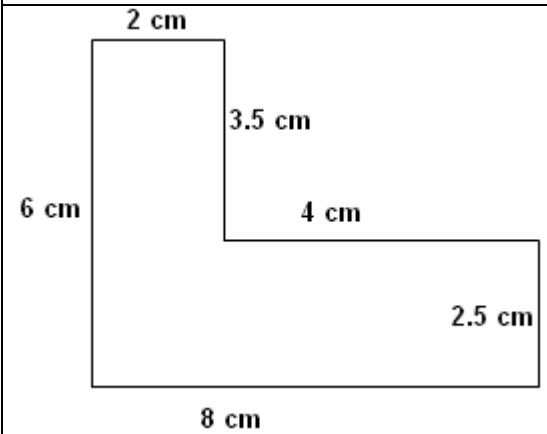

Perimeter= 26 cm

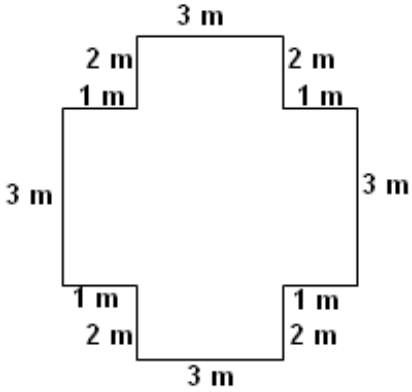

Perimeter= 24 m