Student Name: _____ **Score:**

Perimeter of Kite Worksheet

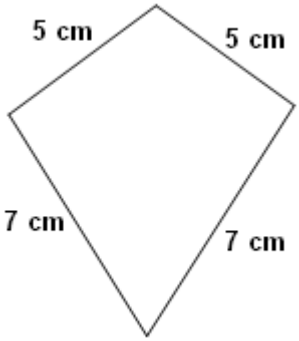

Perimeter= _____

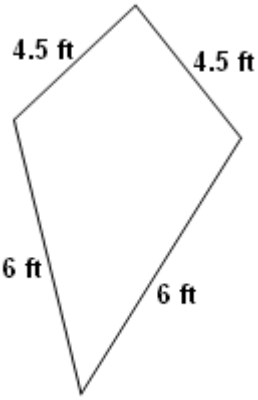

Perimeter= _____

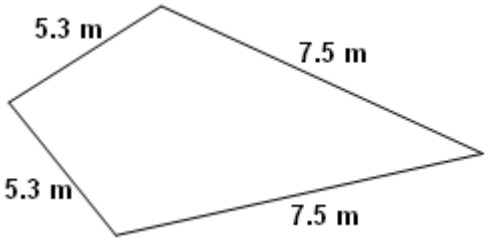

Perimeter= _____

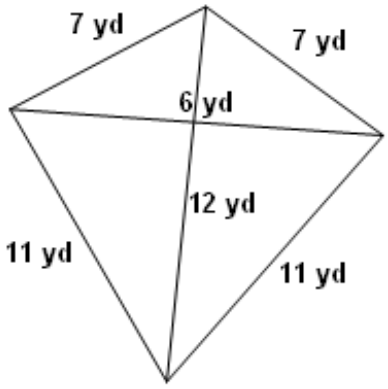

Perimeter= _____

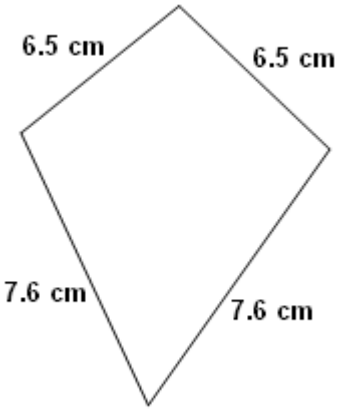

Perimeter= _____

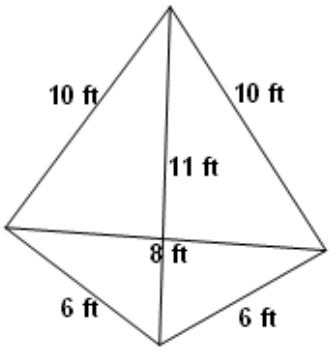

Perimeter= _____

Student Name: _____ **Score:**

Answers

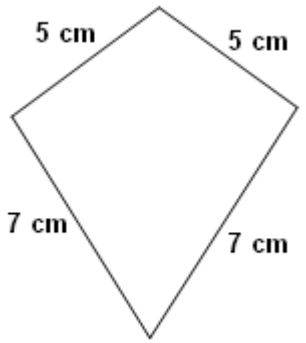

Perimeter= 24 cm

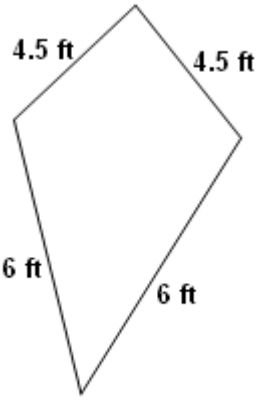

Perimeter= 21 ft

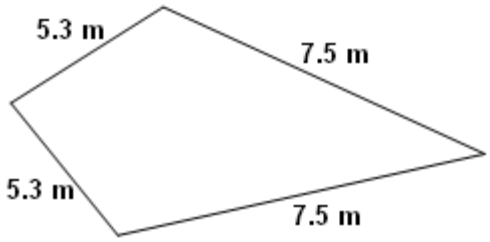

Perimeter= 25.6 m

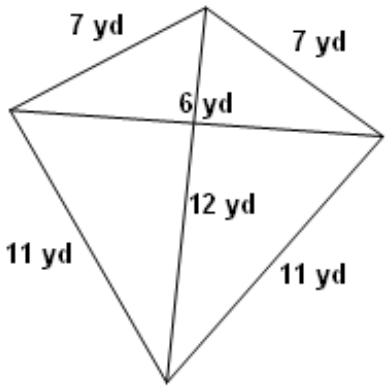

Perimeter= 36 yd

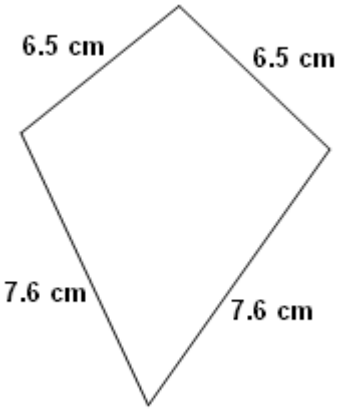

Perimeter= 28.2 cm

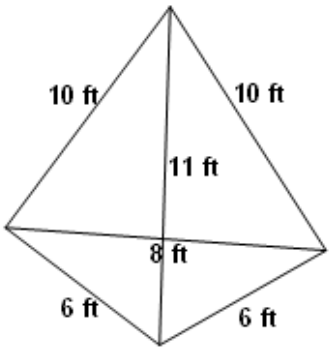

Perimeter= 32 ft