Name : _____ Score : _____

Rectangle-Area

ES1

Find the area of each rectangle.

1)

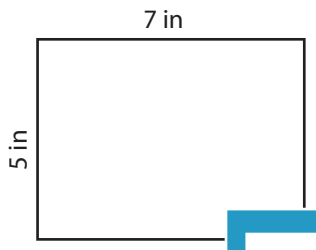

Area = _____

2)

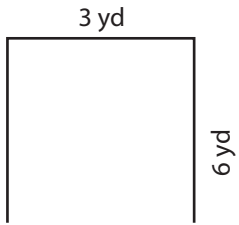

3)

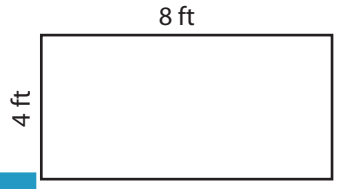

rea = _____

4)

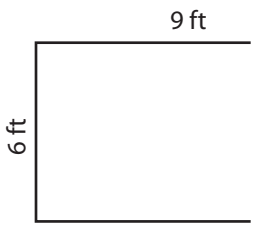

Area = _____

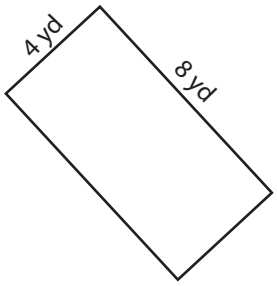

rea = _____

PREVIEW

Access the largest collection of worksheets for just $19.95 per year!

Members, please log in to download this worksheet.

Log in

Not a member? Please sign up to gain complete access.

Sign up

www.mathworksheets4kids.com

7)

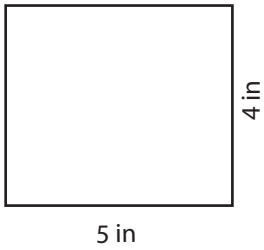

Area = _____

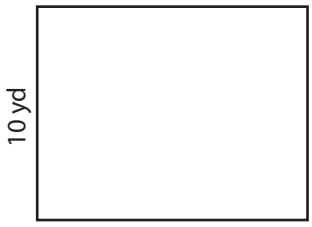

Area = _____

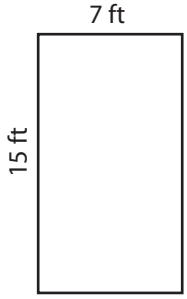

Area = _____

Name : _____ Score : _____

Answer key

Rectangle-Area

ES1

Find the area of each rectangle.

1)

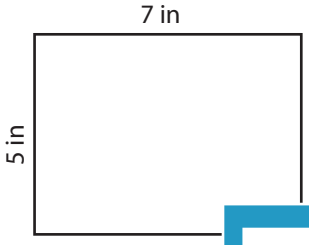

Area = **35 in²**

2)

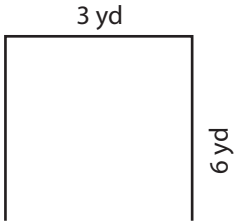

3)

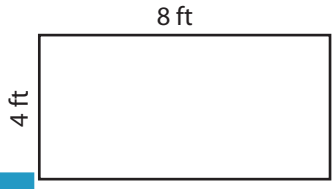

rea = **32 ft²**

4)

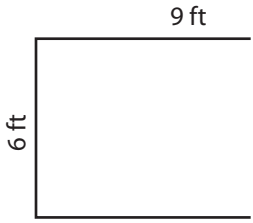

Area = **54 ft²**

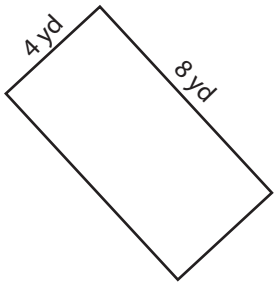

rea = **32 yd²**

PREVIEW

Access the largest collection of worksheets for just **$19.95** per year!

Members, please log in to download this worksheet.

Log in

Not a member? Please sign up to gain complete access.

Sign up

www.mathworksheets4kids.com

7)

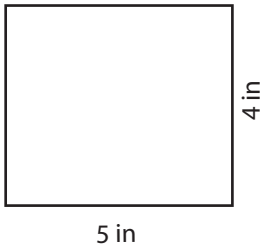

Area = **20 in²**

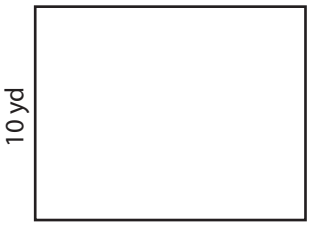

Area = **120 yd²**

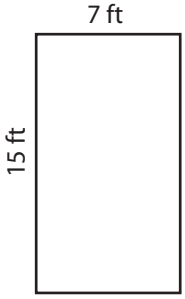

Area = **105 ft²**