Name : _____

Skip Counting by 7s

Type 1: S4

Count by 7s, and fill in the missing numbers on the fish.

1)

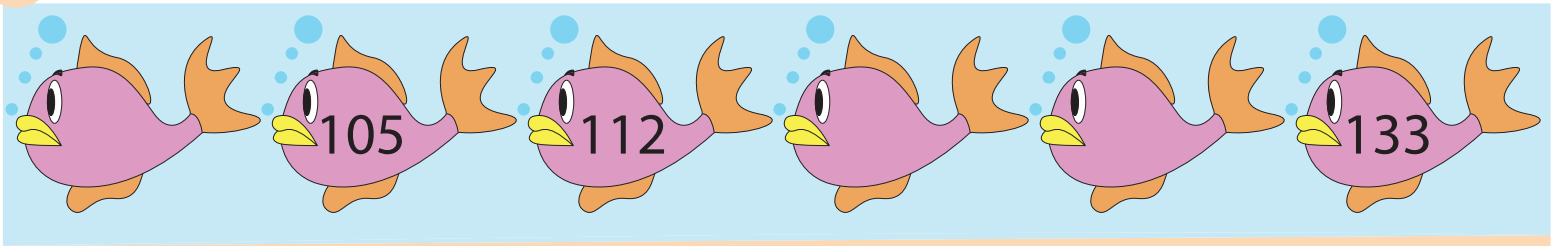

2)

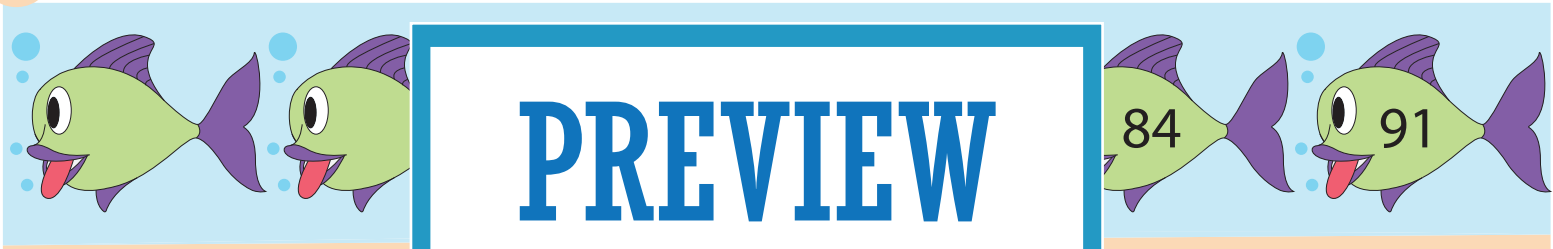

3)

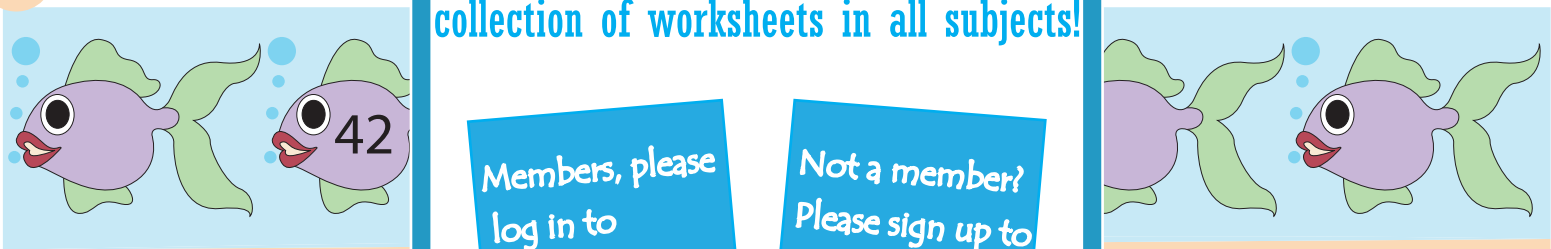

4)

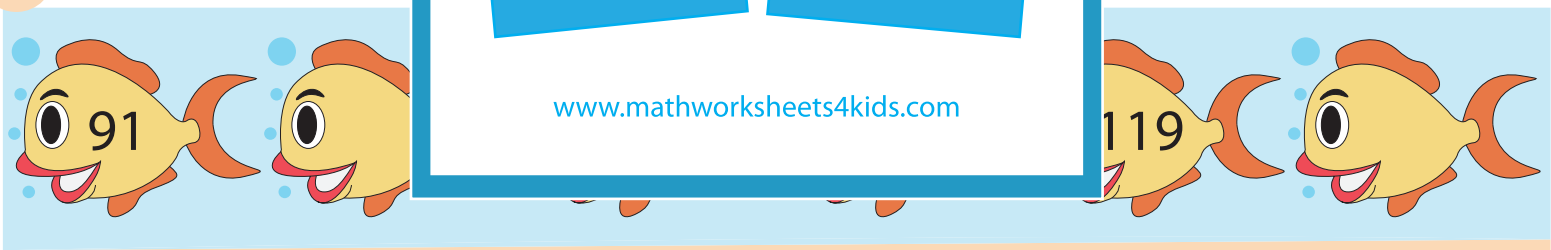

5)

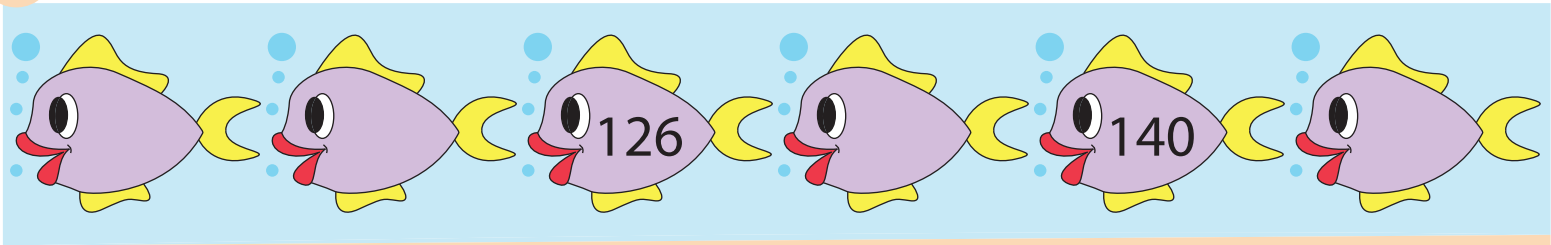

PREVIEW

Gain complete access to the largest collection of worksheets in all subjects!

Members, please log in to download this worksheet.

Not a member? Please sign up to gain complete access.

www.mathworksheets4kids.com