Name : _____ Score : _____

DS2

Measuring Weight - Customary Units

Measure the weight of each object.

1)

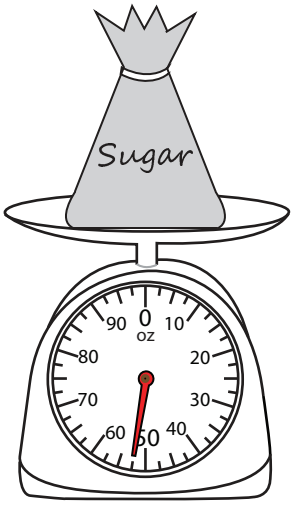

_____ oz

2)

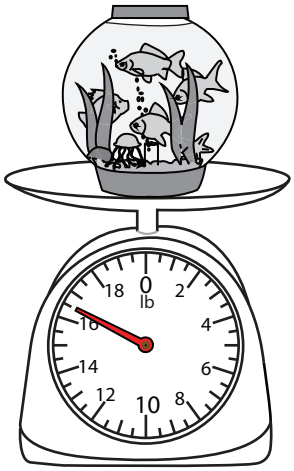

_____ lb

3)

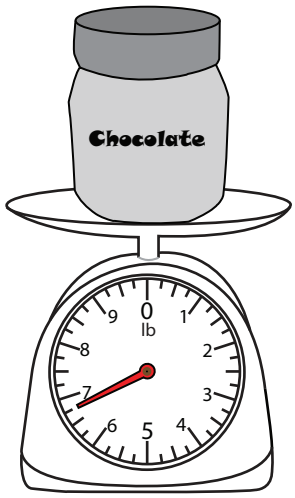

_____ lb

4)

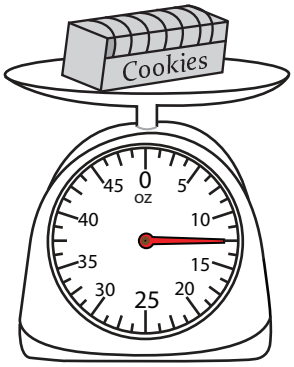

_____ oz

5)

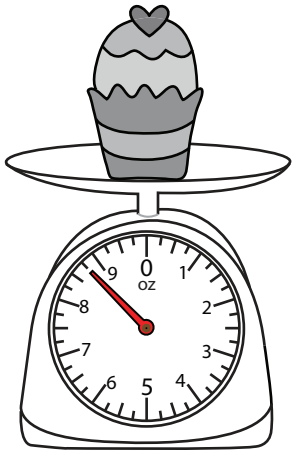

_____ oz

6)

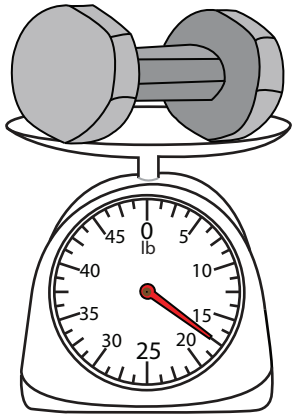

_____ lb

7)

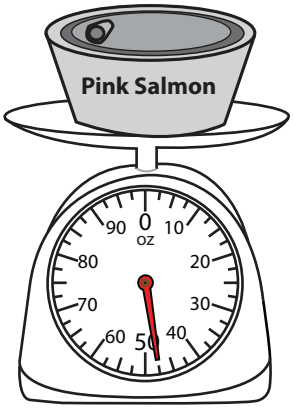

_____ oz

8)

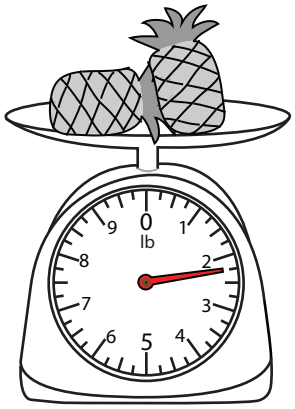

_____ lb

9)

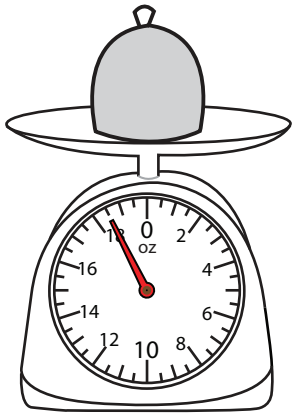

_____ oz

Name : _____ **Answer key** Score : _____

DS2

Measuring Weight - Customary Units

Measure the weight of each object.

1)

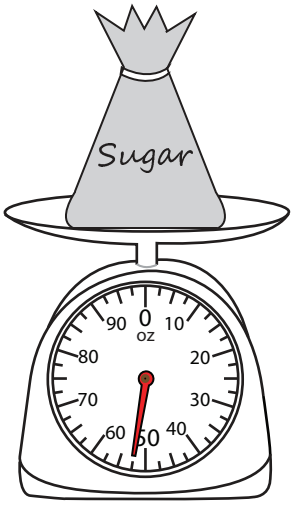

$52\frac{1}{2}$ oz

2)

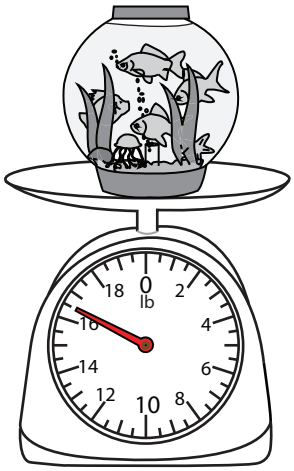

$16\frac{1}{2}$ lb

3)

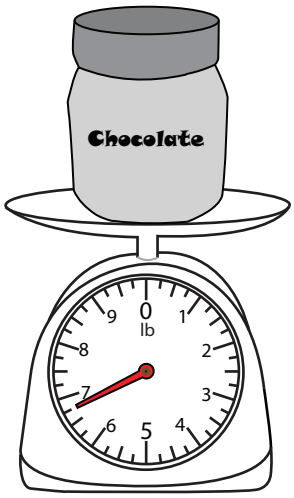

$6\frac{3}{4}$ lb

4)

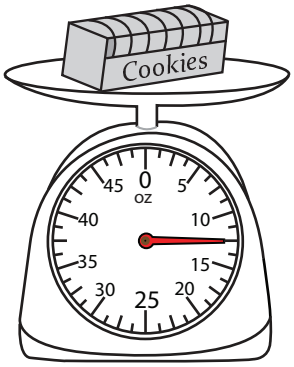

$12\frac{1}{2}$ oz

5)

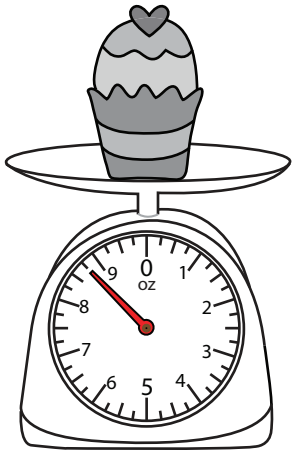

$8\frac{3}{4}$ oz

6)

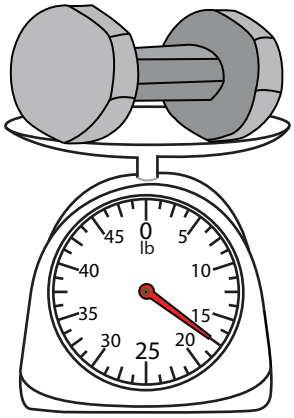

$17\frac{1}{2}$ lb

7)

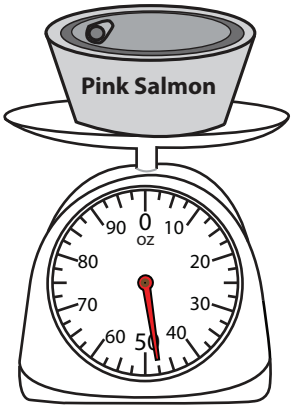

$47\frac{1}{2}$ oz

8)

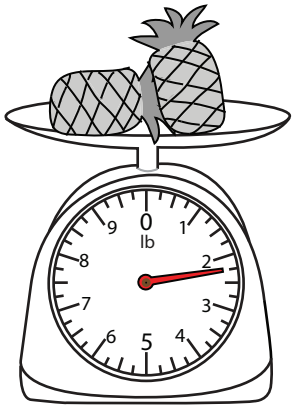

$2\frac{1}{4}$ lb

9)

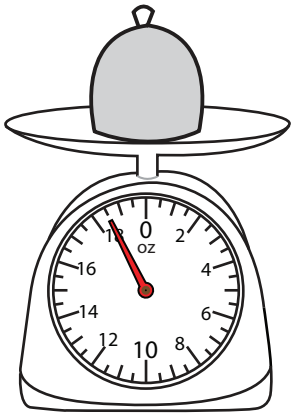

$18\frac{1}{2}$ oz