Name : _____ Score : _____

DS3

Measuring Weight - Customary Units

Measure the weight of each object.

1)

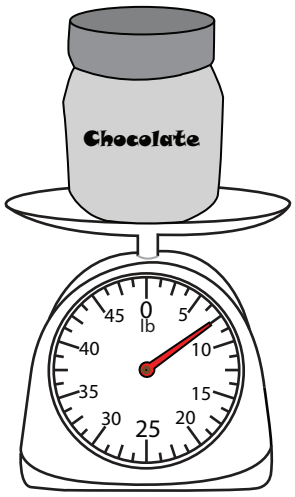

_____ lb

2)

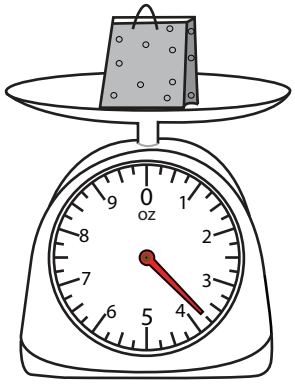

_____ oz

3)

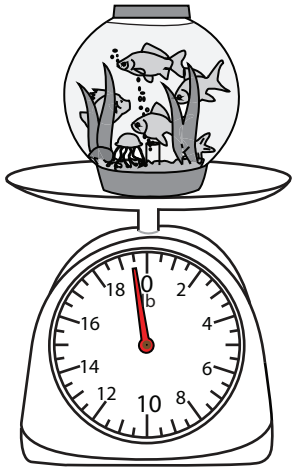

_____ lb

4)

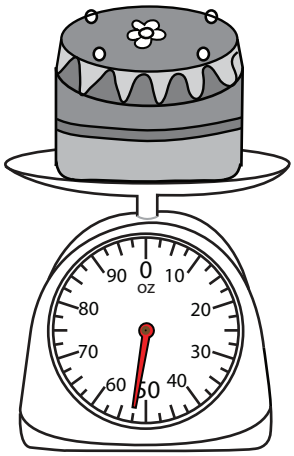

_____ oz

5)

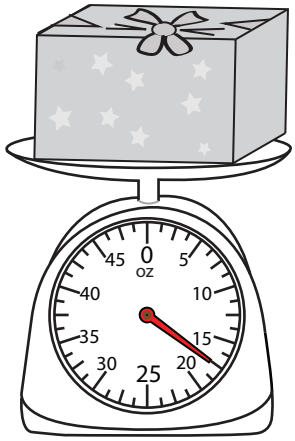

_____ oz

6)

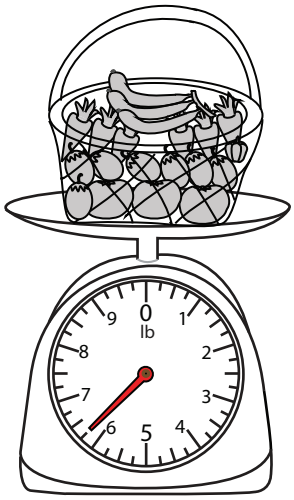

_____ lb

7)

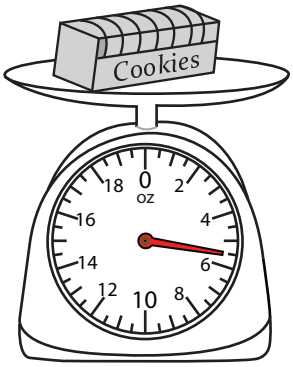

_____ oz

8)

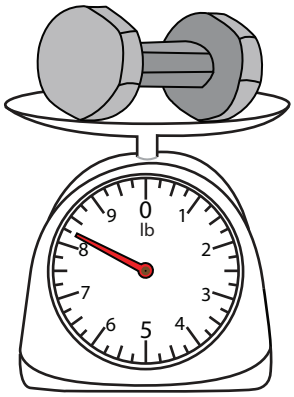

_____ lb

9)

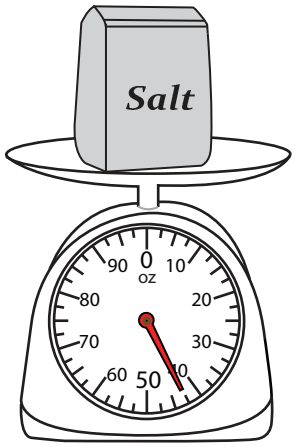

_____ oz

Name : _____ **Answer key** Score : _____

DS3

Measuring Weight - Customary Units

Measure the weight of each object.

1)

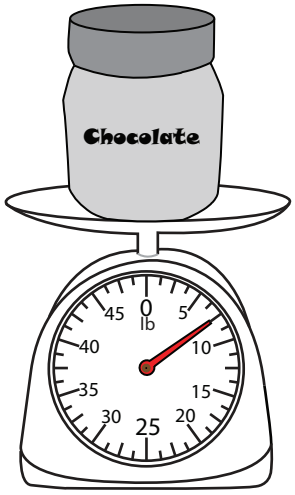

$7\frac{1}{2}$ lb

2)

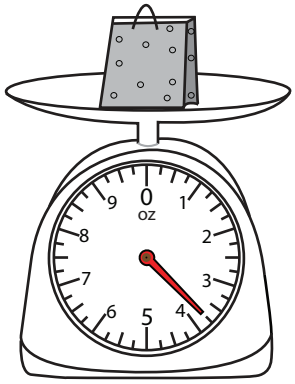

$3\frac{3}{4}$ oz

3)

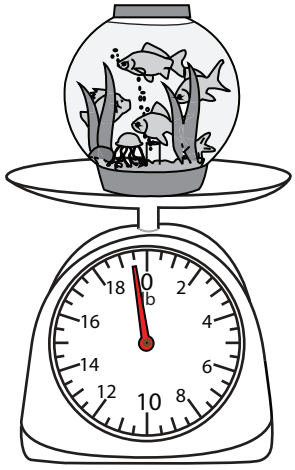

$19\frac{1}{2}$ lb

4)

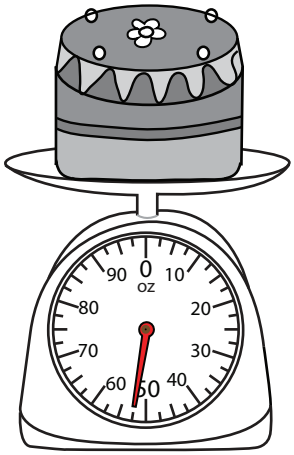

$52\frac{1}{2}$ oz

5)

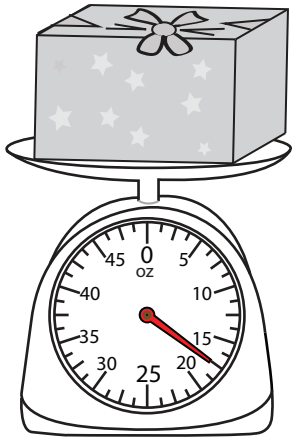

$17\frac{1}{2}$ oz

6)

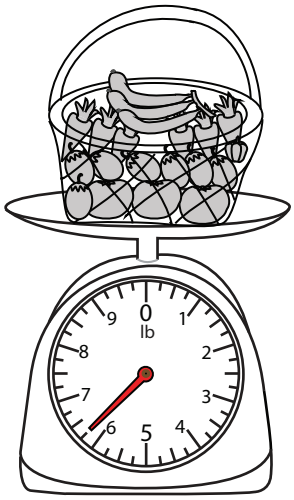

$6\frac{1}{4}$ lb

7)

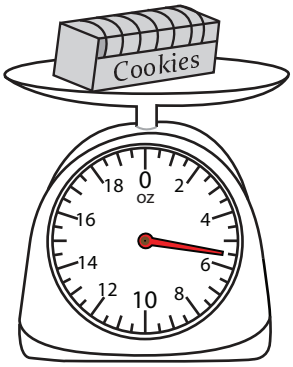

$5\frac{1}{2}$ oz

8)

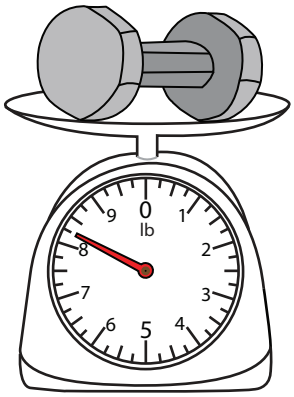

$8\frac{1}{4}$ lb

9)

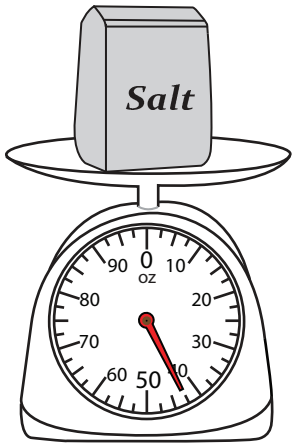

$42\frac{1}{2}$ oz