Name : _____ Score : _____

MS2

Measuring Weight - Customary Units

Measure the weight of each object.

1)

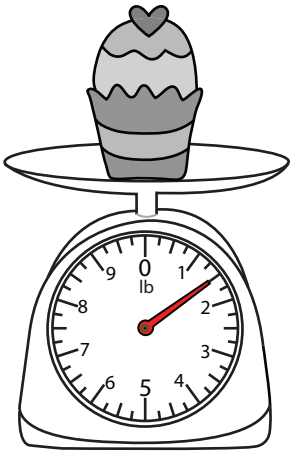

_____ lb

2)

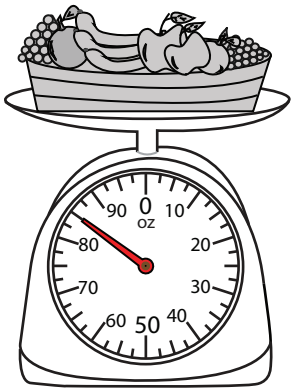

_____ oz

3)

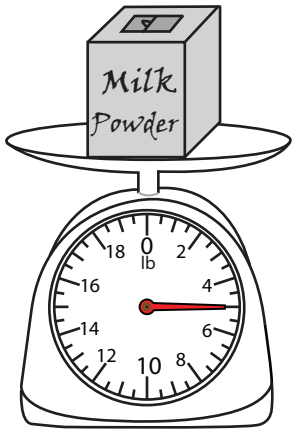

_____ lb

4)

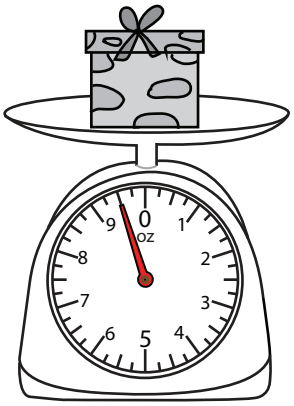

_____ oz

5)

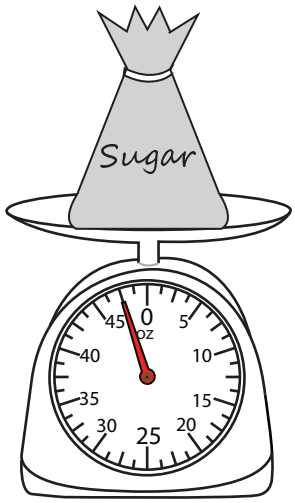

_____ oz

6)

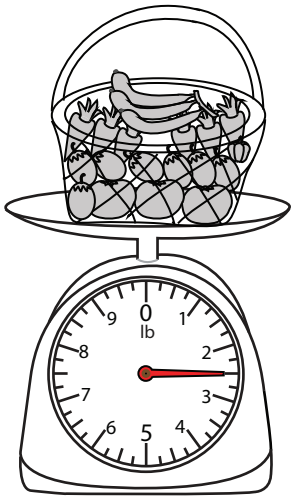

_____ lb

7)

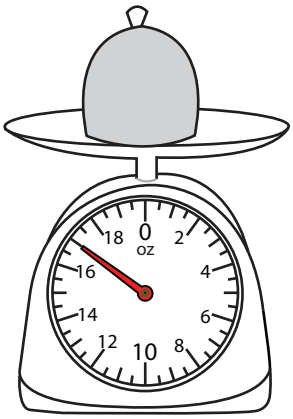

_____ oz

8)

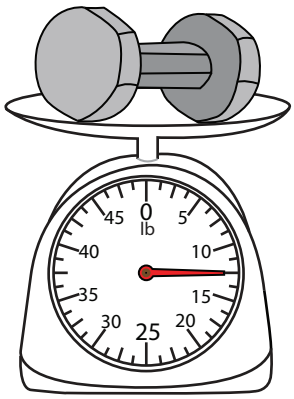

_____ lb

9)

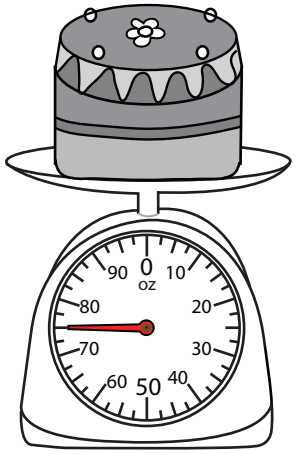

_____ oz

Name : _____ **Answer key** Score : _____

MS2

Measuring Weight - Customary Units

Measure the weight of each object.

1)

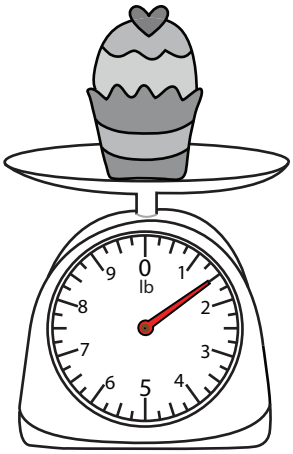

$1\frac{1}{2}$ lb

2)

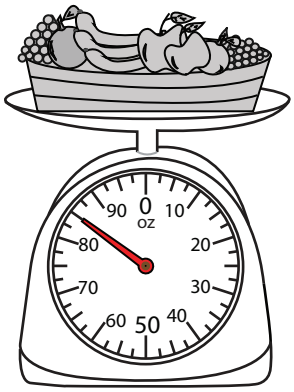

85 oz

3)

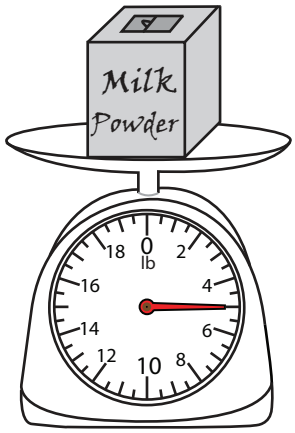

5 lb

4)

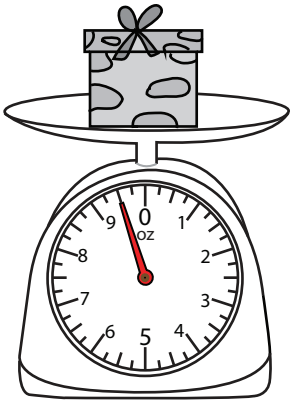

$9\frac{1}{2}$ oz

5)

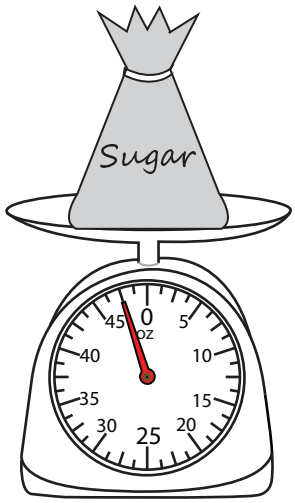

$47\frac{1}{2}$ oz

6)

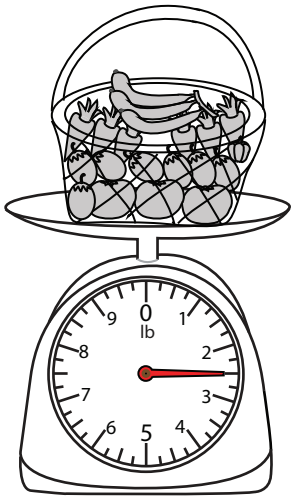

$2\frac{1}{2}$ lb

7)

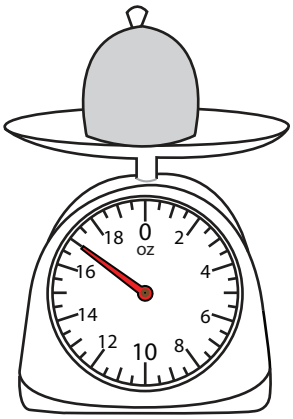

17 oz

8)

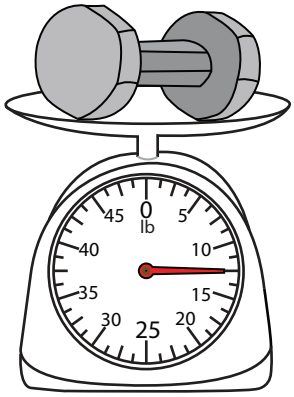

$12\frac{1}{2}$ lb

9)

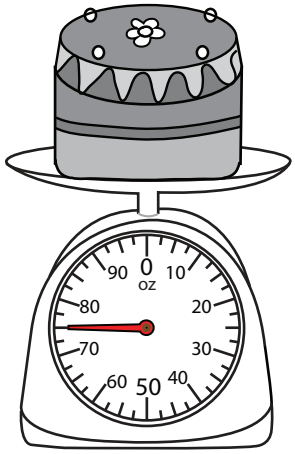

75 oz