Name : _____ Score : _____

MS3

Measuring Weight - Customary Units

Measure the weight of each object.

1)

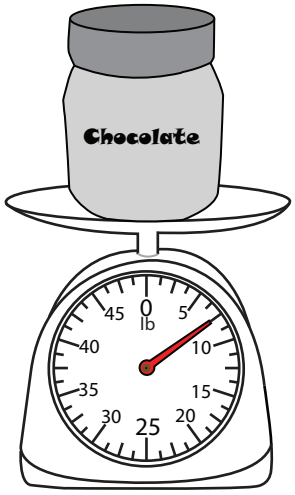

_____ lb

2)

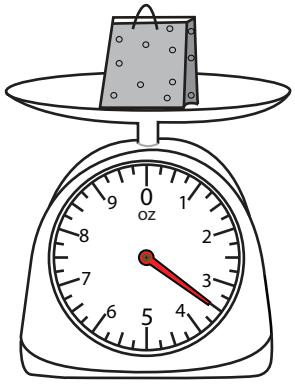

_____ oz

3)

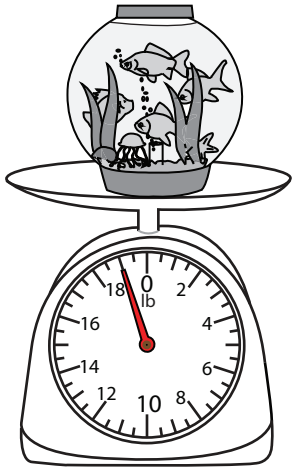

_____ lb

4)

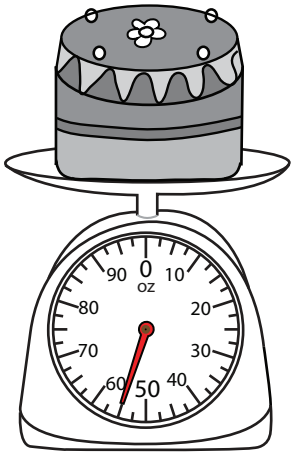

_____ oz

5)

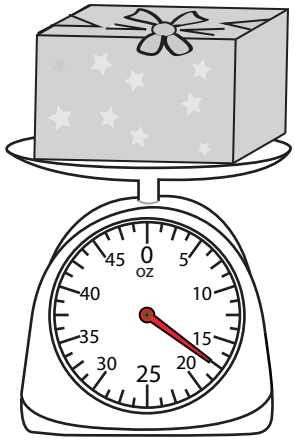

_____ oz

6)

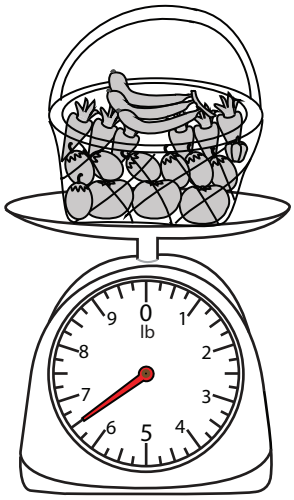

_____ lb

7)

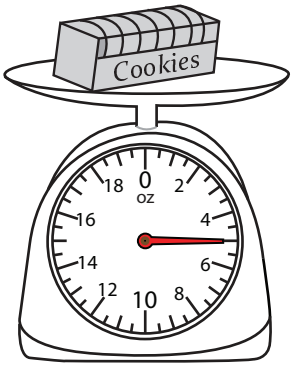

_____ oz

8)

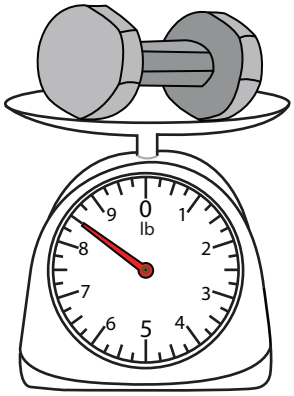

_____ lb

9)

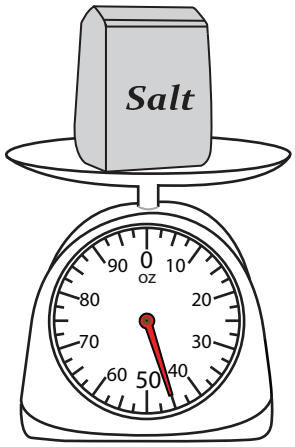

_____ oz

Name : _____ **Answer key** Score : _____

MS3

Measuring Weight - Customary Units

Measure the weight of each object.

1)

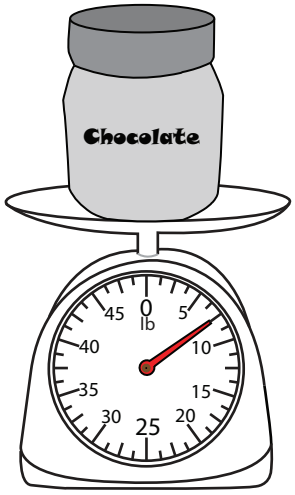

$7\frac{1}{2}$ lb

2)

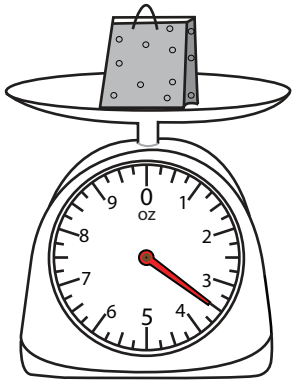

$3\frac{1}{2}$ oz

3)

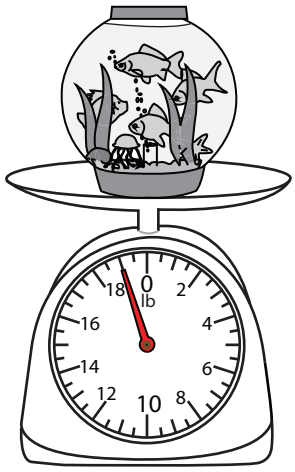

19 lb

4)

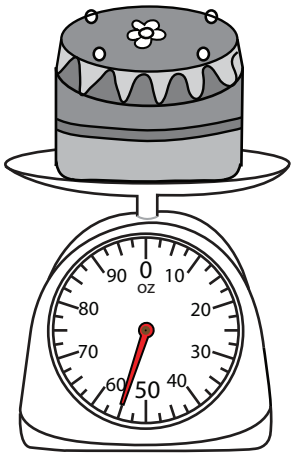

55 oz

5)

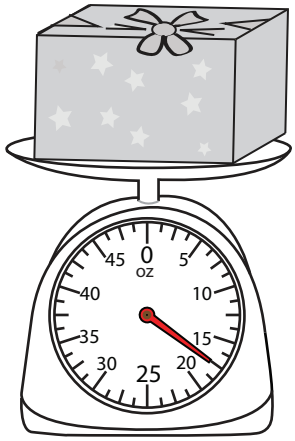

$17\frac{1}{2}$ oz

6)

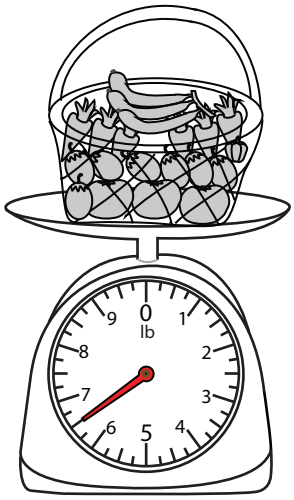

$6\frac{1}{2}$ lb

7)

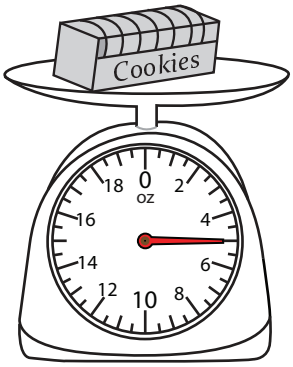

5 oz

8)

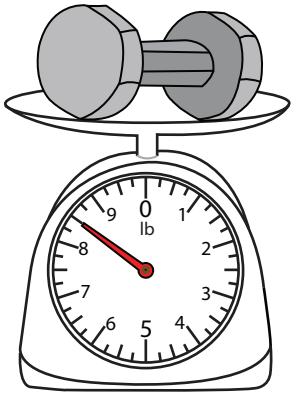

$8\frac{1}{2}$ lb

9)

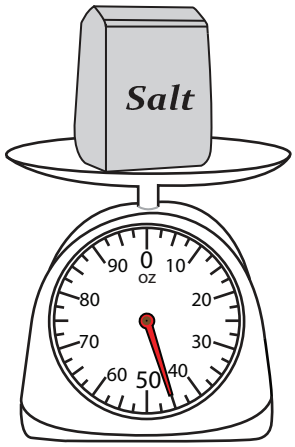

45 oz