Name : _____ Score : _____

ES1

Measuring Weight - Metric Units

Measure the weight of each object.

1)

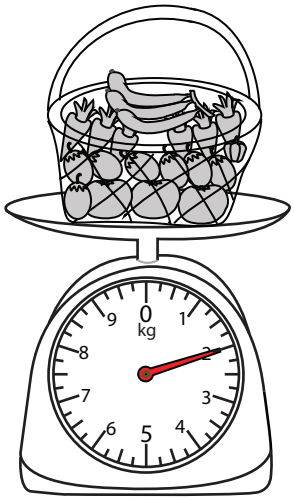

_____ kg

2)

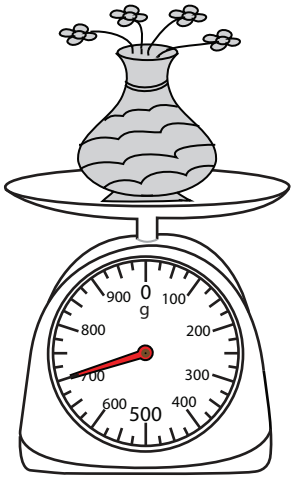

_____ g

3)

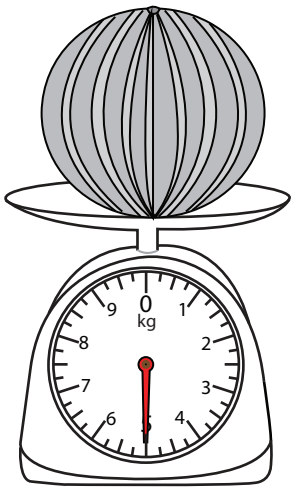

_____ kg

4)

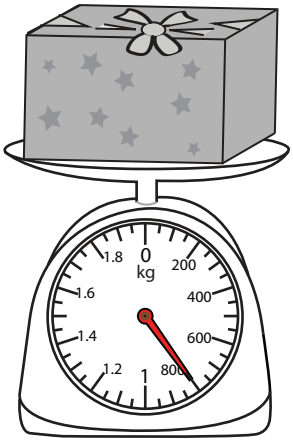

_____ g

5)

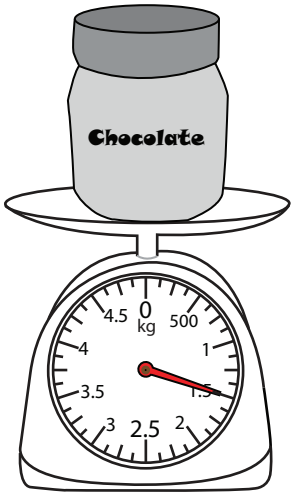

_____ kg

6)

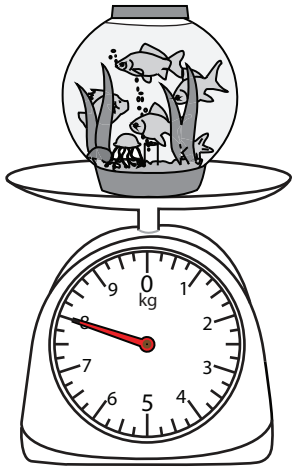

_____ kg

7)

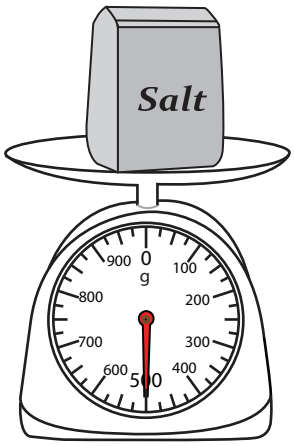

_____ g

8)

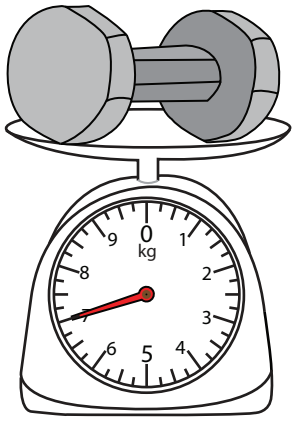

_____ kg

9)

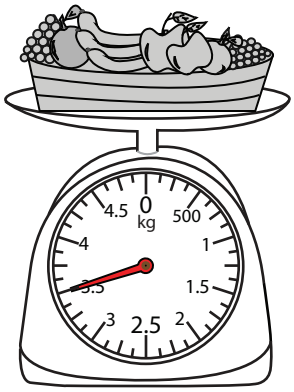

_____ kg

Name : _____ **Answer key** Score : _____

ES1

Measuring Weight - Metric Units

Measure the weight of each object.

1)

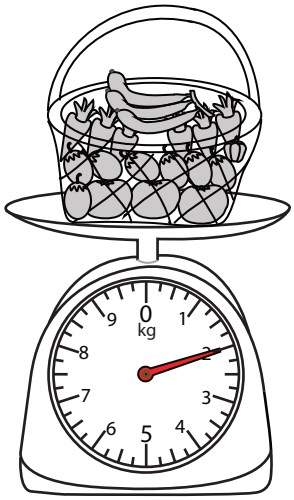

2)

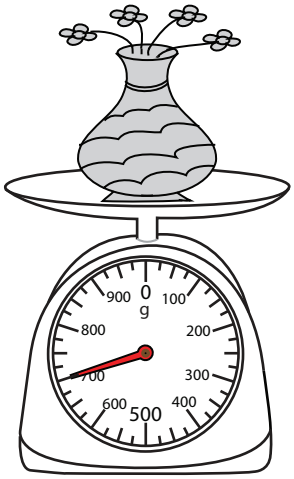

3)

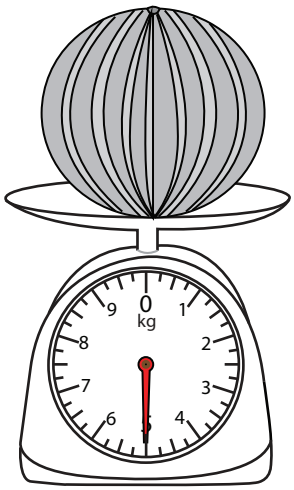

2 kg

700 g

5 kg

4)

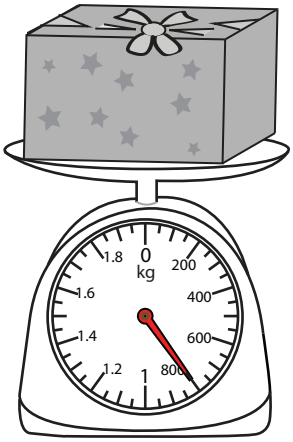

5)

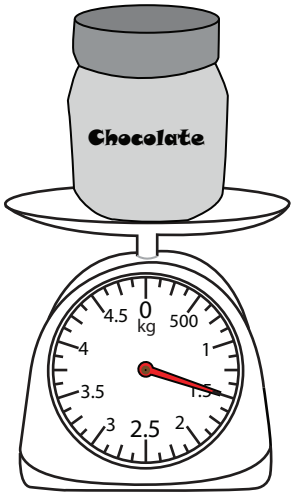

6)

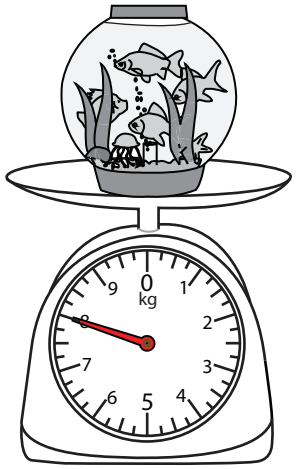

800 g

1.5 kg

8 kg

7)

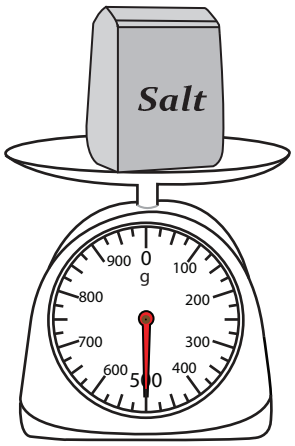

8)

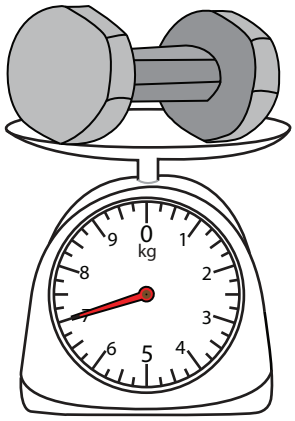

9)

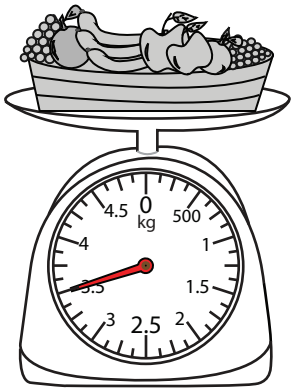

500 g

7 kg

3.5 kg