Name : _____ Score : _____

ES2

Measuring Weight - Metric Units

Measure the weight of each object.

1)

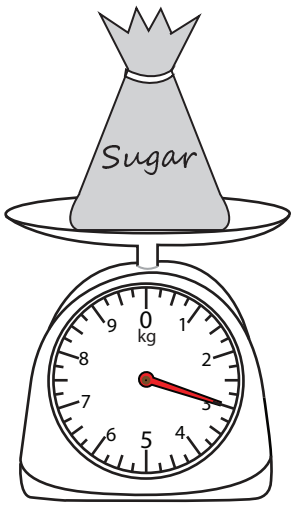

_____ kg

2)

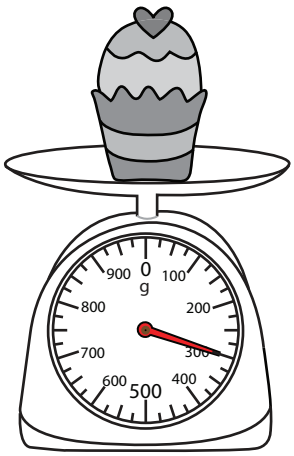

_____ g

3)

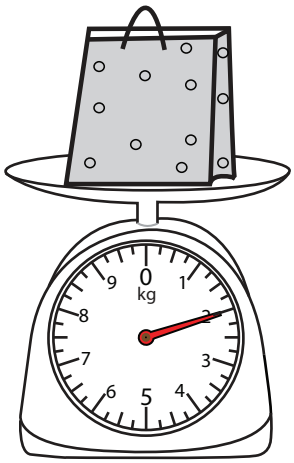

_____ kg

4)

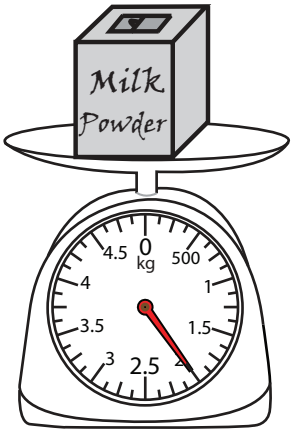

_____ kg

5)

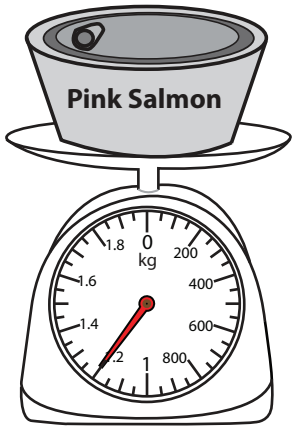

_____ kg

6)

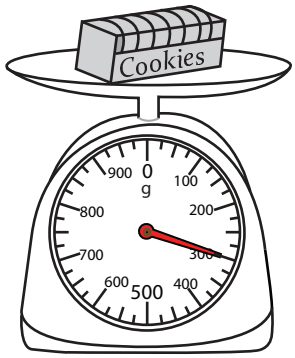

_____ g

7)

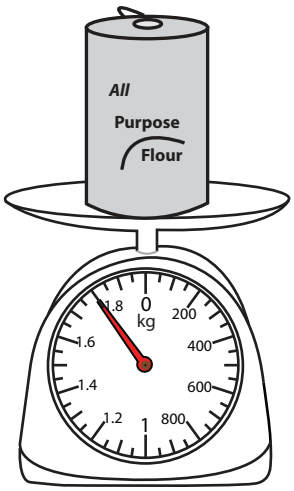

_____ kg

8)

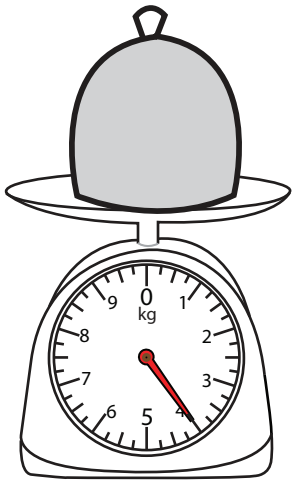

_____ kg

9)

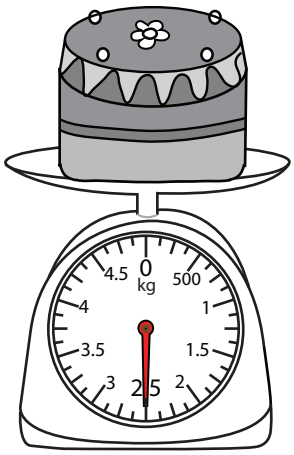

_____ kg

Name : _____ **Answer key** Score : _____

ES2

Measuring Weight - Metric Units

Measure the weight of each object.

1)

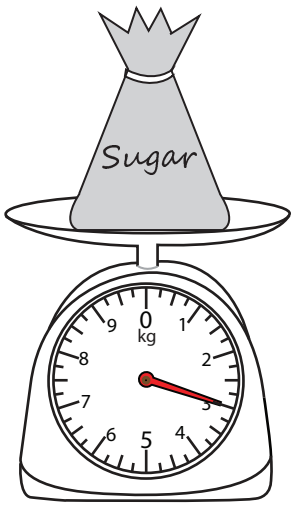

3 kg

2)

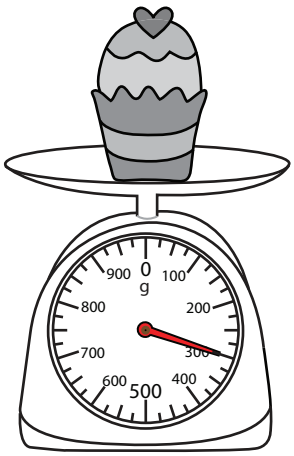

300 g

3)

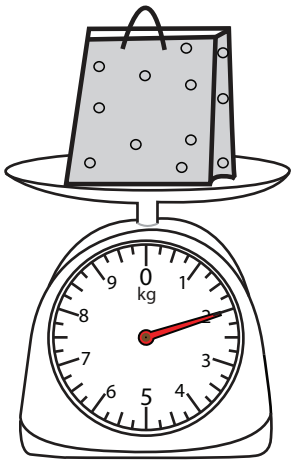

2 kg

4)

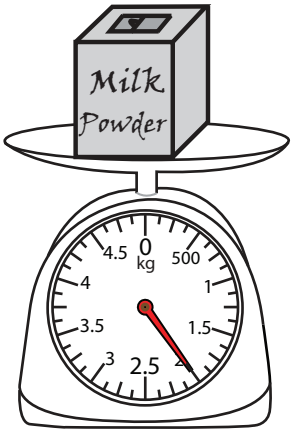

2 kg

5)

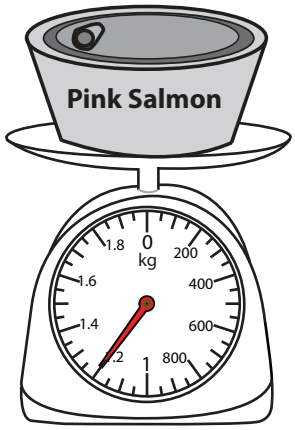

1.2 kg

6)

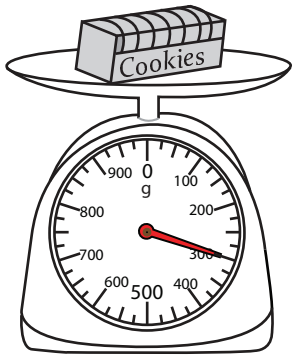

300 g

7)

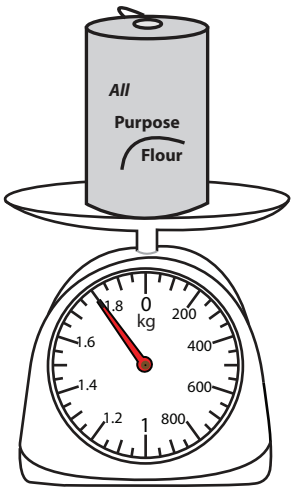

1.8 kg

8)

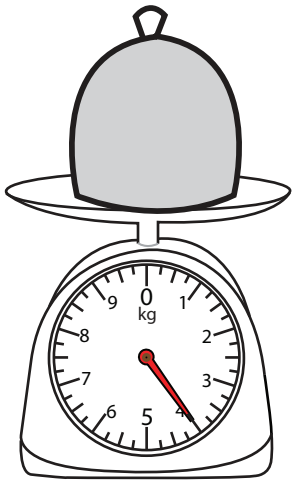

4 kg

9)

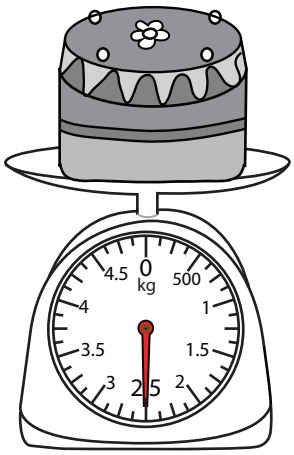

2.5 kg