


Measuring Weight - Metric Units

DS3

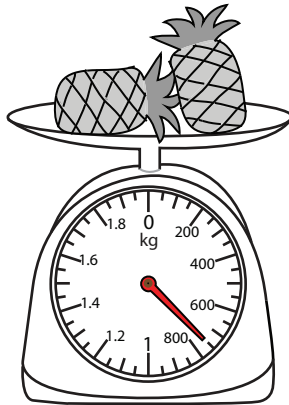
Measure the weight of each object.

1)




_____ g

2)



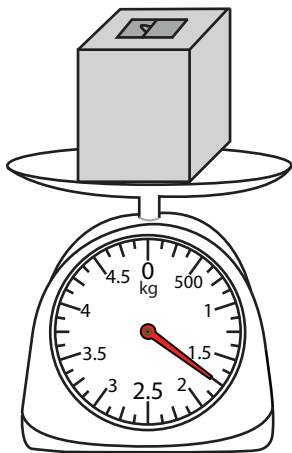
_____ kg

3)




_____ kg

4)




_____ kg

5)



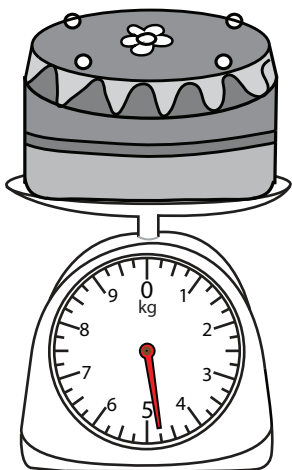
_____ kg

6)



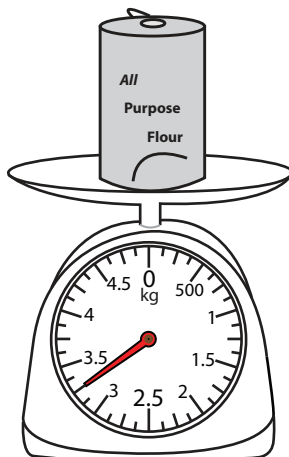
_____ g

7)




_____ kg

8)



_____ kg

9)




_____ g

Measuring Weight - Metric Units

DS3

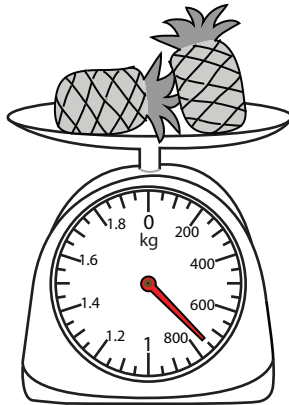
Measure the weight of each object.

1)




225 g

2)



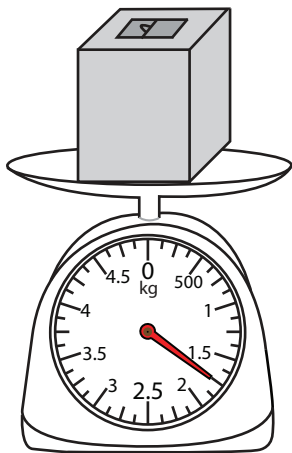
750 g

3)




4.125 kg

4)




1.75 kg

5)



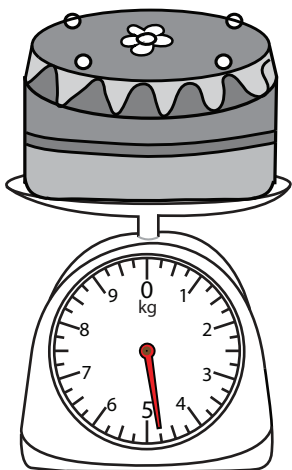
9.75 kg

6)



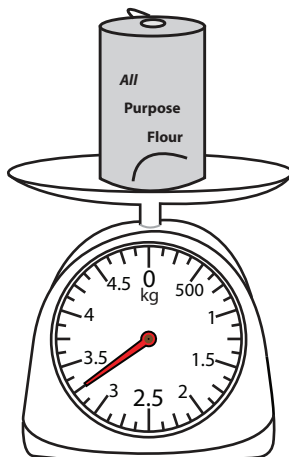
275 g

7)




4.75 kg

8)



3.25 kg

9)



450 g