Name : _____ Score : _____

MS2

Measuring Weight - Metric Units

Measure the weight of each object.

1)

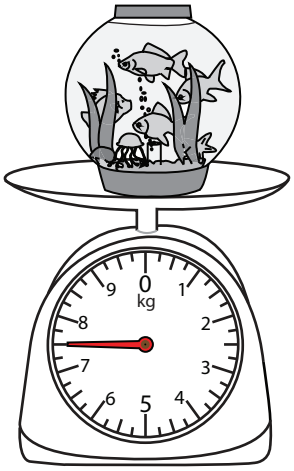

_____ kg

2)

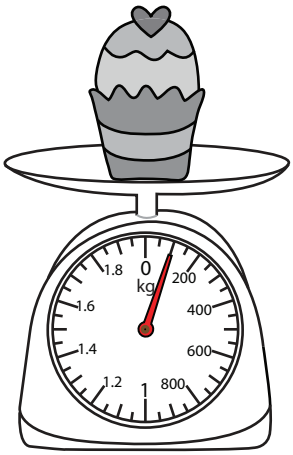

_____ g

3)

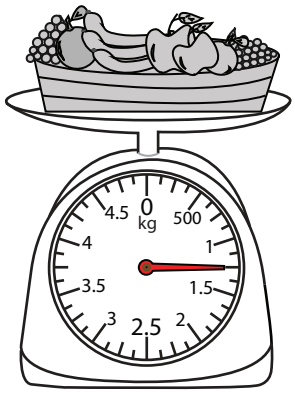

_____ kg

4)

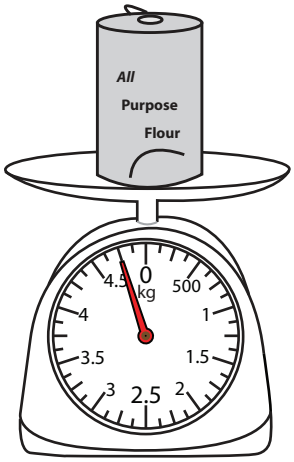

_____ kg

5)

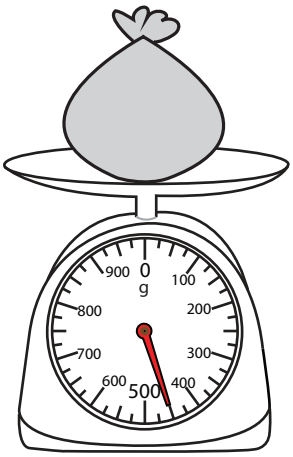

_____ g

6)

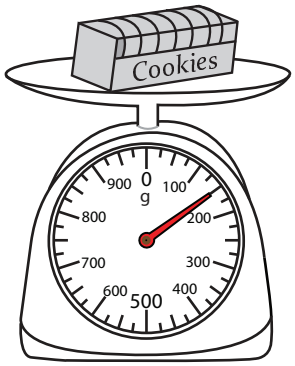

_____ g

7)

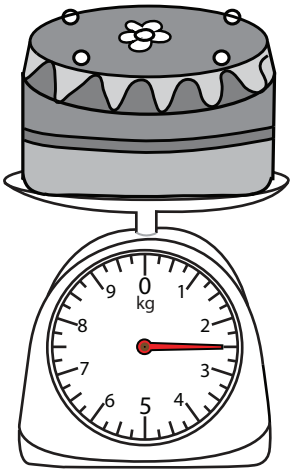

_____ kg

8)

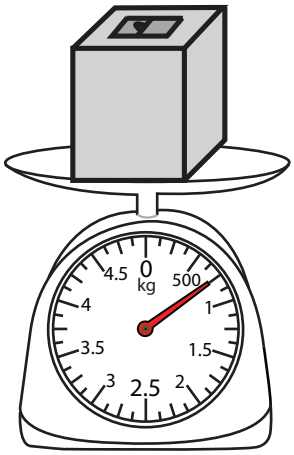

_____ g

9)

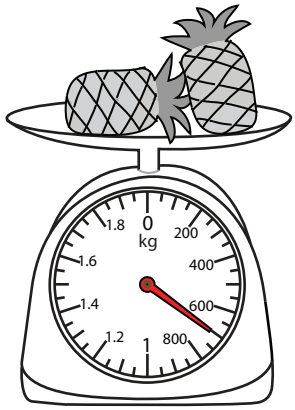

_____ g

Name : _____ **Answer key** Score : _____

MS2

Measuring Weight - Metric Units

Measure the weight of each object.

1)

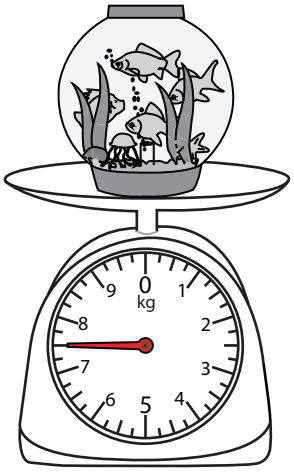

7.5 kg

2)

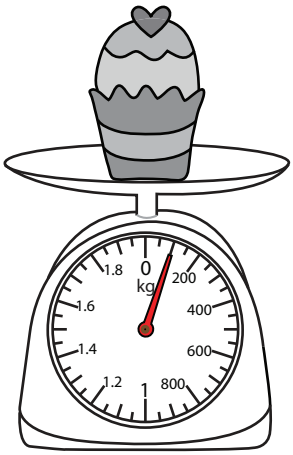

100 g

3)

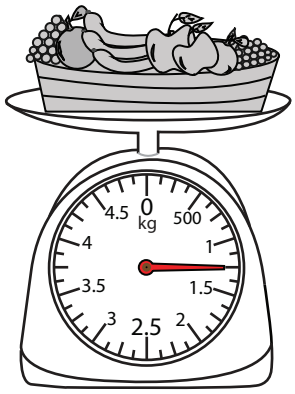

1.25 kg

4)

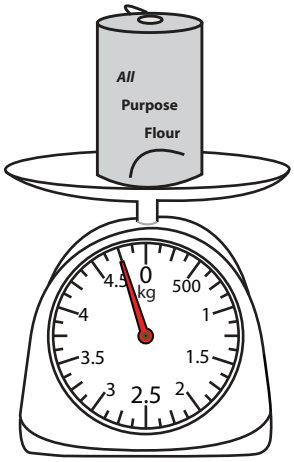

4.75 kg

5)

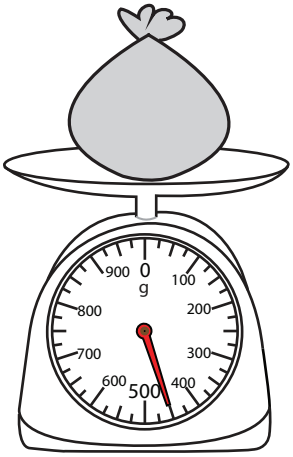

450 g

6)

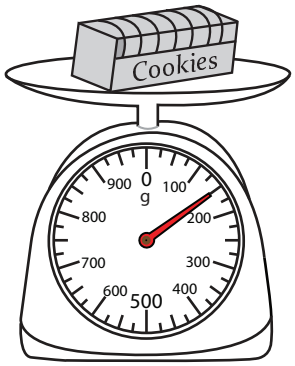

150 g

7)

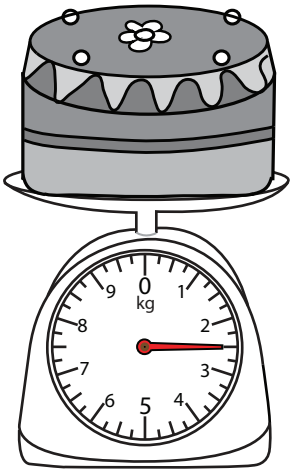

2.5 kg

8)

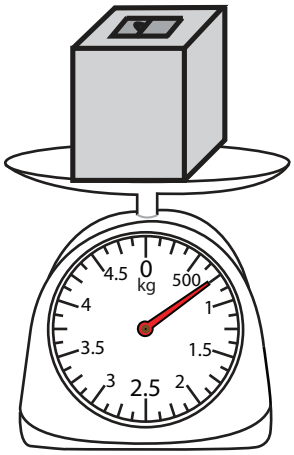

750 g

9)

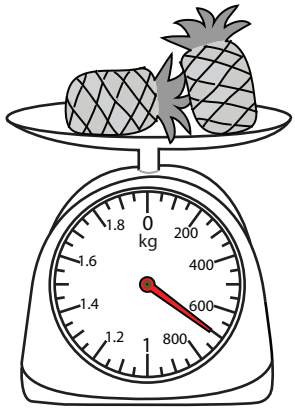

700 g