Name : _____ Score : _____

Sheet 2

Counting up to 20

Write the number formed by each abacus.

1)

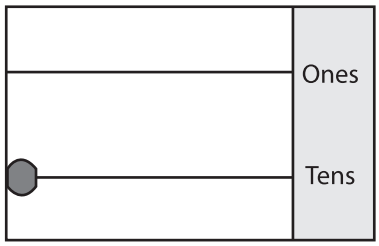

_____

2)

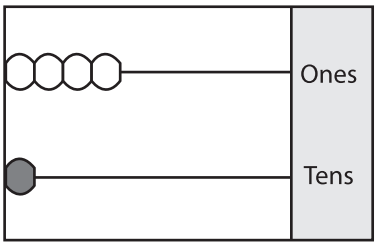

_____

3)

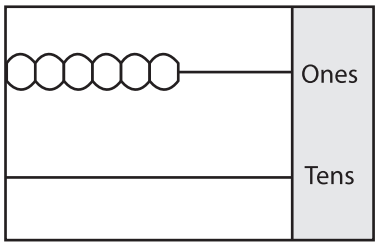

_____

4)

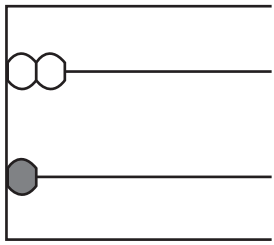

_____

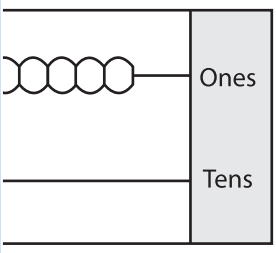

_____

7)

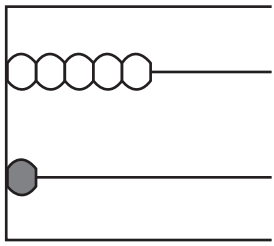

_____

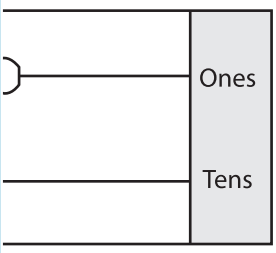

_____

10)

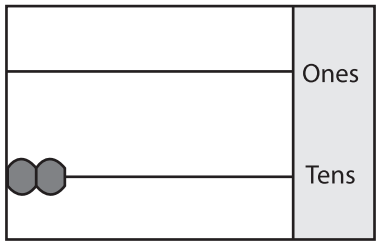

_____

11)

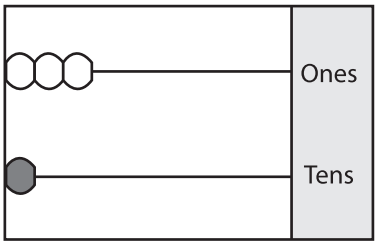

_____

12)

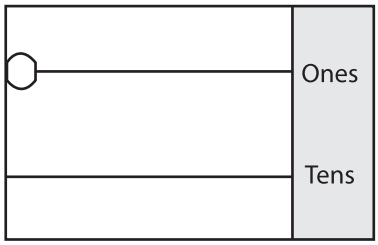

_____

PREVIEW

Gain complete access to the largest collection of worksheets in all subjects!

Members, please log in to download this worksheet.

Not a member? Please sign up to gain complete access.

www.mathworksheets4kids.com