Name : _____

Adding One

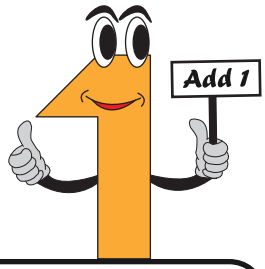

Count the pictures, and complete the addition sentences.

1)

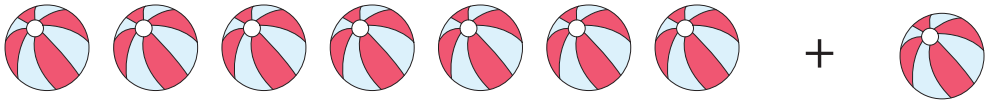

7 + 1 = _____

2)

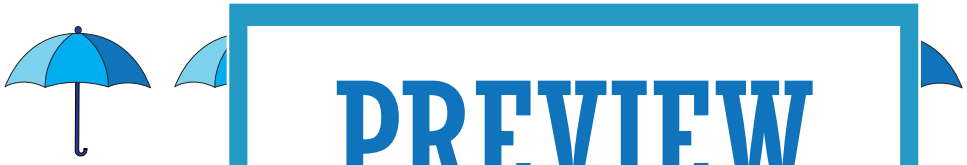

3)

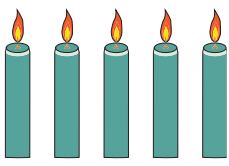

4)

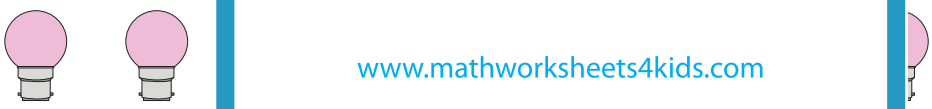

6 + 1 = _____

5)

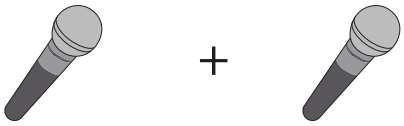

1 + 1 = _____

PREVIEW

Gain complete access to the largest collection of worksheets in all subjects!

Members, please log in to download this worksheet.

Not a member? Please sign up to gain complete access.

www.mathworksheets4kids.com