Name : _____ Score : _____

Addition - 3 Addends

Sheet 3

Add the numbers on the petals.

1)

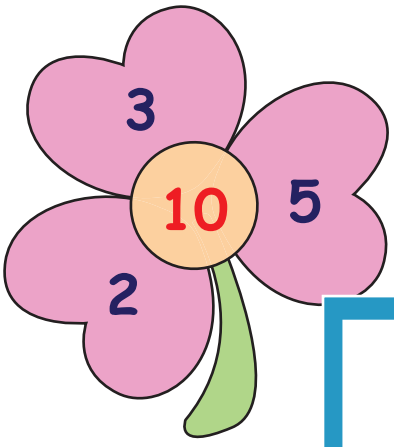

2)

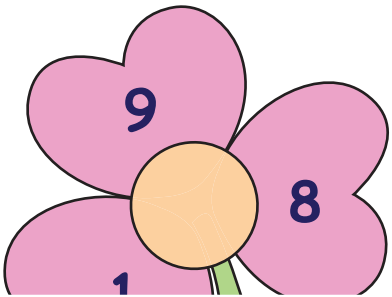

3)

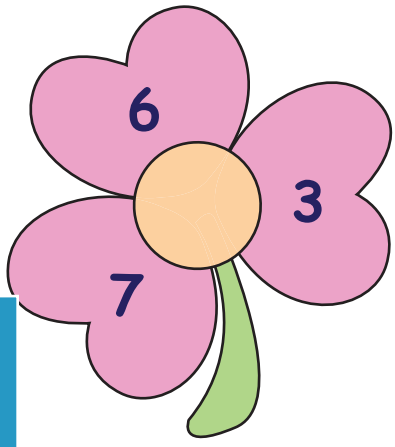

4)

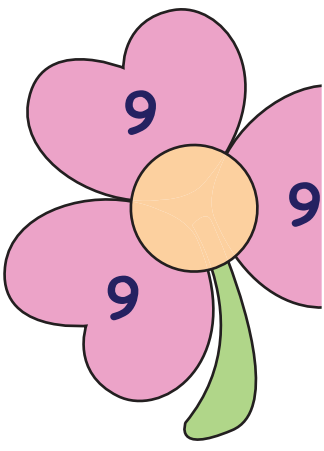

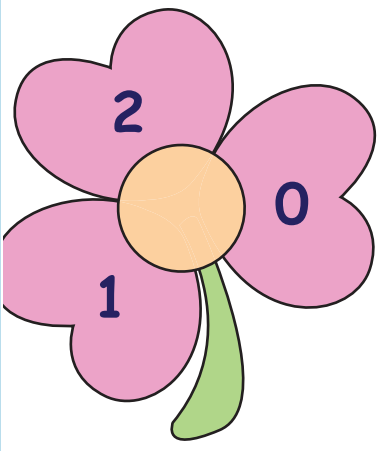

PREVIEW

Gain complete access to the largest collection of worksheets in all subjects!

Members, please log in to download this worksheet.

Not a member? Please sign up to gain complete access.

www.mathworksheets4kids.com

7)

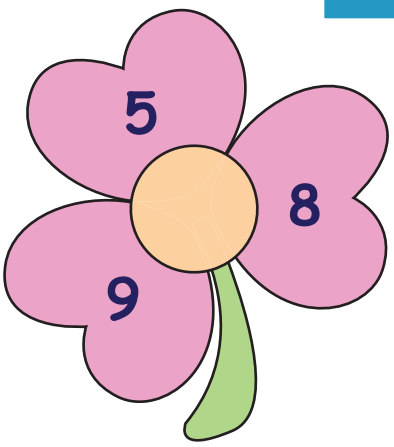

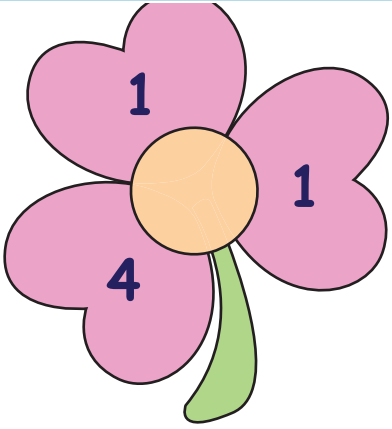

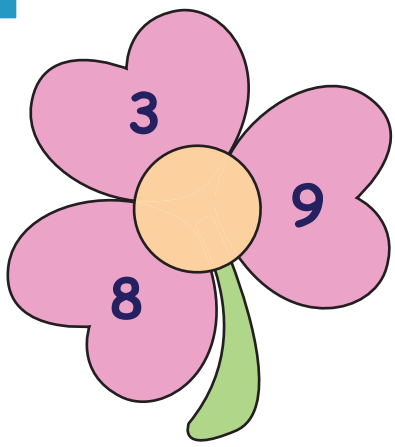

Name : _____ Score : _____

Answer Key

Addition - 3 Addends

Sheet 3

Add the numbers on the petals.

1)

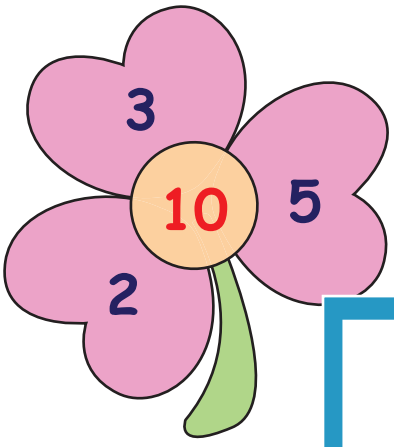

2)

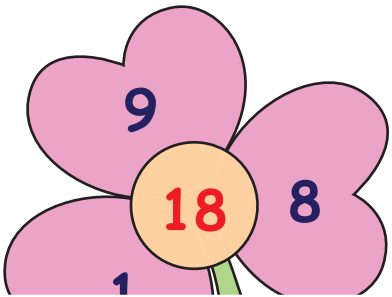

3)

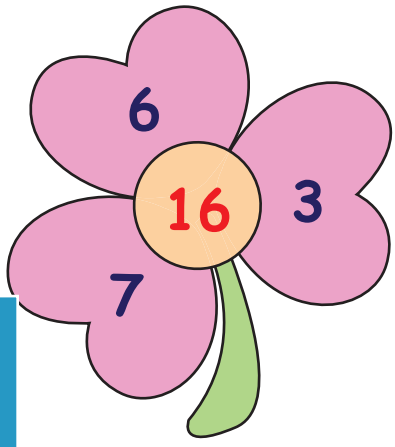

4)

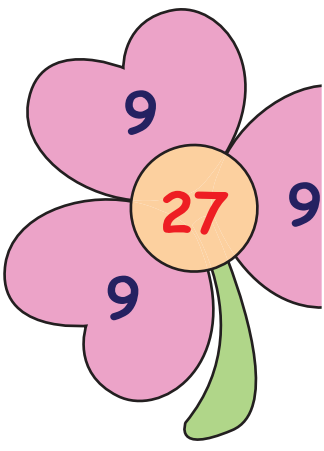

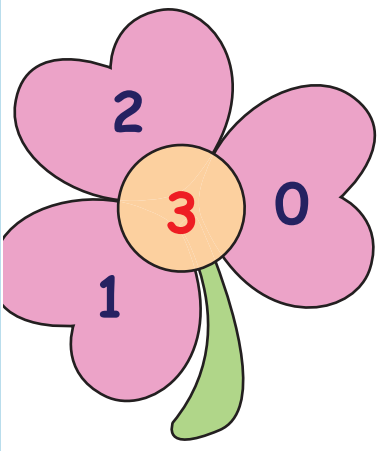

PREVIEW

Gain complete access to the largest collection of worksheets in all subjects!

Members, please log in to download this worksheet.

Not a member? Please sign up to gain complete access.

www.mathworksheets4kids.com

7)

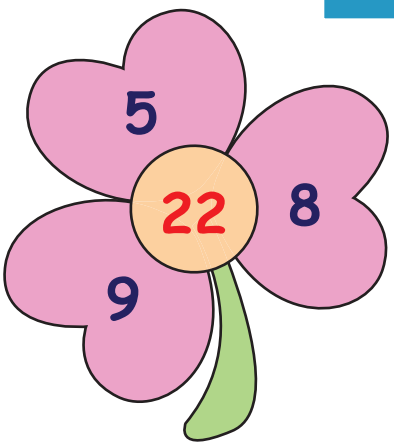

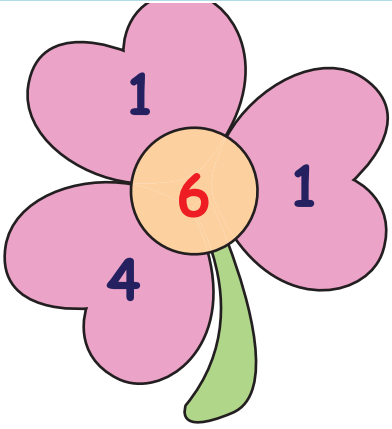

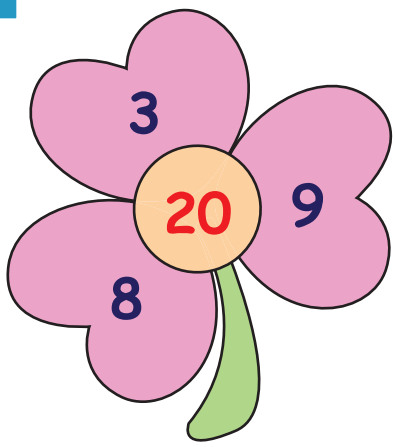