Name : _____ Score : _____

# Base Ten Blocks

Sheet 2

1) 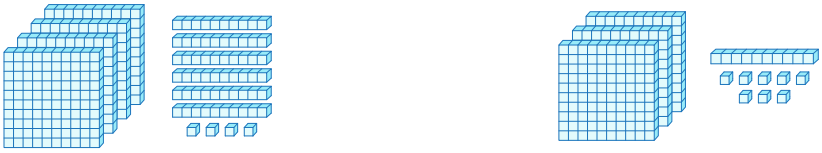

_____ + _____ = _____

2) 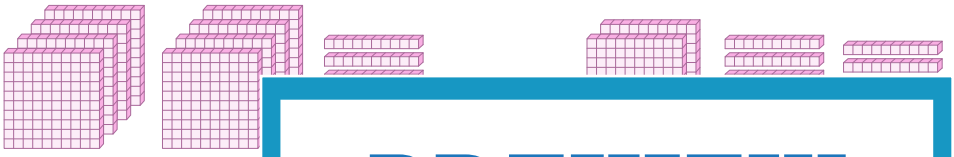

_____ = _____

3) 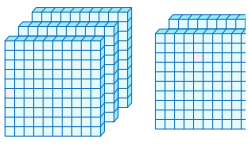

_____ = _____

4) 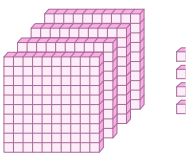

_____ = _____

5) 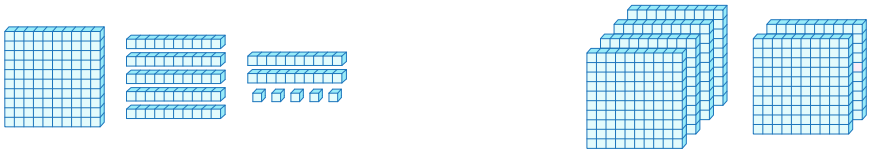

_____ + _____ = _____

PREVIEW

Gain complete access to the largest collection of worksheets in all subjects!

Members, please log in to download this worksheet.

Not a member? Please sign up to gain complete access.

www.mathworksheets4kids.com

Name : _____ **Answer Key** Score : _____

# Base Ten Blocks

Sheet 2

1)

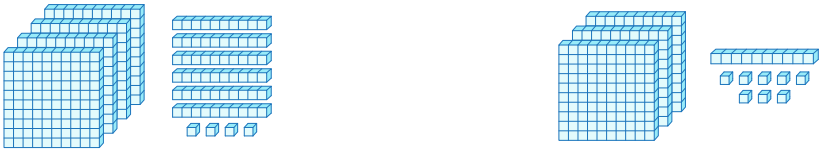

464 + 318 = 782

2)

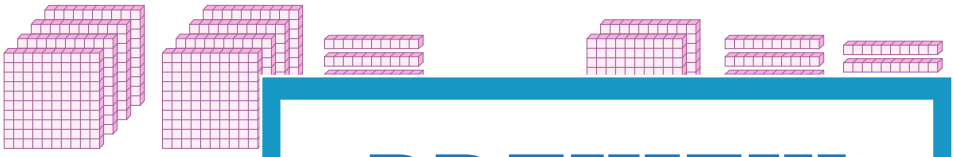

850 = 1132

3)

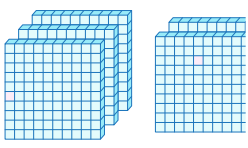

547 = 935

4)

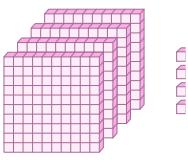

440 = 880

5)

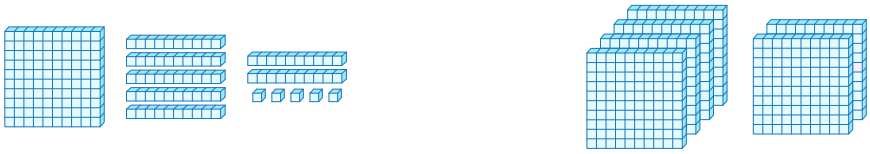

175 + 600 = 775

PREVIEW

Gain complete access to the largest collection of worksheets in all subjects!

Members, please log in to download this worksheet.

Not a member? Please sign up to gain complete access.

www.mathworksheets4kids.com