Name : _____

Measuring & Classifying Angles

Sheet 4

Measure and classify each angle using a protractor.

Example:

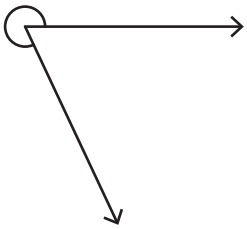

Angle: **295°**

Type: **Reflex**

1)

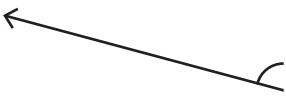

Angle: _____

Type: _____

2)

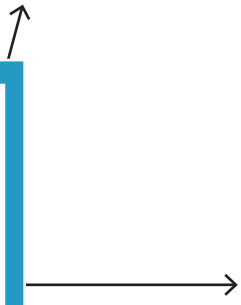

_____

_____

3)

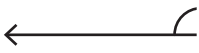

Angle: _____

Type: _____

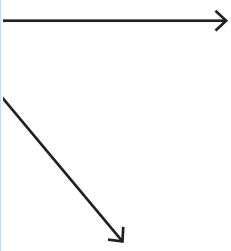

_____

_____

PREVIEW

Gain complete access to the largest collection of worksheets in all subjects!

Members, please log in to download this worksheet.

Not a member? Please sign up to gain complete access.

www.mathworksheets4kids.com

5)

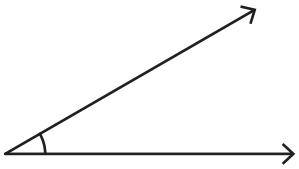

Angle: _____

Type: _____

6)

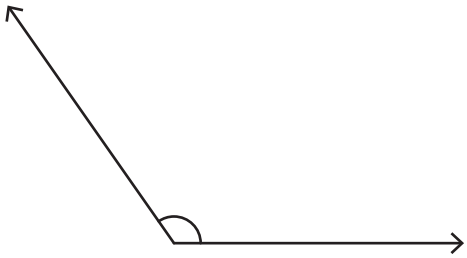

Angle: _____

Type: _____

Answer key

Name : _____

Measuring & Classifying Angles

Sheet 4

Measure and classify each angle using a protractor.

Example:

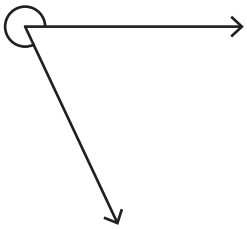

Angle: 295°

Type: Reflex

1)

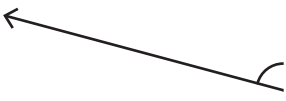

Angle: _____

Type: _____

2)

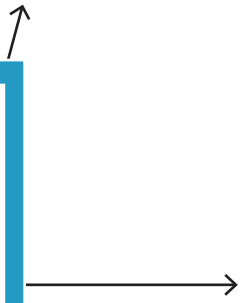

Angle: 75°

Type: Acute

3)

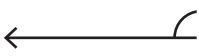

Angle: _____

Type: _____

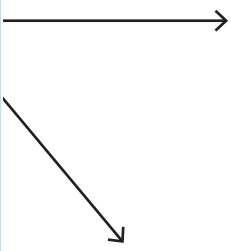

Angle: 310°

Type: Reflex

5)

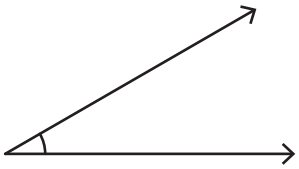

Angle: 30°

Type: Acute

6)

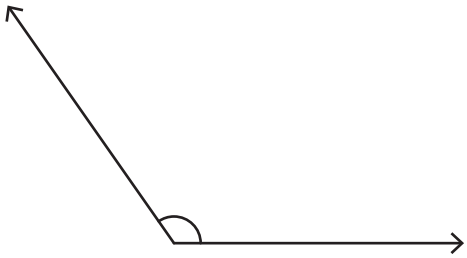

Angle: 125°

Type: Obtuse

PREVIEW

Gain complete access to the largest collection of worksheets in all subjects!

Members, please log in to download this worksheet.

Not a member? Please sign up to gain complete access.

www.mathworksheets4kids.com