Name : _____

Sheet 3

Bar Graph - Summer Camp

1475 children took part in Hill Valley Summer Camp. At the end of the camp, the organizer conducted a survey among the participants on their favorite camp activity and recorded the data. Draw a bar graph to represent the data. Answer the questions.

Painting	Fishing	Swimming	White Water Rafting	Photography
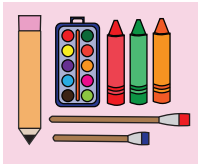	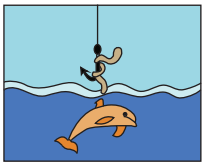	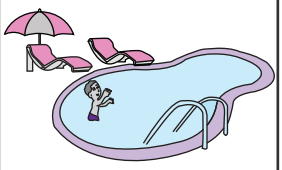	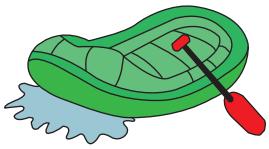	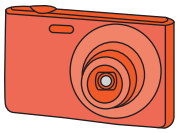
400	175	150	350	125

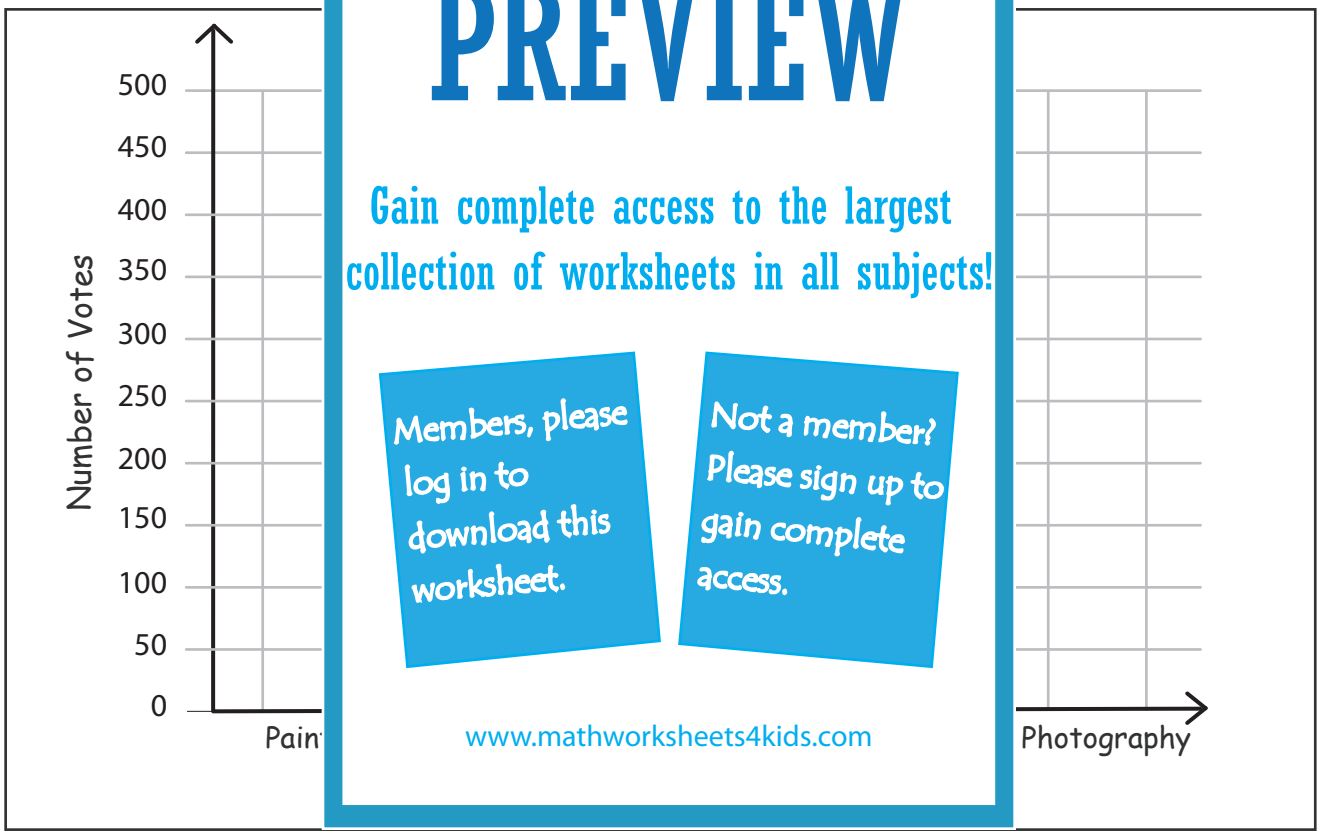

PREVIEW

Gain complete access to the largest collection of worksheets in all subjects!

Members, please log in to download this worksheet.

Not a member? Please sign up to gain complete access.

www.mathworksheets4kids.com

1) Which activity was the second most popular? _____

2) Which activity had received twice as many votes as fishing? _____

3) How many participants had chosen either swimming or photography? _____

4) If painting received 25 more votes, would it surpass swimming? _____

Name : _____

Answer Key

Sheet 3

Bar Graph - Summer Camp

1475 children took part in Hill Valley Summer Camp. At the end of the camp, the organizer conducted a survey among the participants on their favorite camp activity and recorded the data. Draw a bar graph to represent the data. Answer the questions.

Painting	Fishing	Swimming	White Water Rafting	Photography
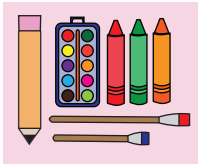	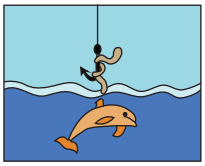	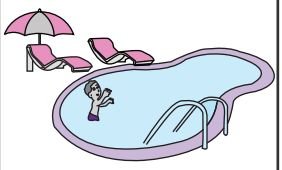	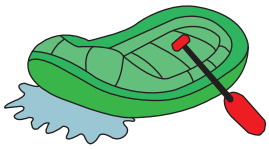	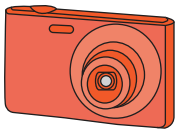
400	175	150	350	125

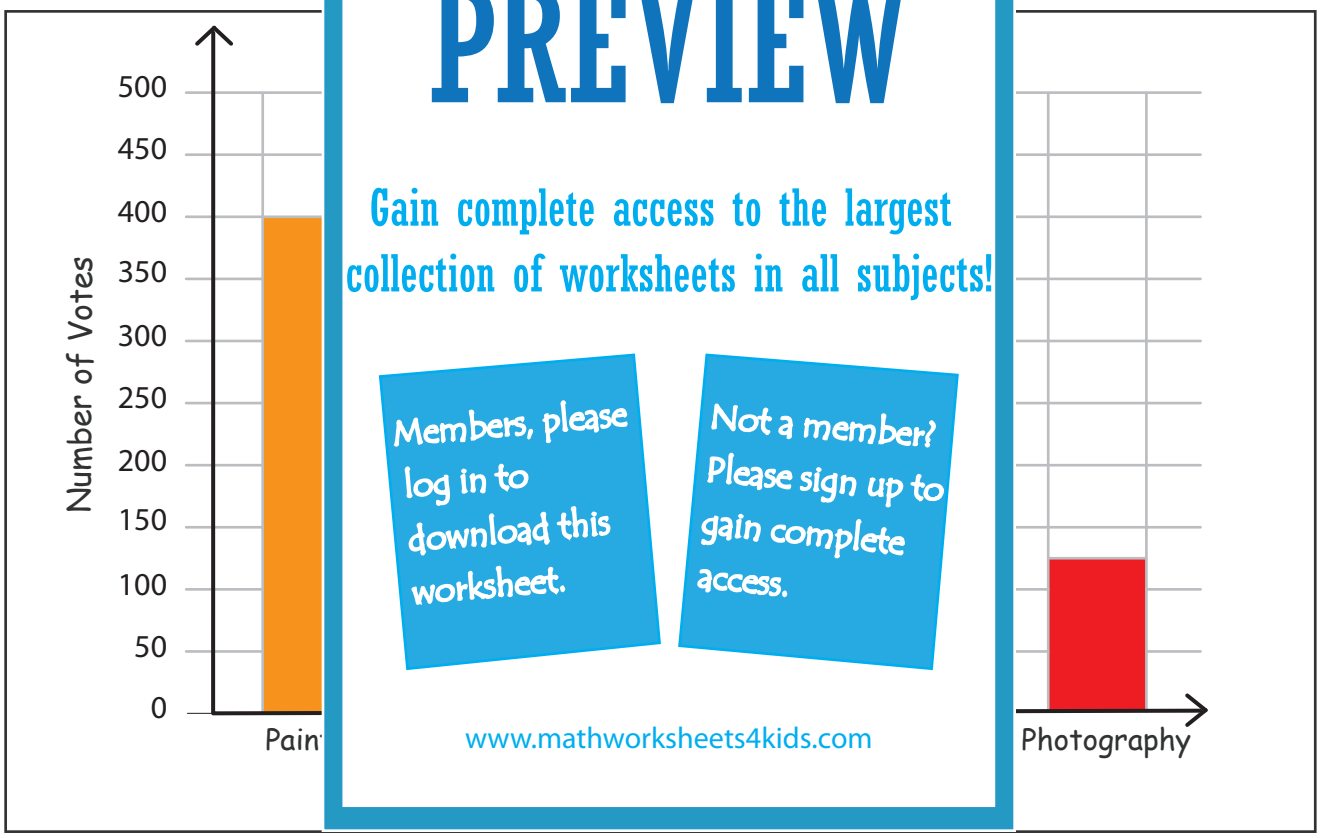

PREVIEW

Gain complete access to the largest collection of worksheets in all subjects!

Members, please log in to download this worksheet.

Not a member? Please sign up to gain complete access.

www.mathworksheets4kids.com

1) Which activity was the second most popular? **Painting**

2) Which activity had received twice as many votes as fishing? **White Water Rafting**

3) How many participants had chosen either swimming or photography? **575**

4) If painting received 25 more votes, would it surpass swimming? **No**