Name : _____

Reading Bar Graphs

Sheet 2

Read the bar graphs, count the squares, and write how many of each item are there.

1)

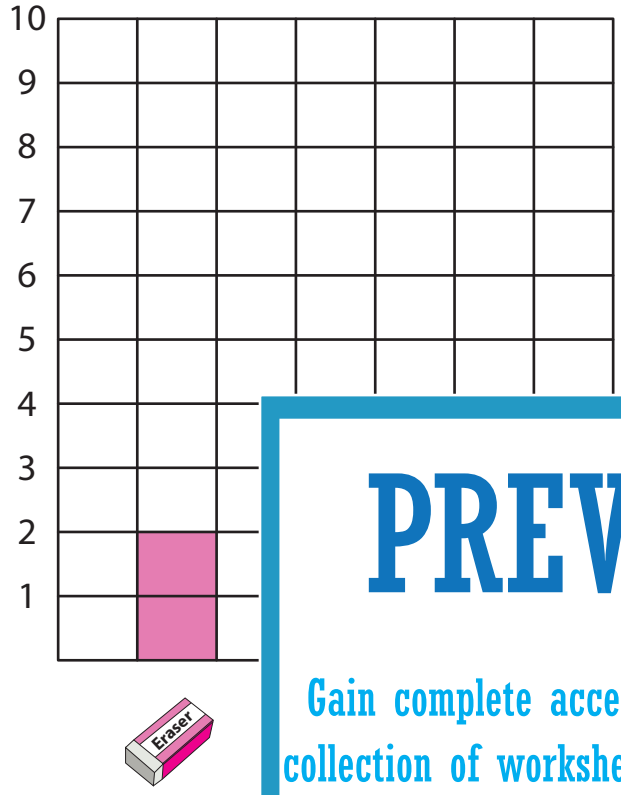

Stationery Items	How Many?
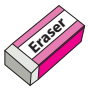	

PREVIEW

Gain complete access to the largest collection of worksheets in all subjects!

Members, please log in to download this worksheet.

Not a member? Please sign up to gain complete access.

www.mathworksheets4kids.com

2)

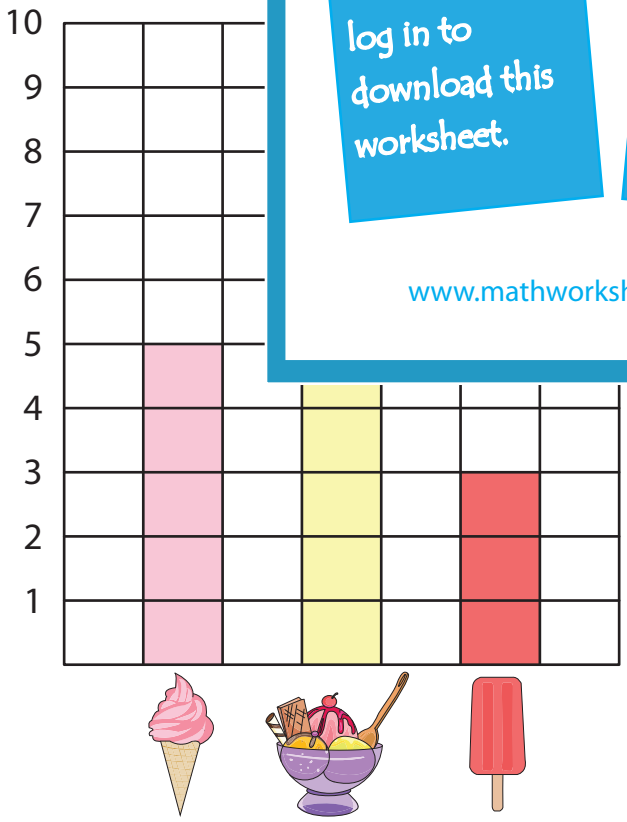

ams	How Many?
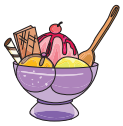	
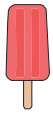	

Name : _____

Answer Key

Reading Bar Graphs

Sheet 2

Read the bar graphs, count the squares, and write how many of each item are there.

1)

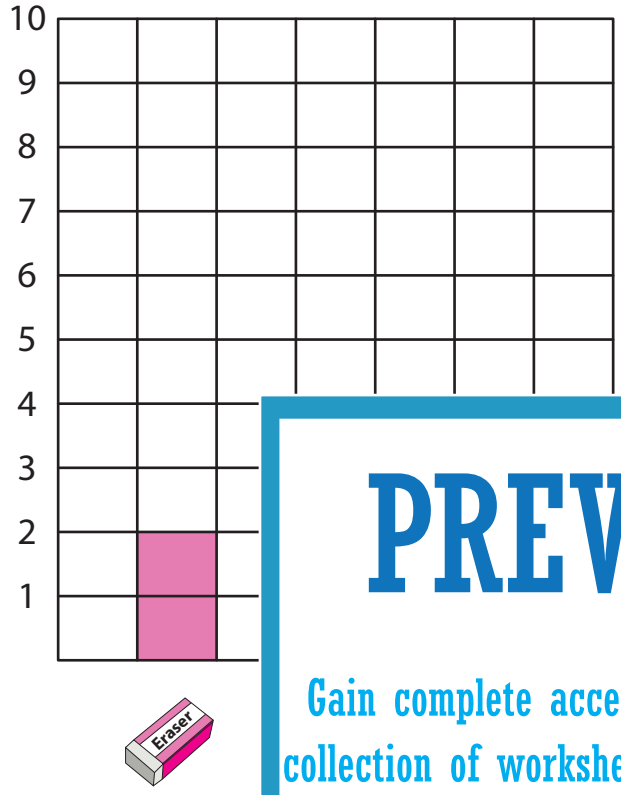

Stationery Items	How Many?
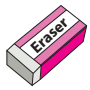	2
	4
	3

PREVIEW

Gain complete access to the largest collection of worksheets in all subjects!

Members, please log in to download this worksheet.

Not a member? Please sign up to gain complete access.

www.mathworksheets4kids.com

2)

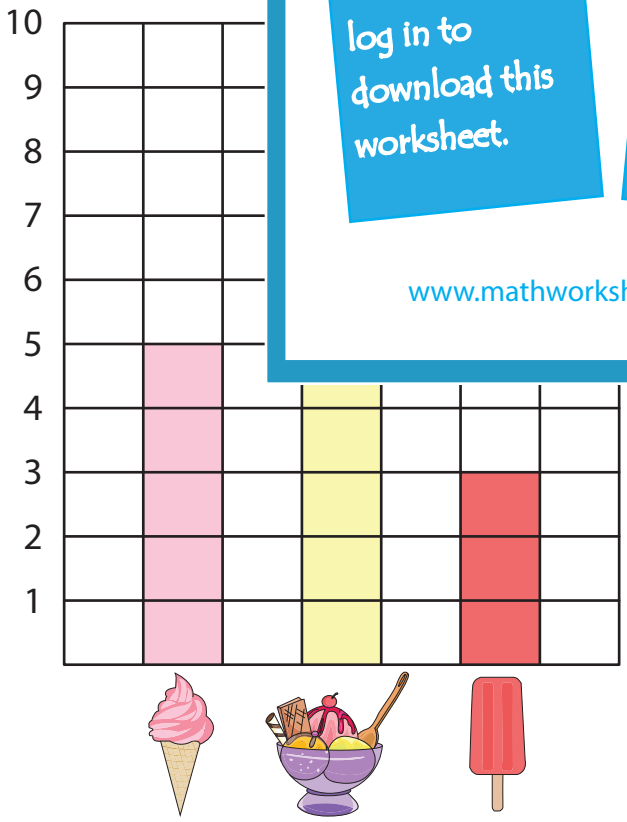

ams	How Many?
	5
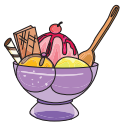	9
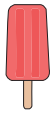	3