Name : _____ Score : _____

L2S5

Place Value Blocks - 2 Digits

Write the number formed by base ten blocks.

1)

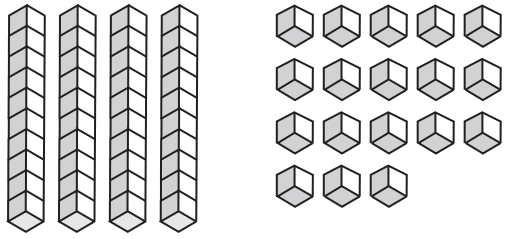

_____

2)

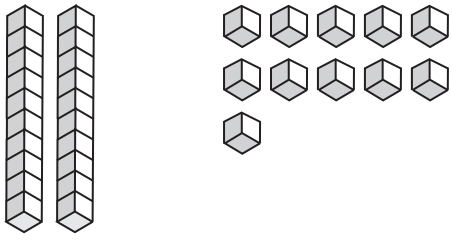

_____

3)

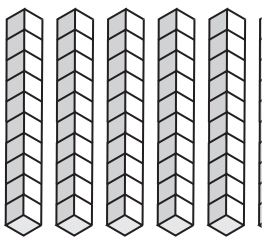

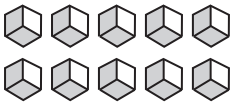

_____

5)

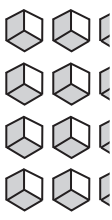

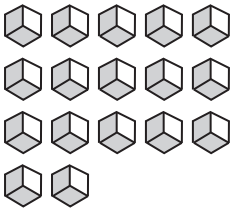

_____

7)

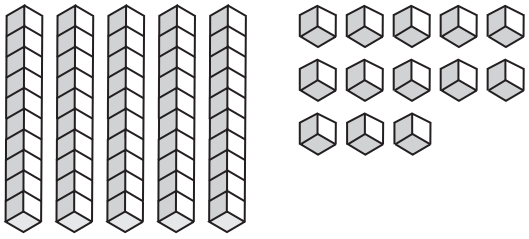

_____

8)

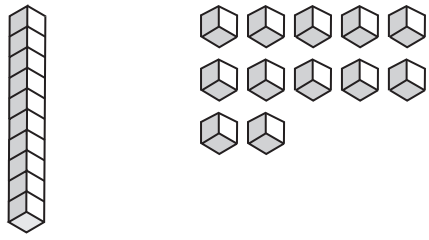

_____

PREVIEW

Gain complete access to the largest collection of worksheets in all subjects!

Members, please log in to download this worksheet.

Not a member? Please sign up to gain complete access.

www.mathworksheets4kids.com

Name : _____ Score : _____

Answer key

L2S5

Place Value Blocks - 2 Digits

Write the number formed by base ten blocks.

1)

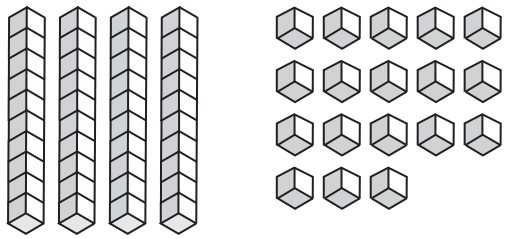

58

2)

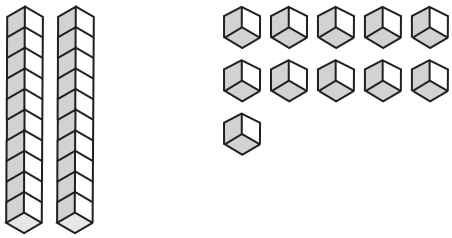

31

3)

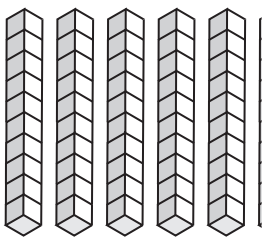

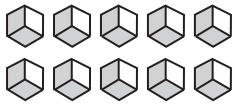

40

5)

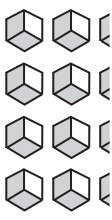

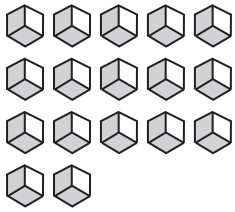

67

7)

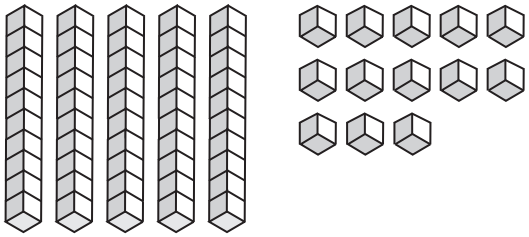

63

8)

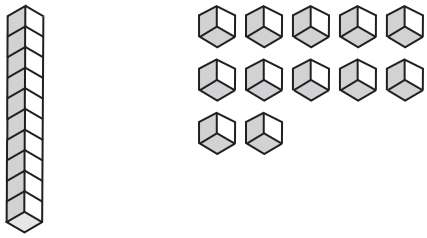

22

PREVIEW

Gain complete access to the largest collection of worksheets in all subjects!

Members, please log in to download this worksheet.

Not a member? Please sign up to gain complete access.

www.mathworksheets4kids.com