Name : _____

# Comparing 3-Digit Numbers - Base Ten Blocks

Sheet 1

Count the base-ten blocks in each set, and compare using <, >, or =.

1)

2)

3)

4)

5)

PREVIEW

Gain complete access to the largest collection of worksheets in all subjects!

Members, please log in to download this worksheet.

Not a member? Please sign up to gain complete access.

www.mathworksheets4kids.com

Answer key

Name : _____

# Comparing 3-Digit Numbers - Base Ten Blocks

Sheet 1

Count the base-ten blocks in each set, and compare using <, >, or =.

1) 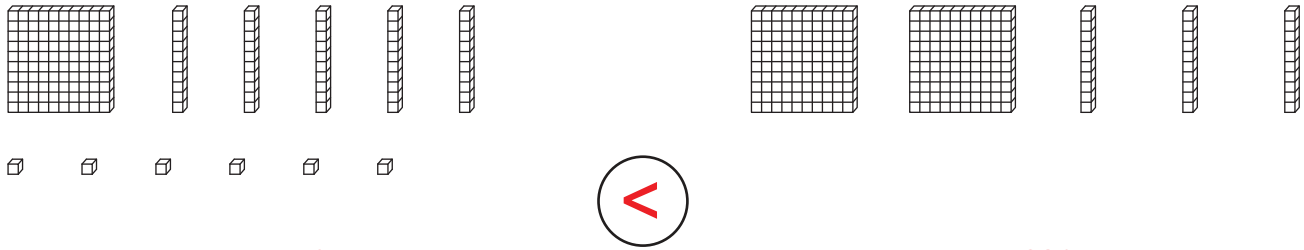

156 < 230

2) 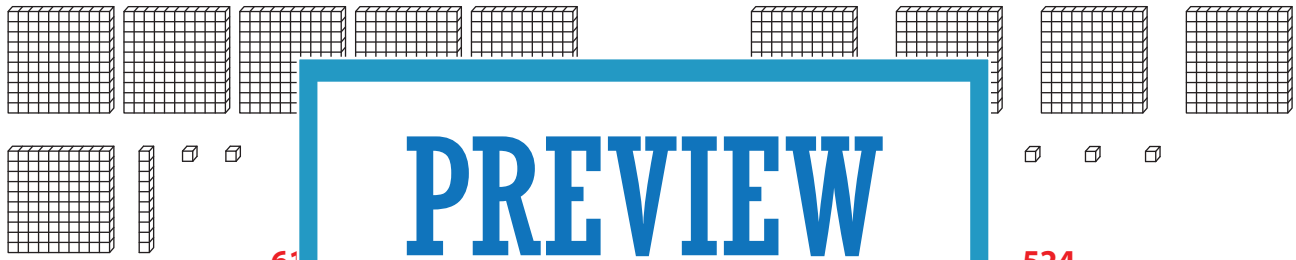

61 524

3) 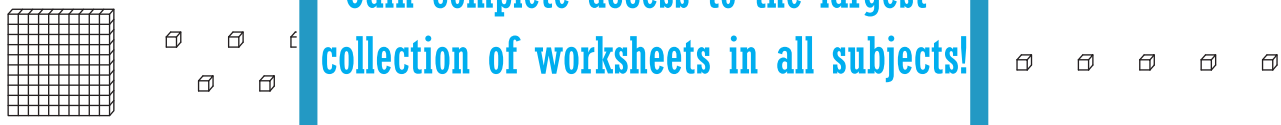

10 107

4) 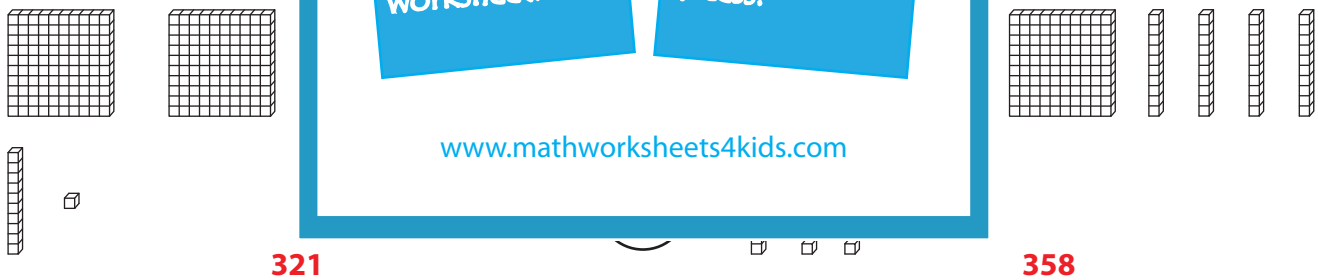

321 358

5) 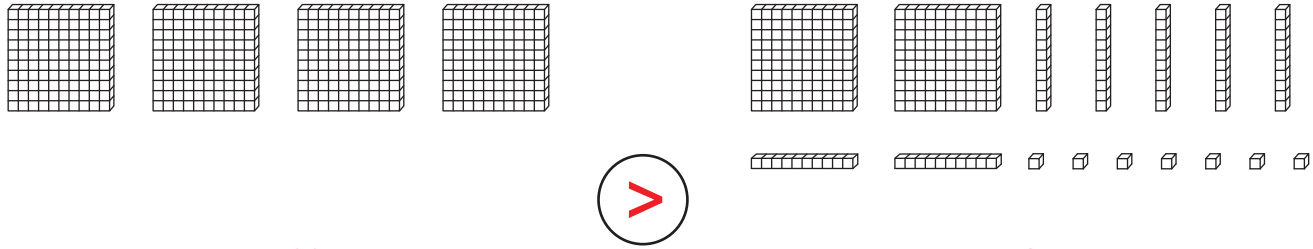

400 > 277

PREVIEW

Gain complete access to the largest collection of worksheets in all subjects!

Members, please log in to download this worksheet.

Not a member? Please sign up to gain complete access.

www.mathworksheets4kids.com