Name : _____ Score : _____

Comparing Capacity

Metric Units: S1

Compare the capacity and fill in the box with appropriate symbol <, > or = in each problem.

1)

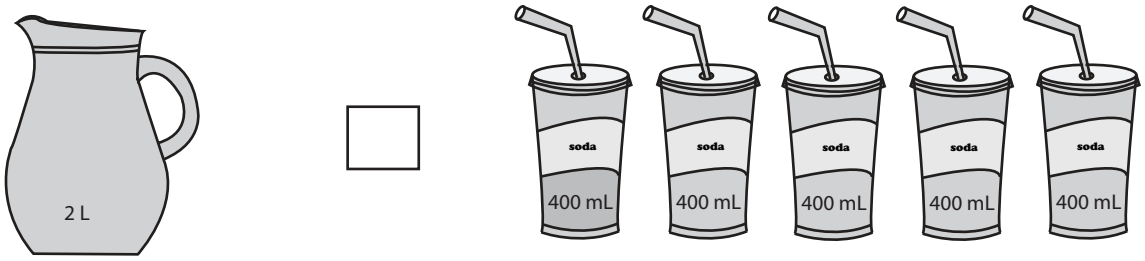

2)

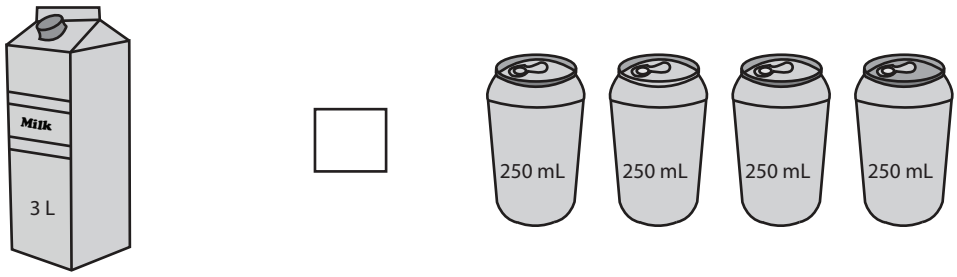

3)

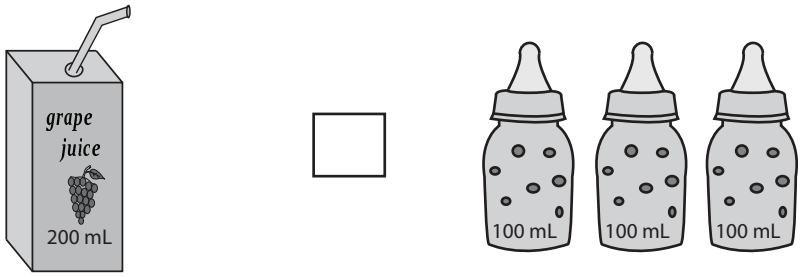

4)

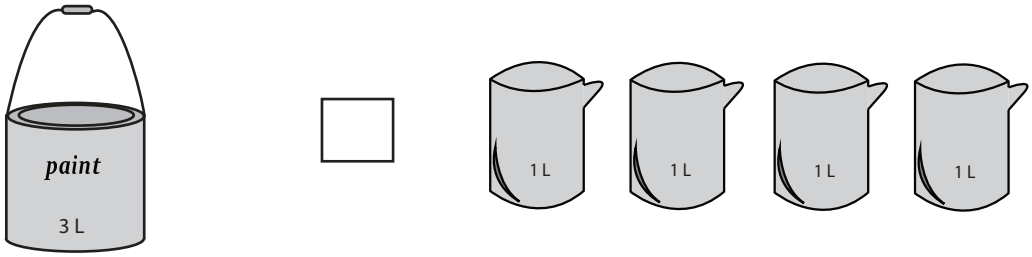

5)

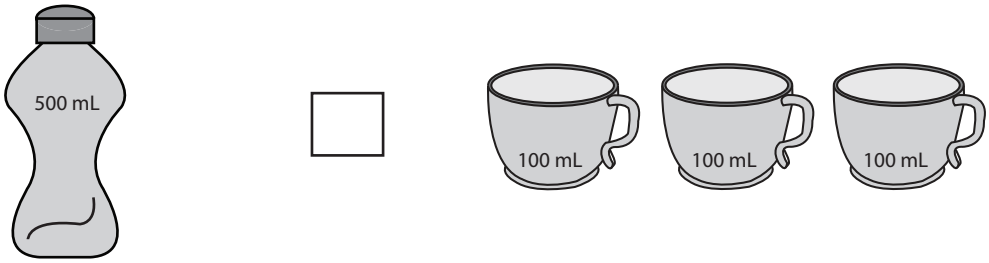

Name : _____ Score : _____

Answer key

Comparing Capacity

Metric Units: S1

Compare the capacity and fill in the box with appropriate symbol <, > or = in each problem.

1)

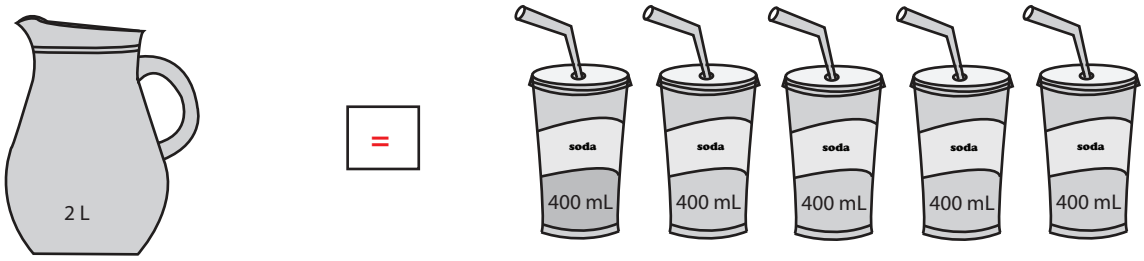

2)

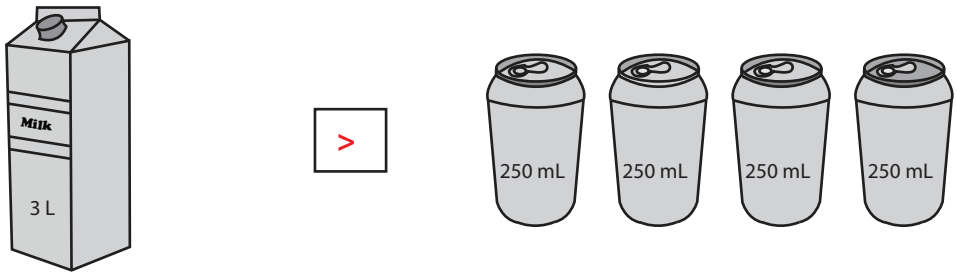

3)

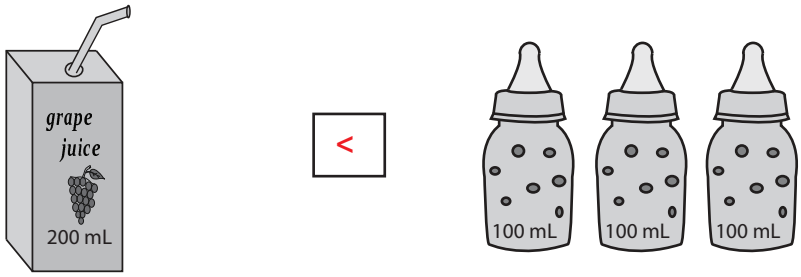

4)

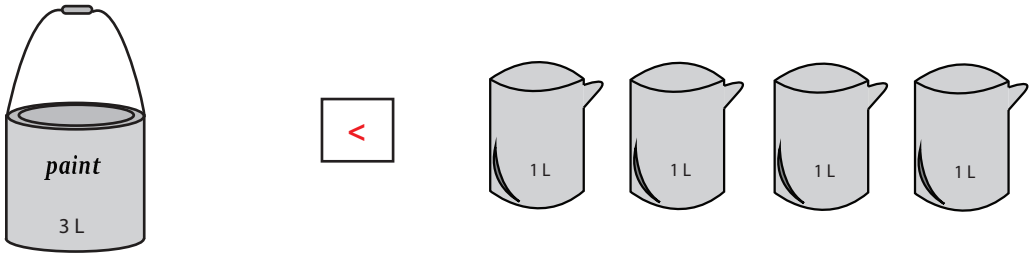

5)

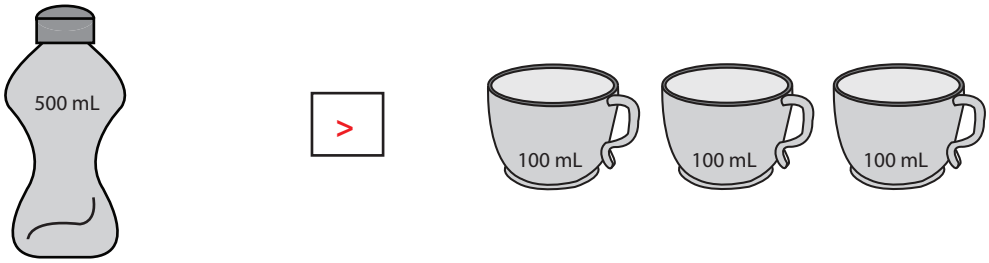