Name : _____ Score : _____

500mL: S1

Reading Graduated Cylinder

Write the reading shown by each graduated cylinder.

1) 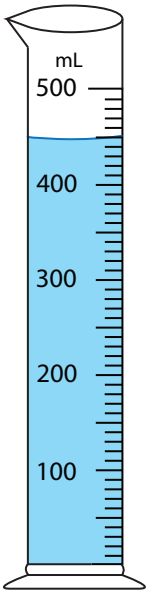

_____mL

2) 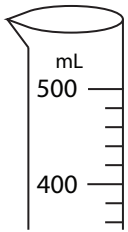

3) 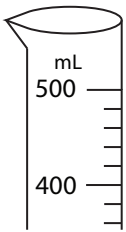

4) 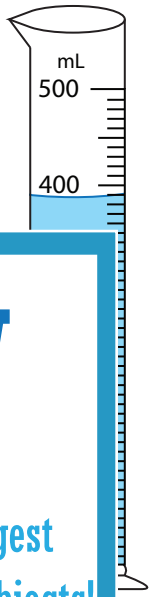

_____mL

5) 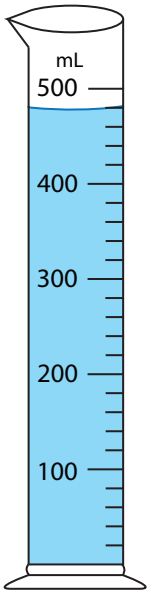

_____mL

6) 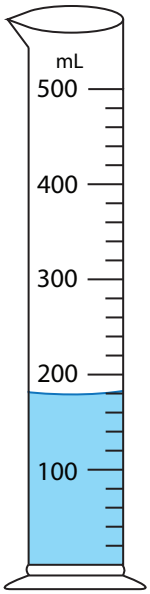

_____mL

7) 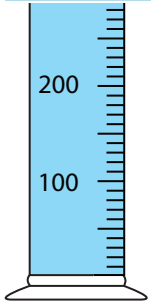

_____mL

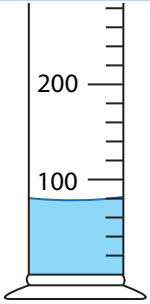

_____mL

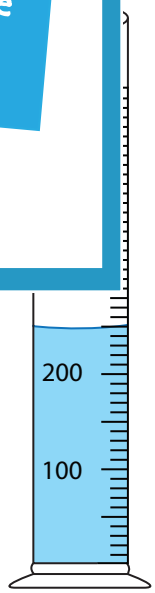

_____mL

10) 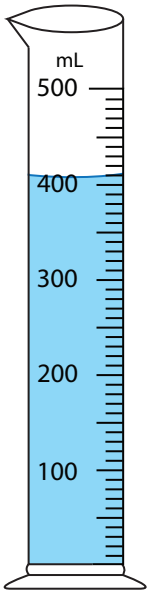

_____mL

PREVIEW

Gain complete access to the largest collection of worksheets in all subjects!

Members, please log in to download this worksheet.

Not a member? Please sign up to gain complete access.

www.mathworksheets4kids.com

Name : _____ Score : _____

Answer key

Reading Graduated Cylinder

500mL: S1

Write the reading shown by each graduated cylinder.

1) 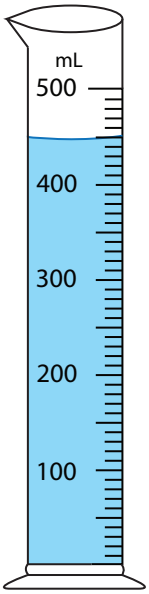

450 mL

2) 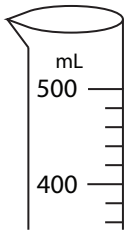

3) 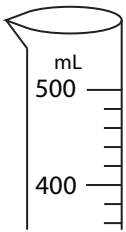

4) 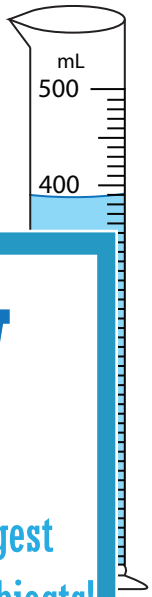

mL

5) 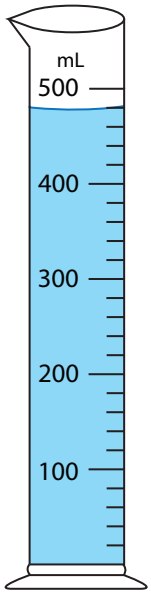

480 mL

PREVIEW

Gain complete access to the largest collection of worksheets in all subjects!

Members, please log in to download this worksheet.

Not a member? Please sign up to gain complete access.

www.mathworksheets4kids.com

6) 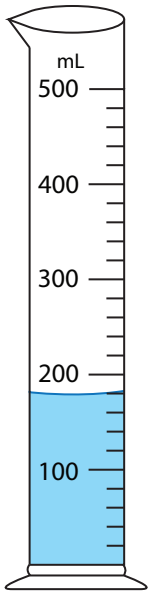

180 mL

7) 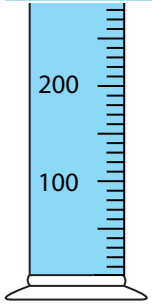

310 mL

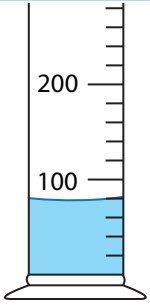

80 mL

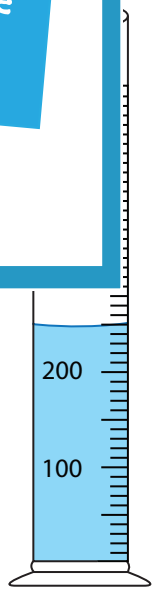

250 mL

10) 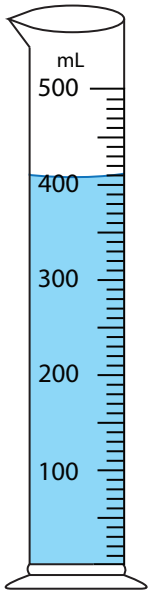

410 mL