Name : _____

Sheet 2

Comparing Heights

Compare the heights of the people by using "taller" or "shorter" as relevant.

Linda	Frank	Scott	Angel	Susan
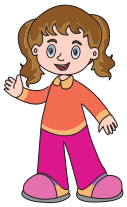	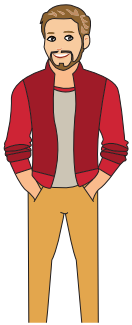	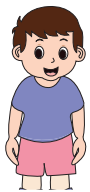	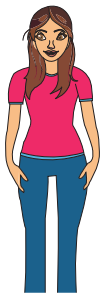	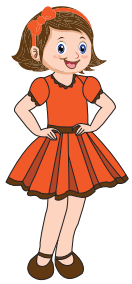
34 inches	69		es	52 inches

1) 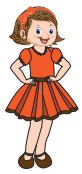 is _ n 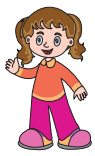 .

2) 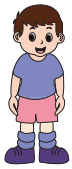 is _ n 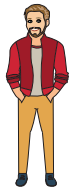 .

3) 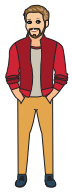 is _ n 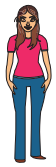 .

4) 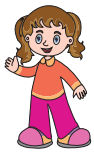 is _ n 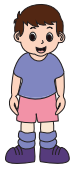 .

5) Who all are shorter than Angel?

_____

6) Who all are taller than Susan?

_____

PREVIEW

Gain complete access to the largest collection of worksheets in all subjects!

Members, please log in to download this worksheet.

Not a member? Please sign up to gain complete access.

www.mathworksheets4kids.com

Name : _____

Answer Key

Sheet 2

Comparing Heights

Compare the heights of the people by using "taller" or "shorter" as relevant.

Linda	Frank	Scott	Angel	Susan
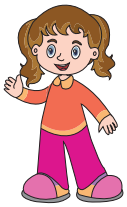	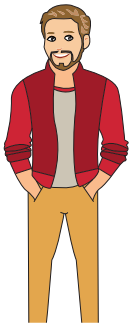	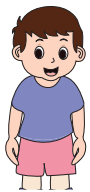	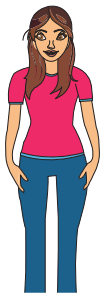	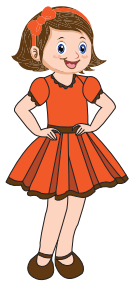
34 inches	69		es	52 inches

PREVIEW

Gain complete access to the largest collection of worksheets in all subjects!

Members, please log in to download this worksheet.

Not a member? Please sign up to gain complete access.

www.mathworksheets4kids.com

1) 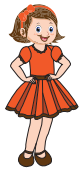 is _ n 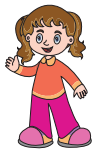 .

2) 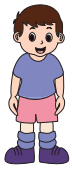 is _ n 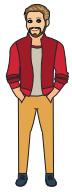 .

3) 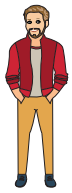 is _ n 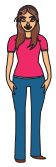 .

4) 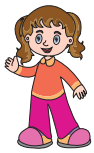 is _ n 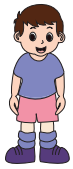 .

5) Who all are shorter than Angel?

Susan, Scott, and Linda

6) Who all are taller than Susan?

Frank and Angel