Name : _____

Comparing Numbers

Sheet 1

Compare the counters on the ten frames using >, <, or =.

1)

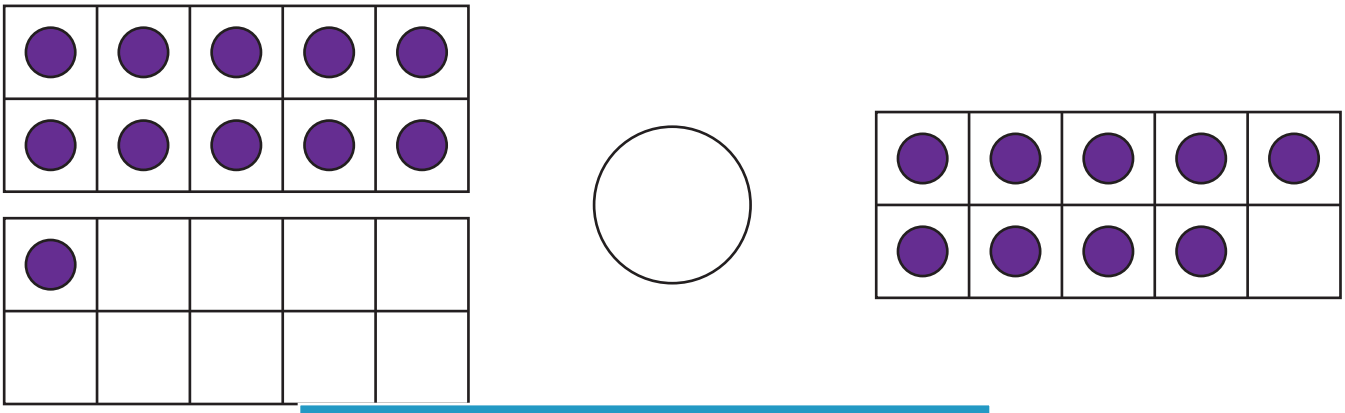

2)

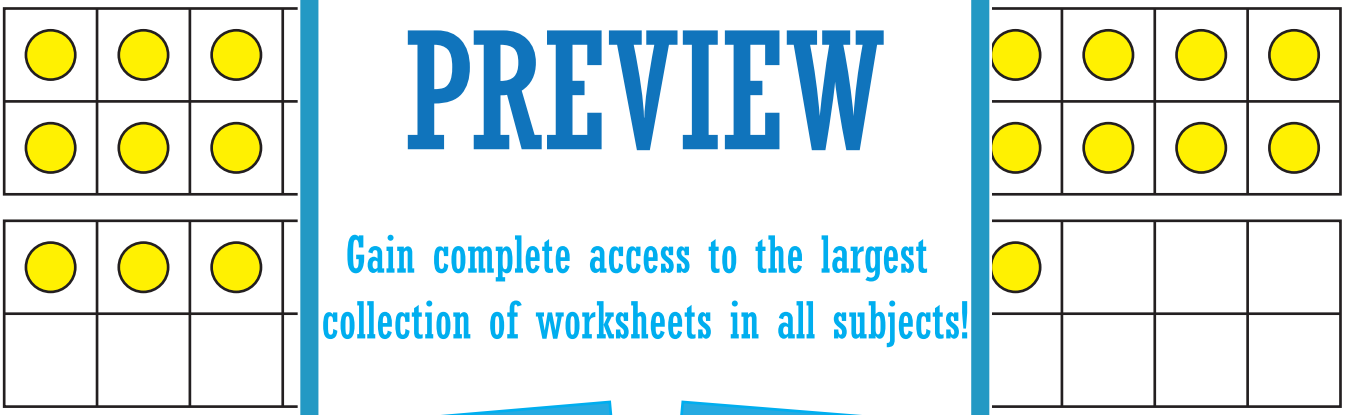

3)

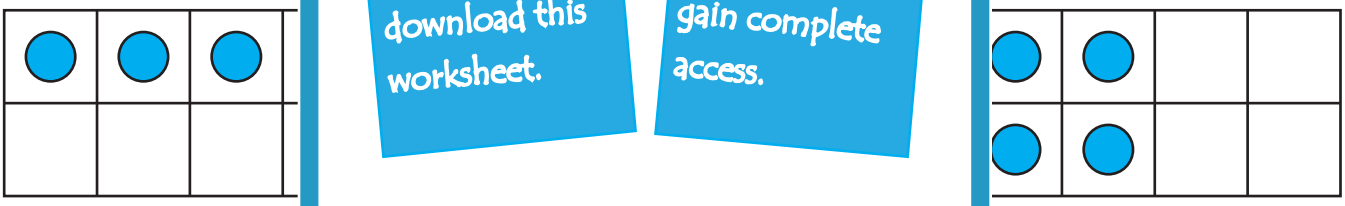

4)

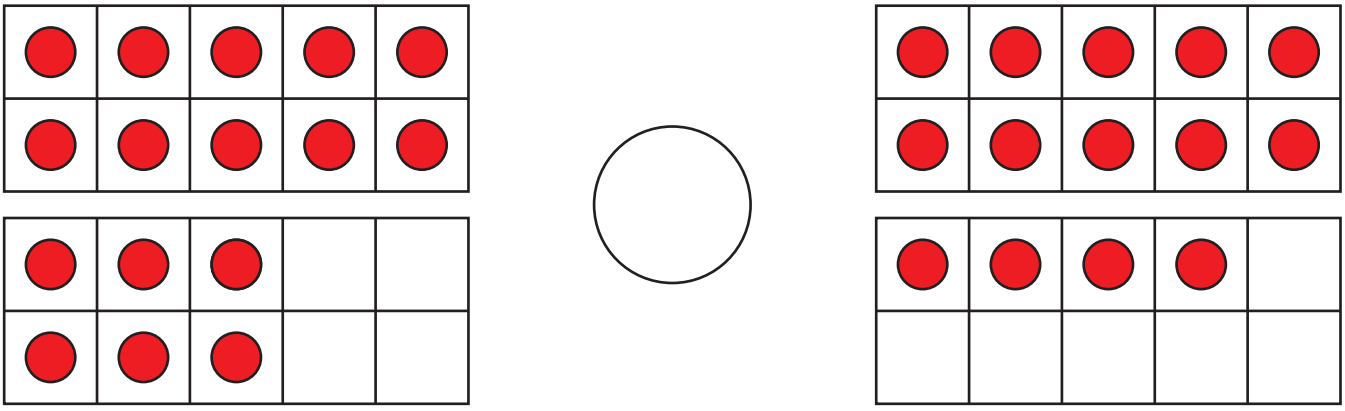

PREVIEW

Gain complete access to the largest collection of worksheets in all subjects!

Members, please log in to download this worksheet.

Not a member? Please sign up to gain complete access.

www.mathworksheets4kids.com

Name : _____

Answer Key

Comparing Numbers

Sheet 1

Compare the counters on the ten frames using >, <, or =.

1)

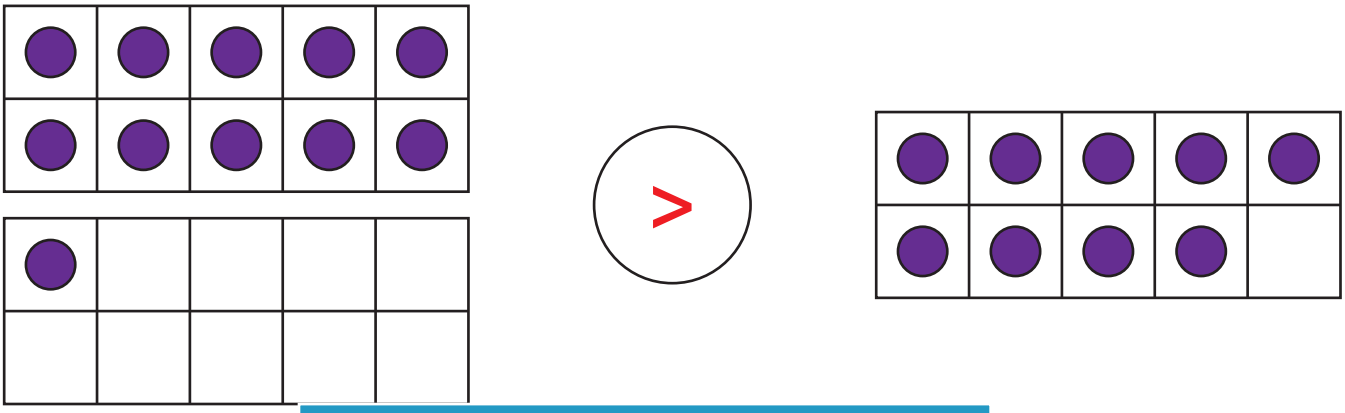

PREVIEW

Gain complete access to the largest collection of worksheets in all subjects!

Members, please log in to download this worksheet.

Not a member? Please sign up to gain complete access.

www.mathworksheets4kids.com