Name : _____

Counting Backward by 12s

Sheet 3

Count backward by 12s, and fill in the missing numbers on the seashells.

1)

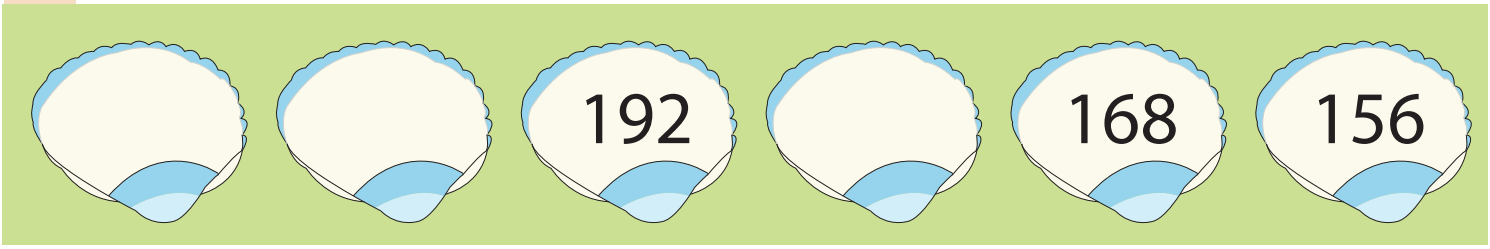

2)

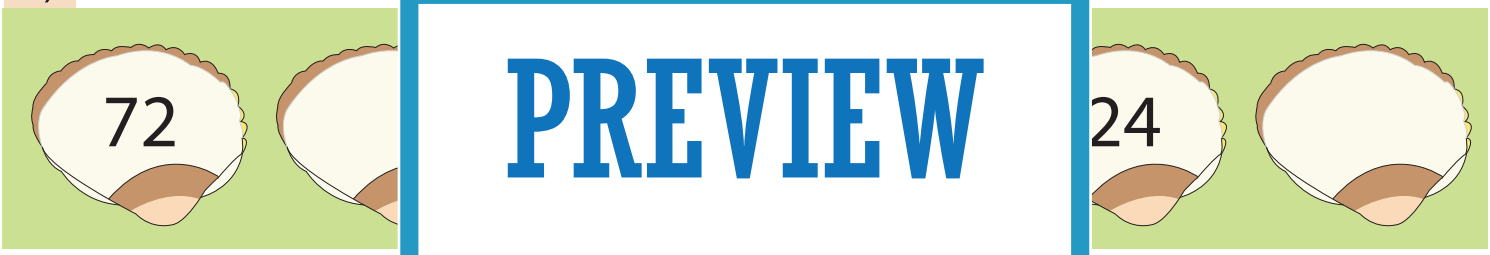

3)

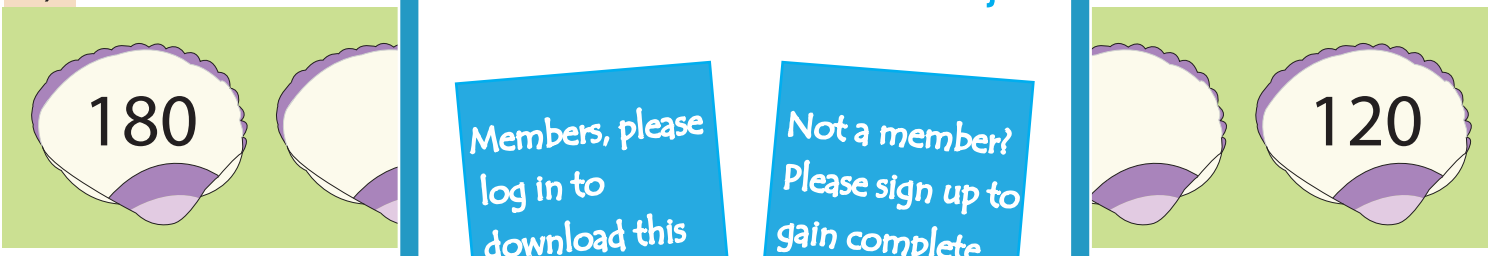

4)

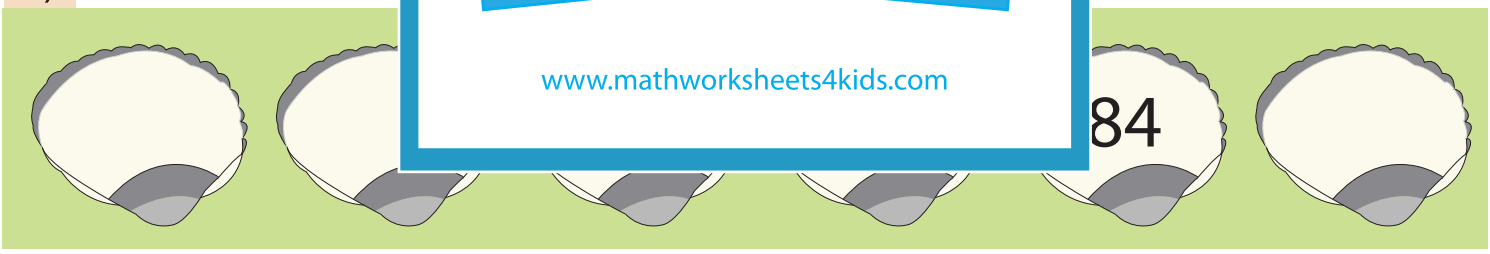

5)

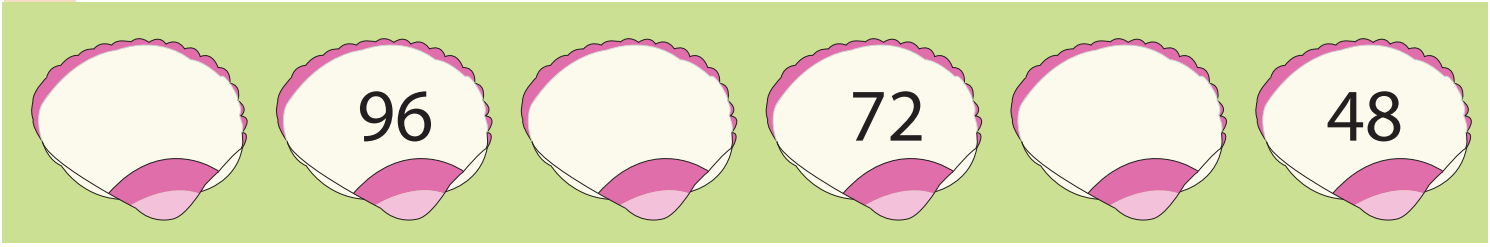

PREVIEW

Gain complete access to the largest collection of worksheets in all subjects!

Members, please log in to download this worksheet.

Not a member? Please sign up to gain complete access.

www.mathworksheets4kids.com