Name : _____

Counting Backward by 3s

Sheet 3

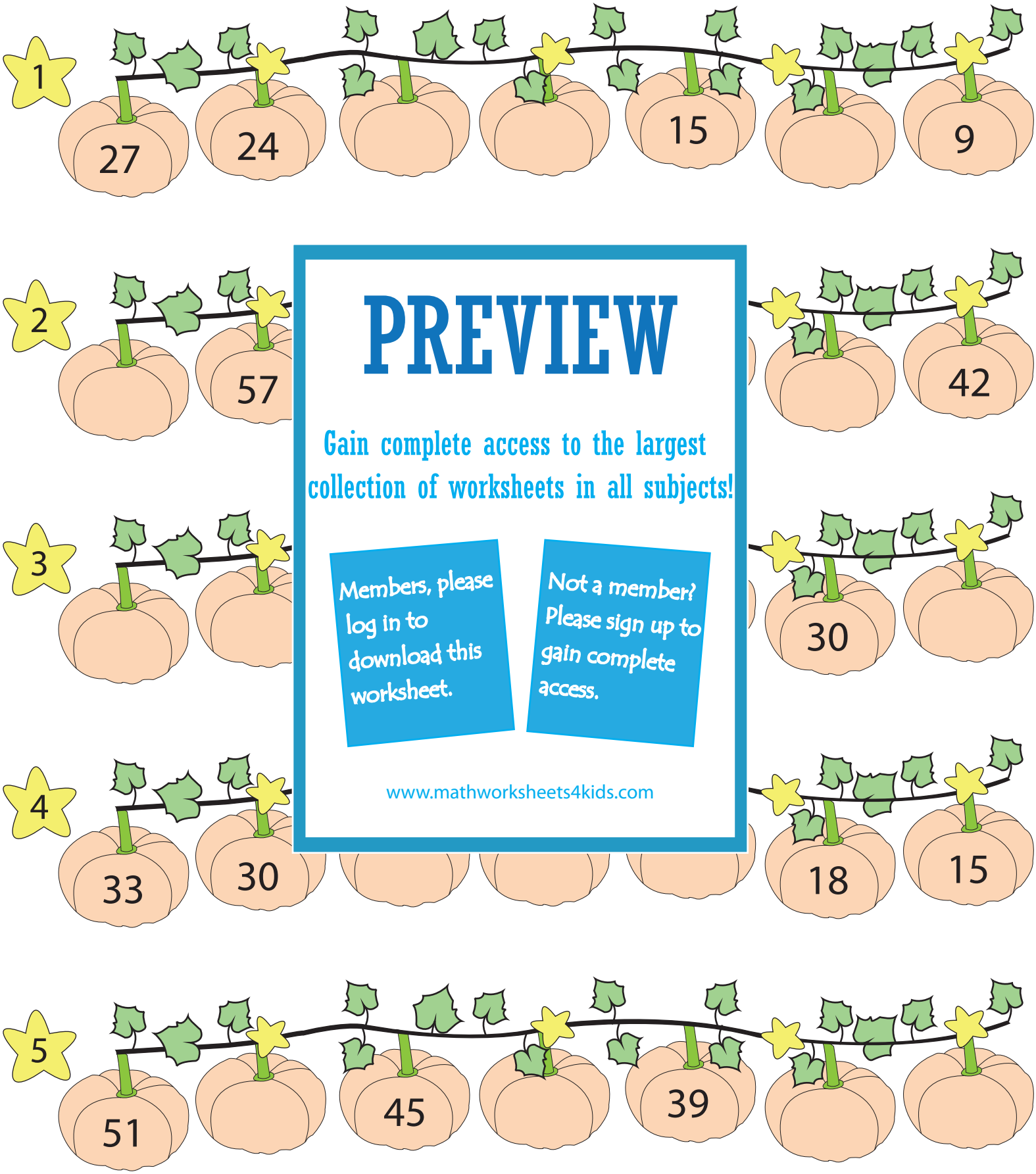

Count backward by 3s, and fill in the missing numbers on the pumpkins.

PREVIEW

Gain complete access to the largest collection of worksheets in all subjects!

Members, please log in to download this worksheet.

Not a member? Please sign up to gain complete access.

www.mathworksheets4kids.com

Name : _____

Answer Key

Counting Backward by 3s

Sheet 3

Count backward by 3s, and fill in the missing numbers on the pumpkins.

1 — 27, 24, **21**, **18**, 15, **12**, 9

2 — **60**, 57, 54, 51, **48**, **45**, 42

3 — **45**, **42**, 39, 36, 33, 30, **27**

4 — 33, 30, **27**, **24**, 21, 18, 15

5 — 51, **48**, 45, **42**, 39, **36**, **33**

PREVIEW

Gain complete access to the largest collection of worksheets in all subjects!

Members, please log in to download this worksheet.

Not a member? Please sign up to gain complete access.

www.mathworksheets4kids.com