Name : _____

Sheet 2

Counting Backward by 4s

Count backward by 4s, and fill in the missing numbers on the eggs.

1) 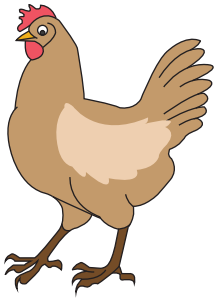

52 ( ) ( ) 40 ( ) ( )

2) 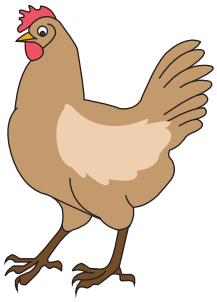

( ) ( ) ( ) ( ) ( ) 60

3) 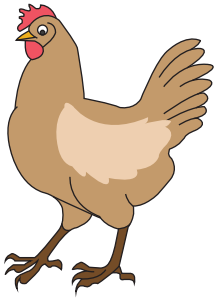

( ) ( ) ( ) ( ) ( ) 4

4) 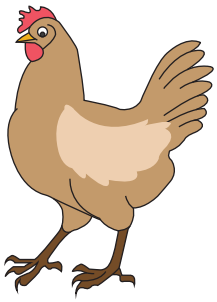

( ) ( ) ( ) ( ) ( ) 52

5) 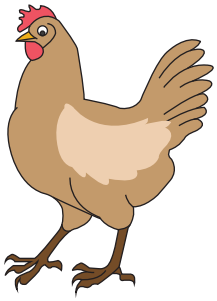

( ) ( ) 28 24 ( ) ( )

PREVIEW

Gain complete access to the largest collection of worksheets in all subjects!

Members, please log in to download this worksheet.

Not a member? Please sign up to gain complete access.

www.mathworksheets4kids.com