Name : _____

Counting Backward by 5s

Sheet 3

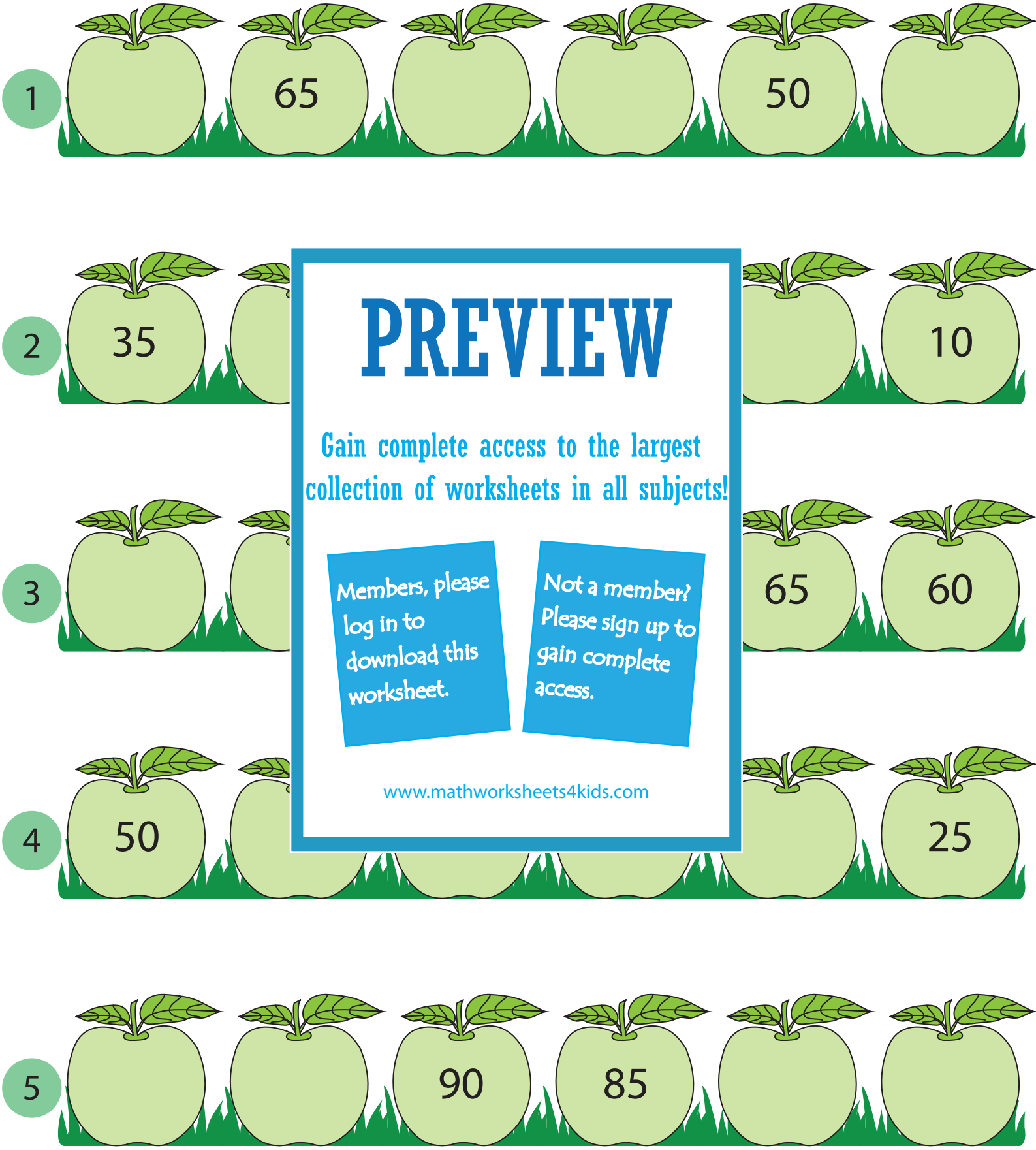

Count backward by 5s, and fill in the missing numbers on the apples.

PREVIEW

Gain complete access to the largest collection of worksheets in all subjects!

Members, please log in to download this worksheet.

Not a member? Please sign up to gain complete access.

www.mathworksheets4kids.com

Name : _____

Answer Key

Counting Backward by 5s

Sheet 3

Count backward by 5s, and fill in the missing numbers on the apples.

1	70	65	60	55	50	45
2	35	3			15	10
3	85	8			65	60
4	50	4			30	25
5	100	95	90	85	80	75

PREVIEW

Gain complete access to the largest collection of worksheets in all subjects!

Members, please log in to download this worksheet.

Not a member? Please sign up to gain complete access.

www.mathworksheets4kids.com