


Counting Backward by 8s

Count backward by 8s, and fill in the missing numbers on each railroad car.

1)



2)




3)



4)



5)



PREVIEW

Gain complete access to the largest collection of worksheets in all subjects!

Members, please log in to download this worksheet.


Not a member? Please sign up to gain complete access.

www.mathworksheets4kids.com

Counting Backward by 8s

Count backward by 8s, and fill in the missing numbers on each railroad car.

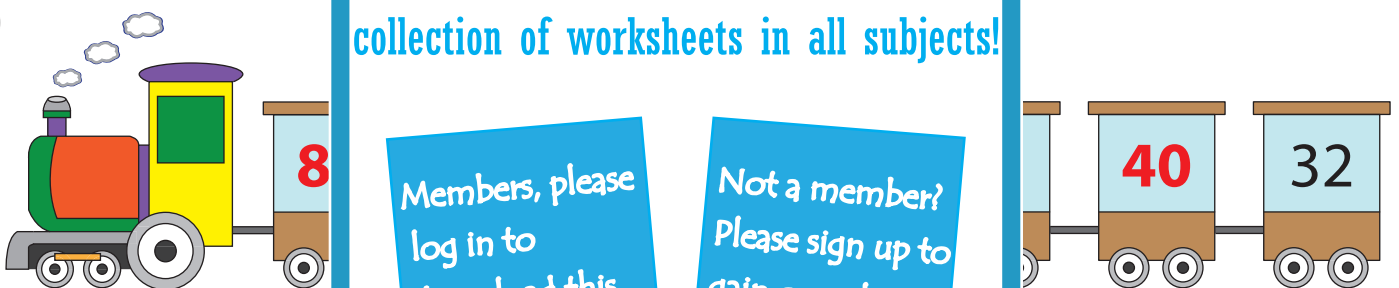
1)



2)



3)



4)



5)

