Name : _____

Add & Match - Money

Sheet 1

Add the prices of the items, and match them with the equivalent values.

1)

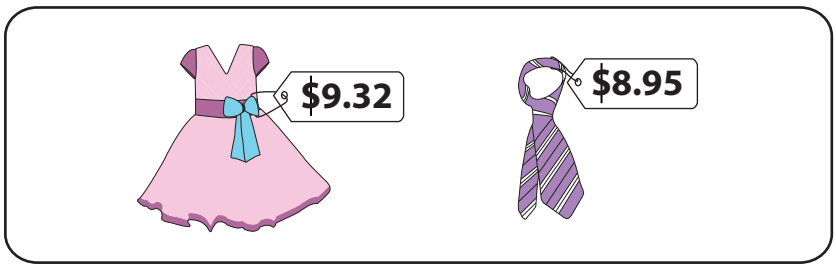

$10.01

2)

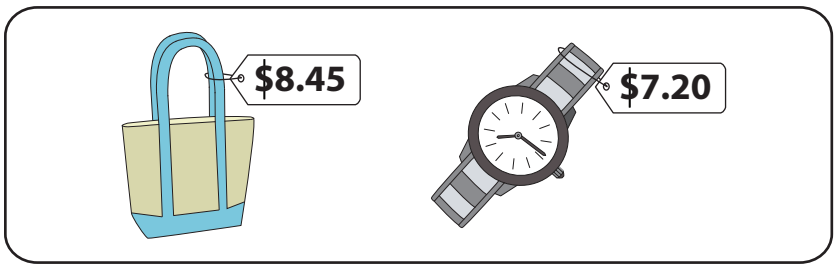

$18.27

3)

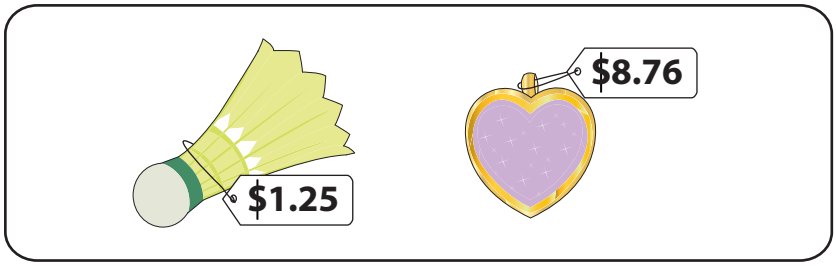

$12.37

4)

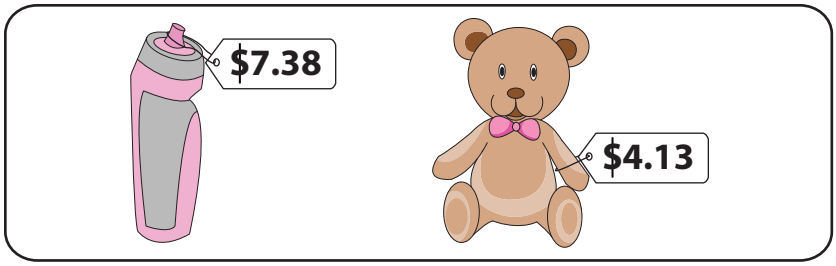

$13.03

5)

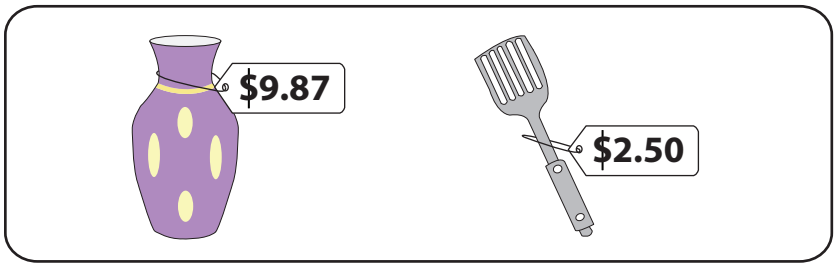

$15.65

6)

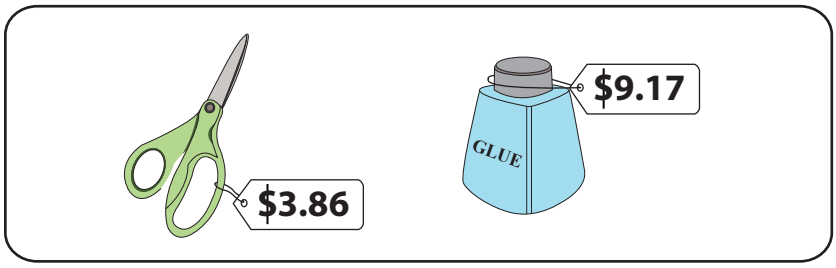

$11.51

Name : _____

Answer key

Add & Match - Money

Sheet 1

Add the prices of the items, and match them with the equivalent values.

1)

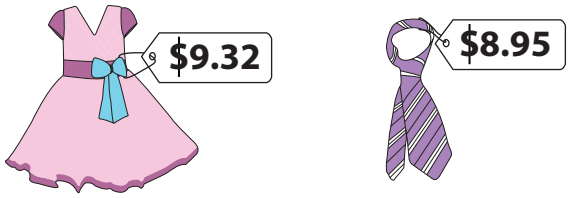

2)

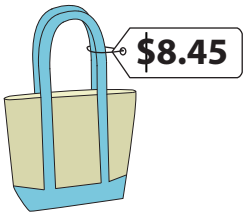

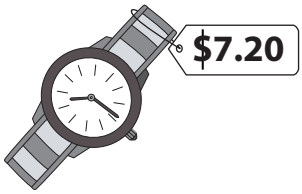

3)

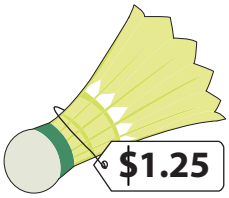

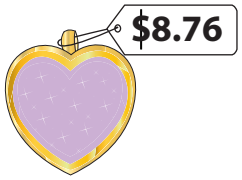

4)

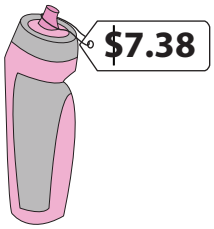

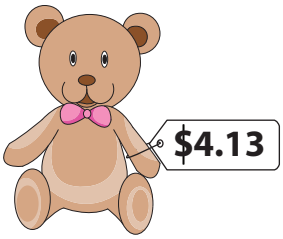

5)

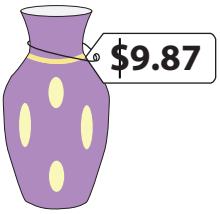

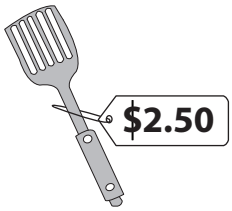

6)

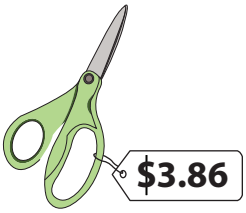

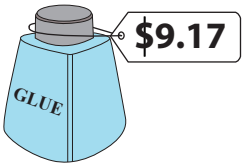

$10.01

$18.27

$12.37

$13.03

$15.65

$11.51