Name : _____

Counting Coins & Bills

Up to $5: S1

Count the money and write the total amount.

1) 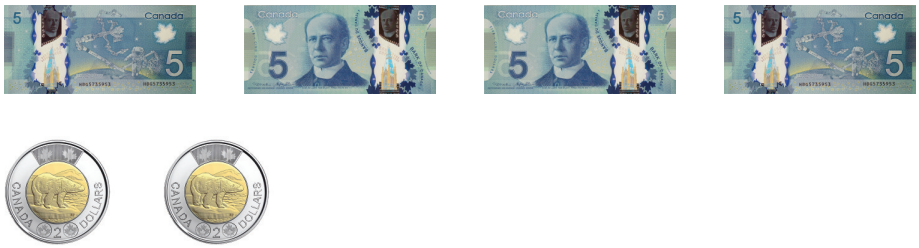

_____

2) 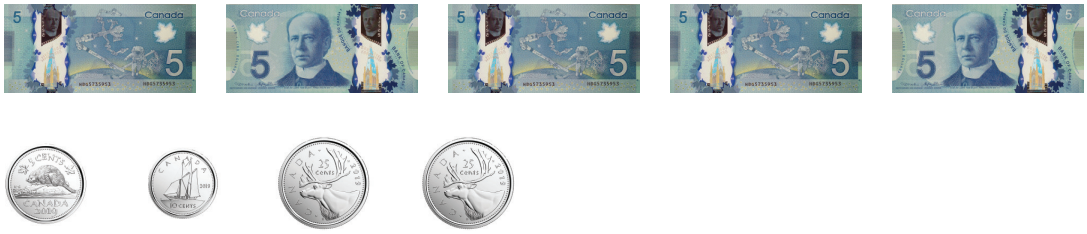

_____

3) 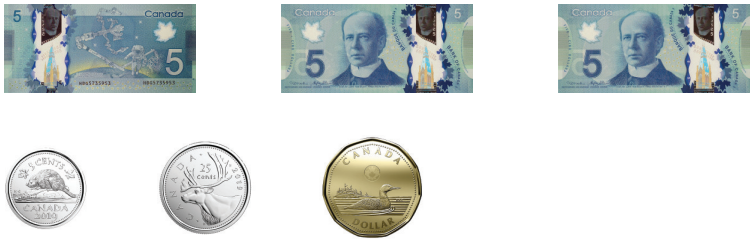

_____

4) 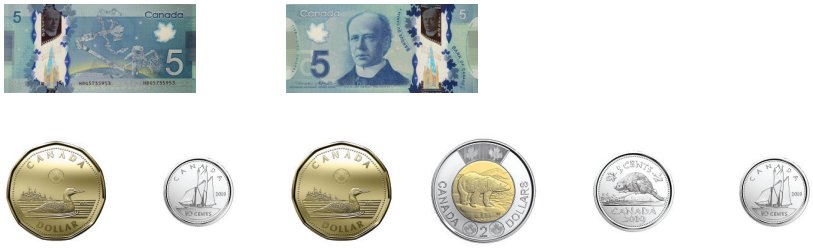

_____

5) 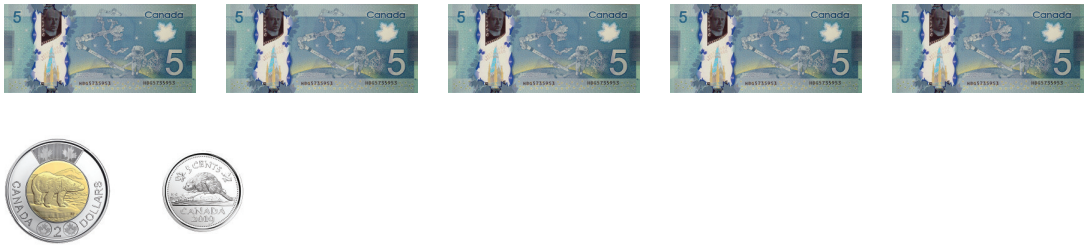

_____

6) 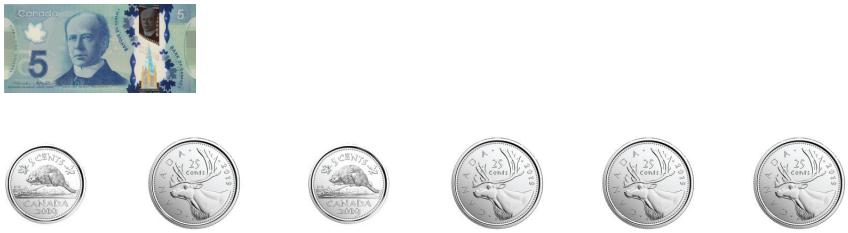

_____