Name : _____

Same Amount Different Coins

Sheet 1

Show two different ways to make the given amount.

1)

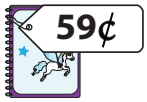

_____ quarters	_____ quarters
_____ dimes	_____ dimes
_____ nickels	_____ nickels
_____ pennies	_____ pennies

2)

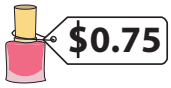

_____ quarters	_____ quarters
_____ dimes	_____ dimes
_____ nickels	_____ nickels
_____ pennies	_____ pennies

3)

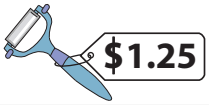

_____ quarters	_____ quarters
_____ dimes	_____ dimes
_____ nickels	_____ nickels
_____ pennies	_____ pennies

4)

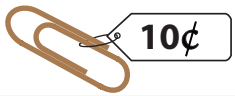

_____ quarters	_____quarters
_____ dimes	_____dimes
_____ nickels	_____nickels
_____ pennies	_____pennies

5)

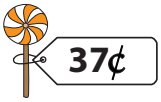

_____ quarters	_____ quarters
_____ dimes	_____ dimes
_____ nickels	_____ nickels
_____ pennies	_____ pennies

6)

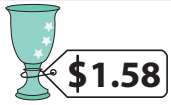

_____ quarters	_____quarters
_____ dimes	_____dimes
_____ nickels	_____nickels
_____ pennies	_____pennies

Name : _____ **Answer key**

Same Amount Different Coins

Sheet 1

Show two different ways to make the given amount. **(Answers may vary)**

1) 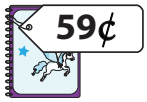

1 quarters	1 quarters
1 dimes	2 dimes
3 nickels	2 nickels
9 pennies	4 pennies

2) 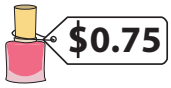

1 quarters	1 quarters
2 dimes	2 dimes
5 nickels	4 nickels
5 pennies	10 pennies

3) 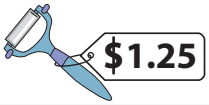

2 quarters	1 quarters
5 dimes	8 dimes
4 nickels	3 nickels
5 pennies	5 pennies

4) 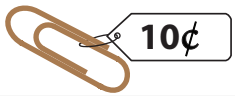

0 quarters	0 quarters
1 dimes	0 dimes
0 nickels	2 nickels
0 pennies	0 pennies

5) 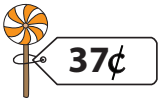

1 quarters	0 quarters
1 dimes	3 dimes
0 nickels	1 nickels
2 pennies	2 pennies

6) 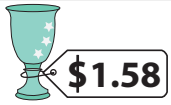

4 quarters	5 quarters
5 dimes	2 dimes
1 nickels	2 nickels
3 pennies	3 pennies